SARASWATI
ENGLISH HIGH SCHOOL & JR. COLLEGE

Same or different

Grade 1 Data & Graphing Worksheet

Circle the picture that is different

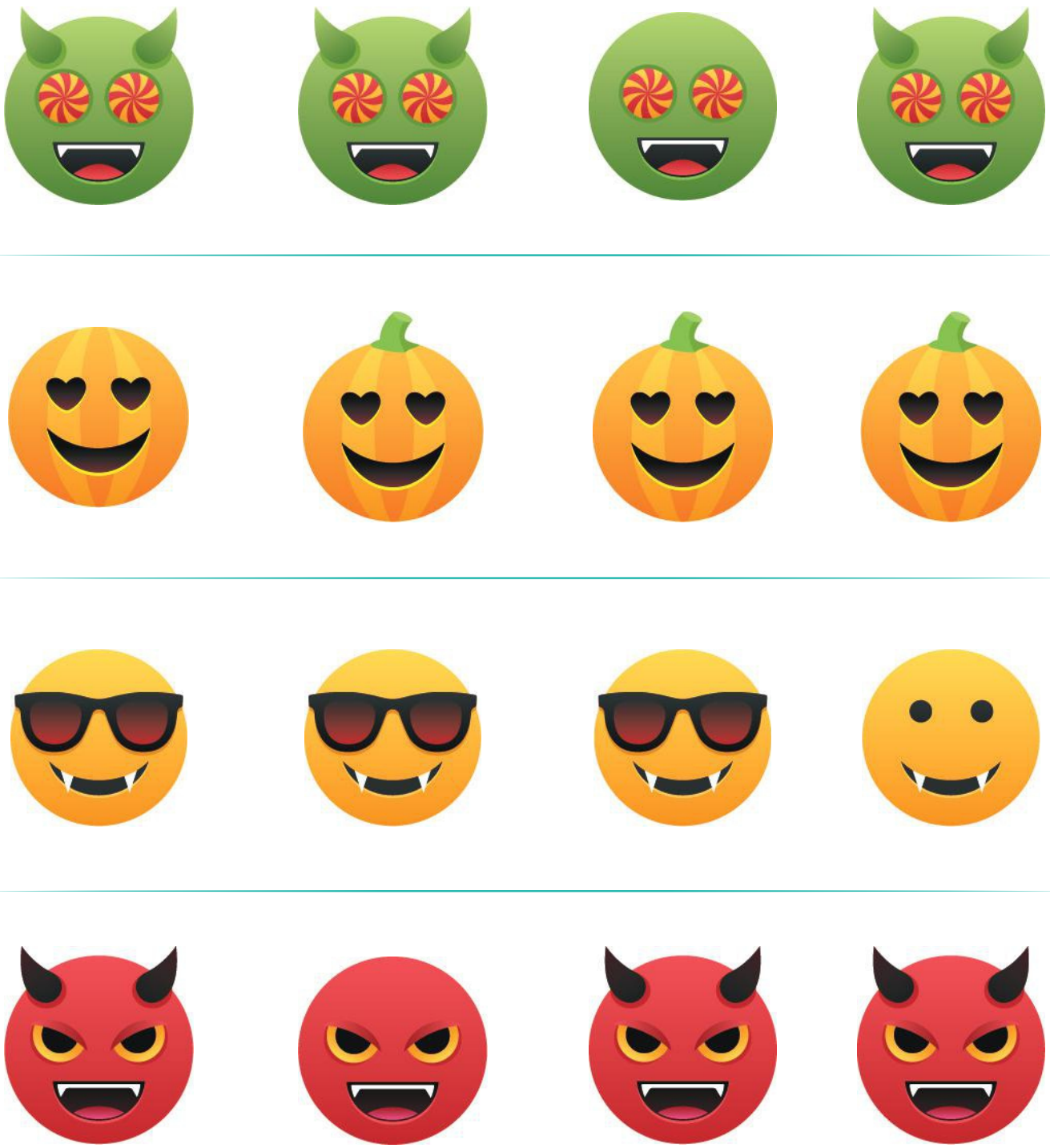

Same or different

Answers:

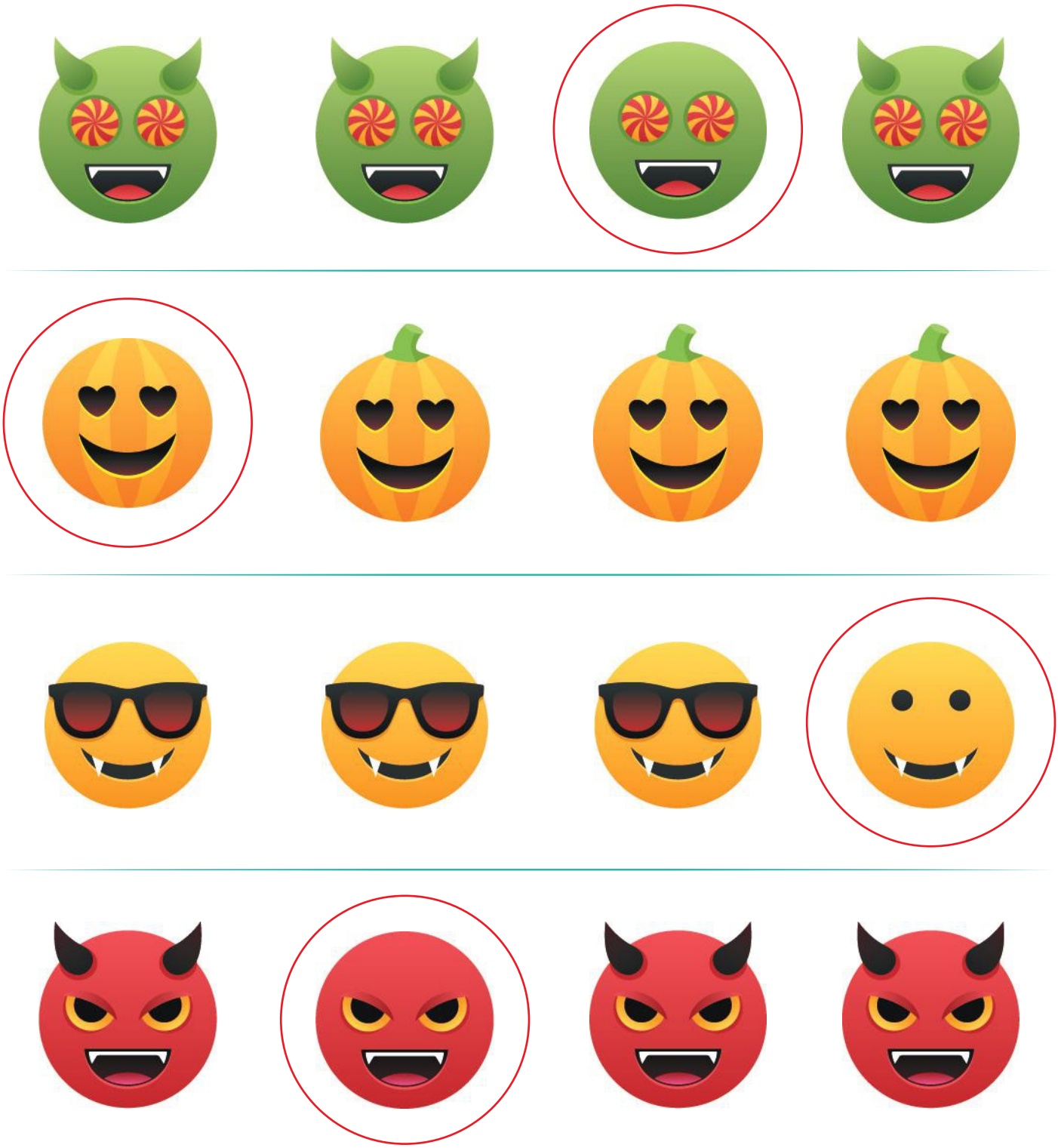

SARASWATI
ENGLISH HIGH SCHOOL & JR. COLLEGE

Same or different

Grade 1 Data & Graphing Worksheet

Circle the picture that is different

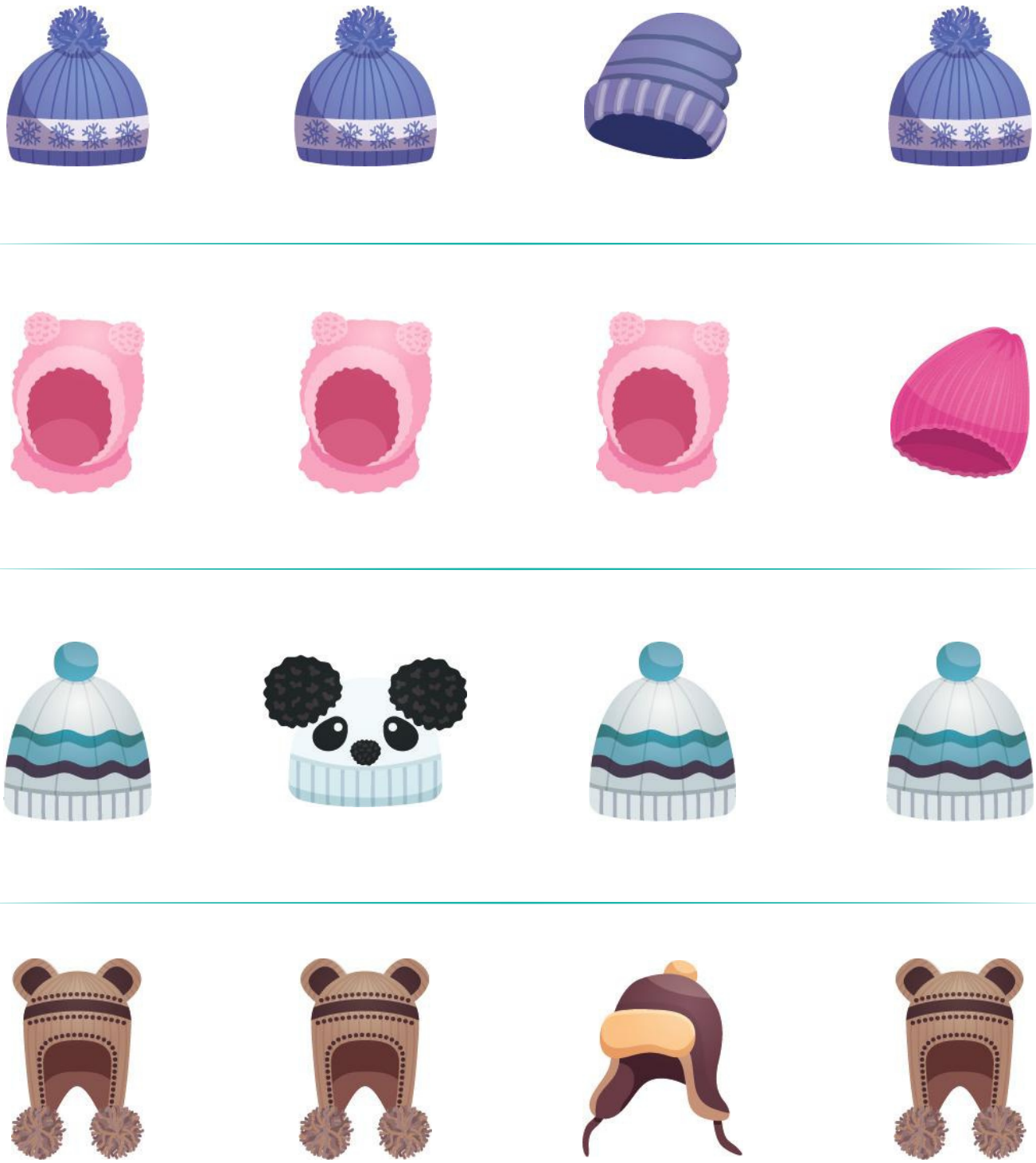

Same or different

Answers:

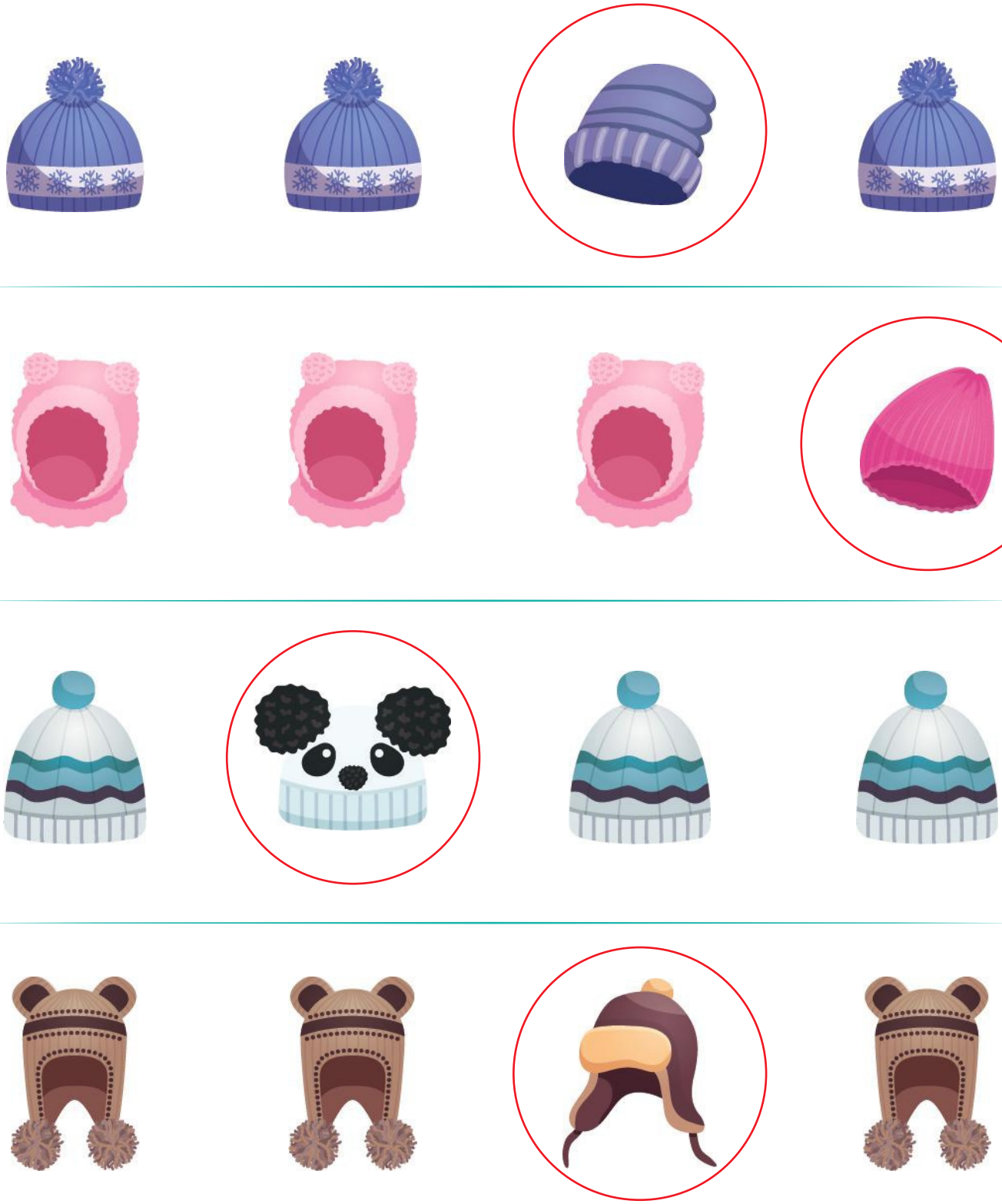

SARASWATI
ENGLISH HIGH SCHOOL & JR. COLLEGE

Same or different

Grade 1 Data & Graphing Worksheet

Circle the picture that is different

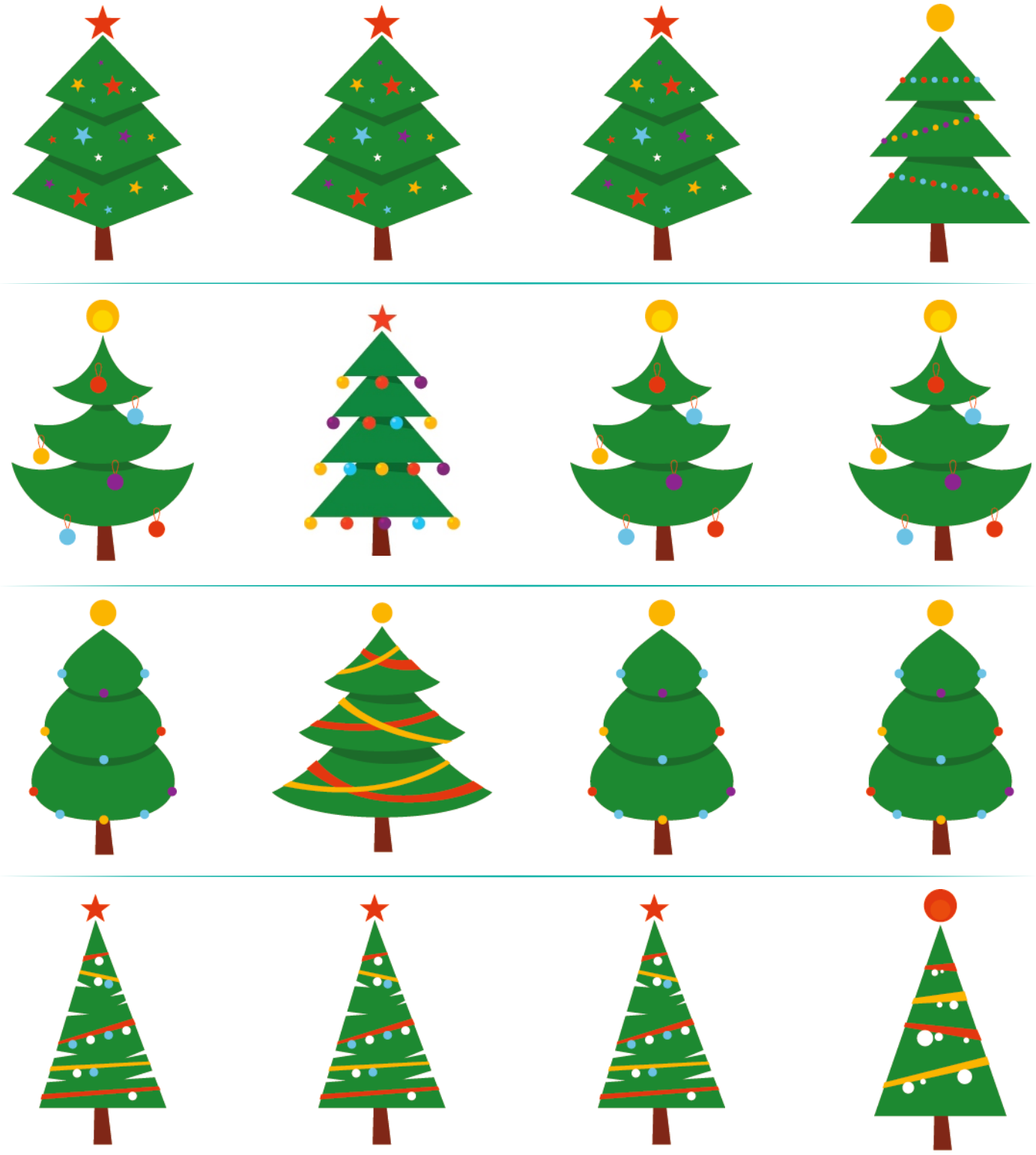

Same or different

Answers:

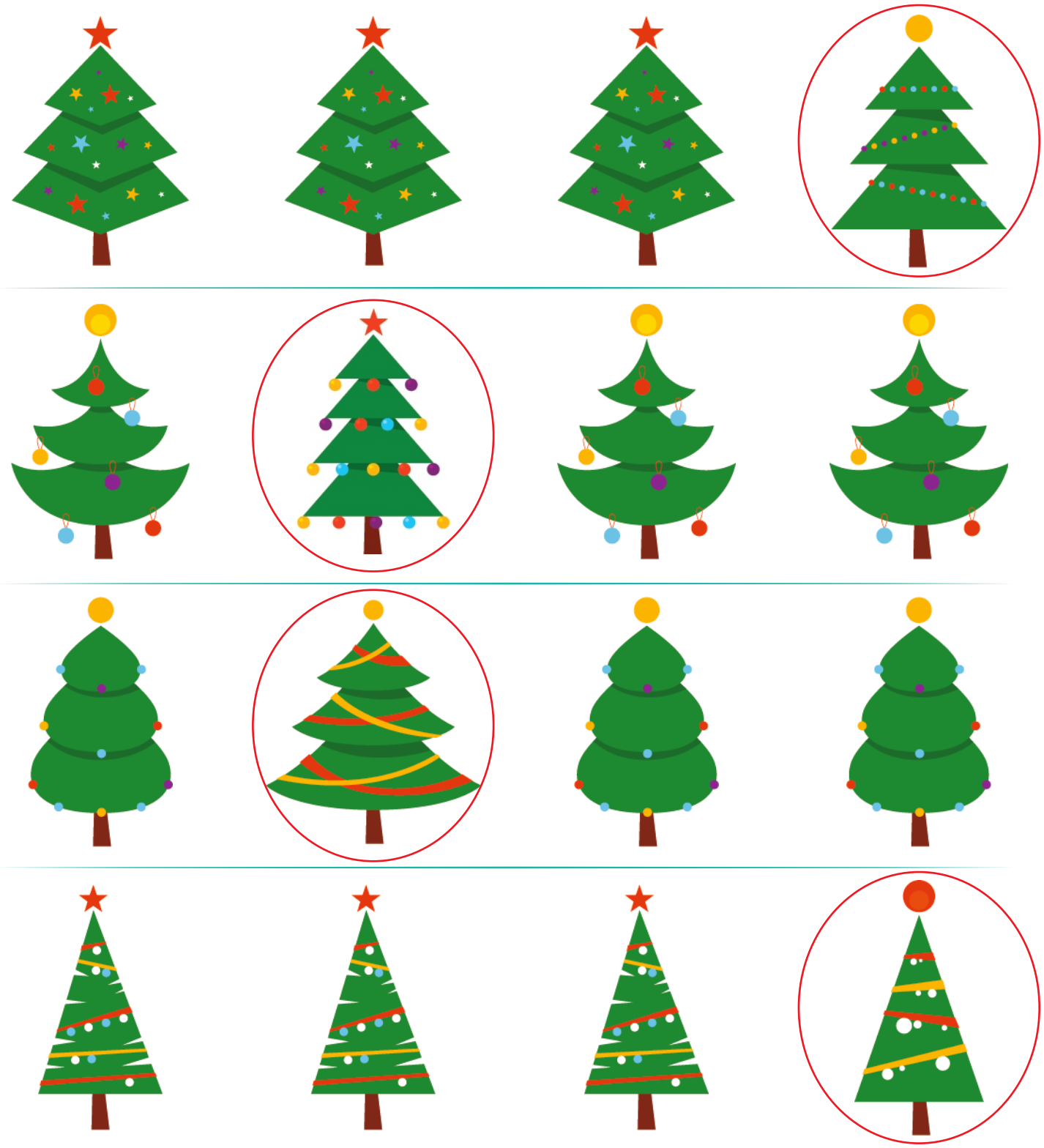

SARASWATI
ENGLISH HIGH SCHOOL & JR. COLLEGE

Same or different

Grade 1 Data & Graphing Worksheet

Circle the picture that is different

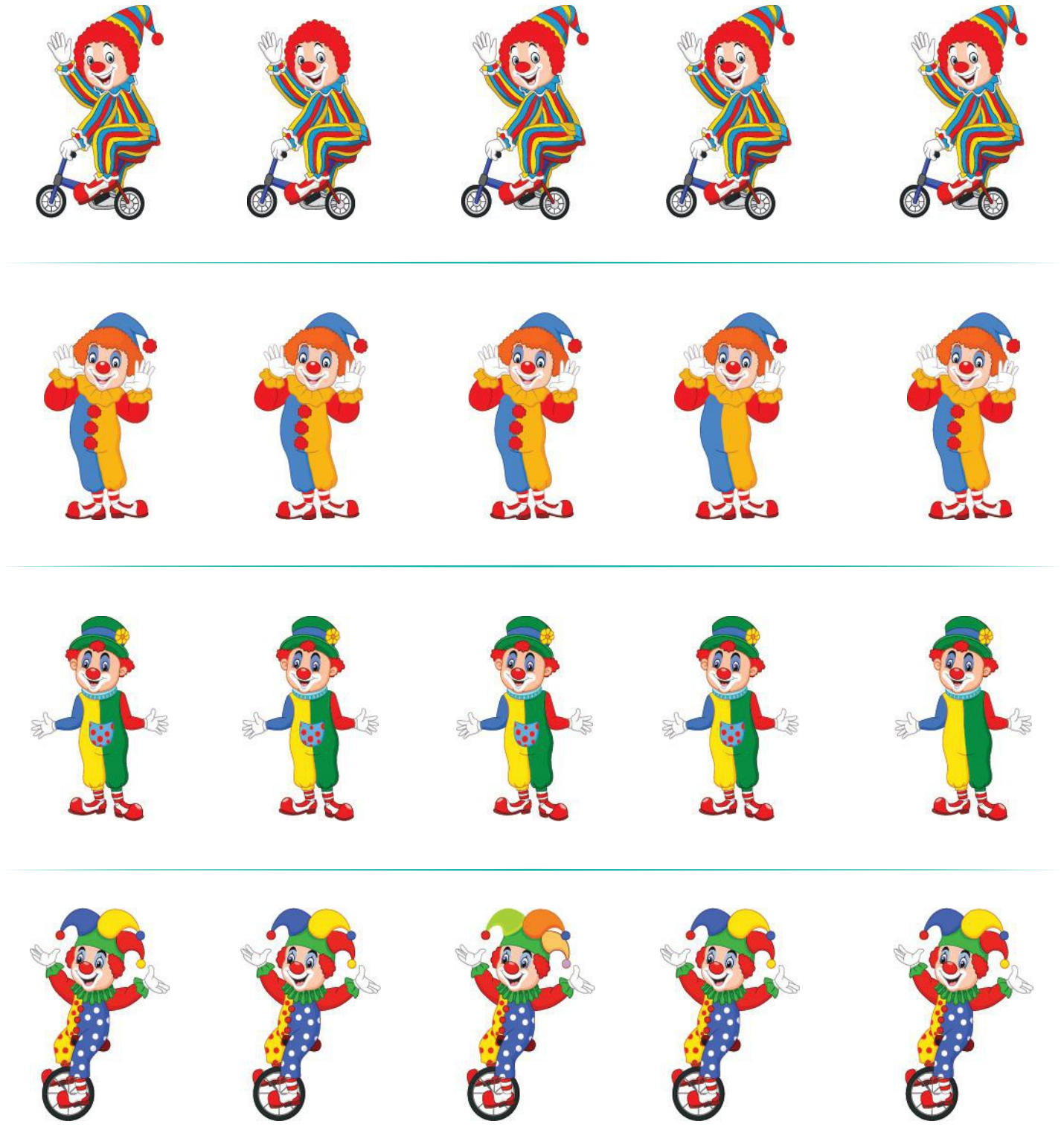

Same or different

Answers:

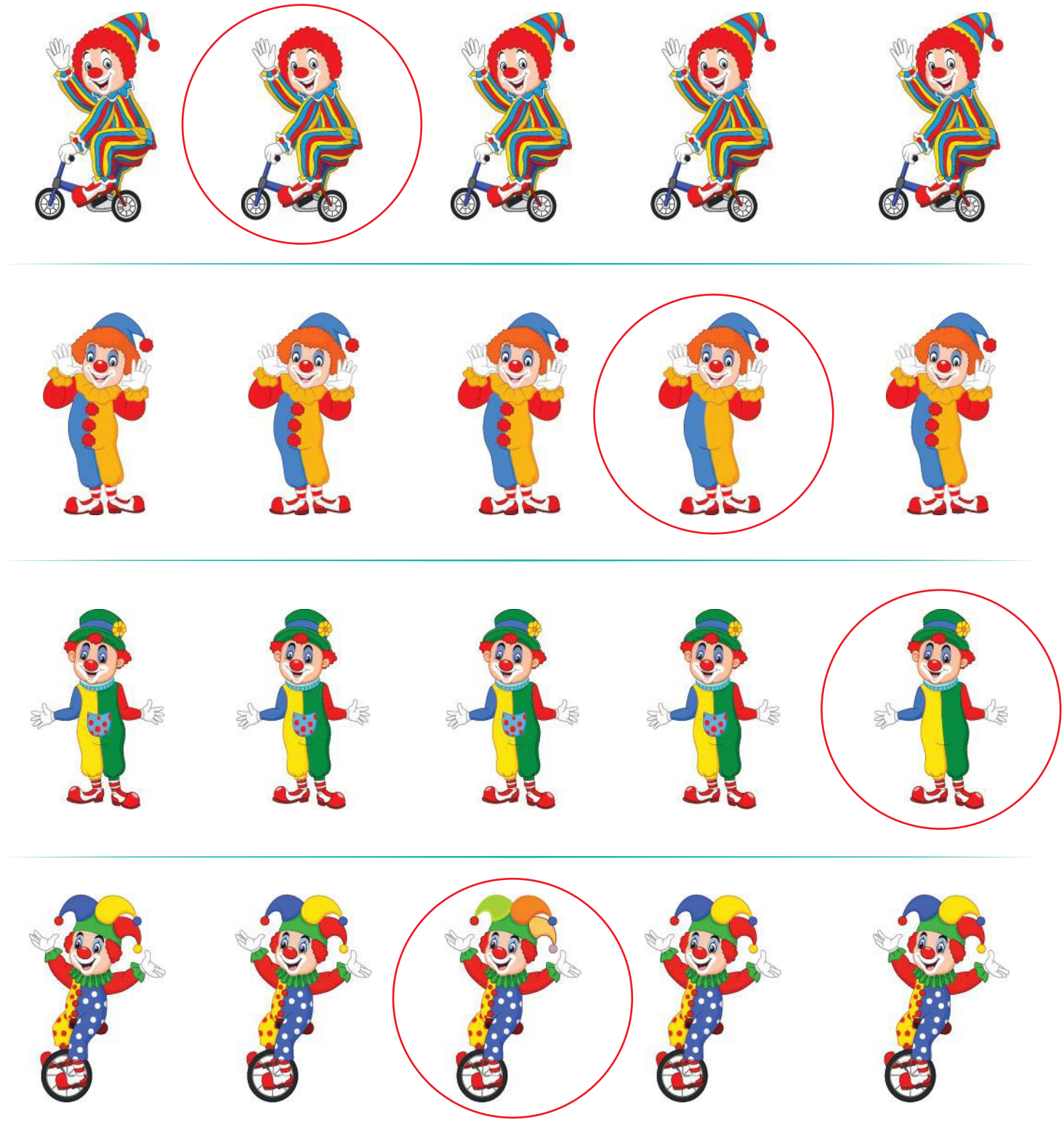

SARASWATI
ENGLISH HIGH SCHOOL & JR. COLLEGE

Belong or not belong?

Grade 1 Data & Graphing Worksheet

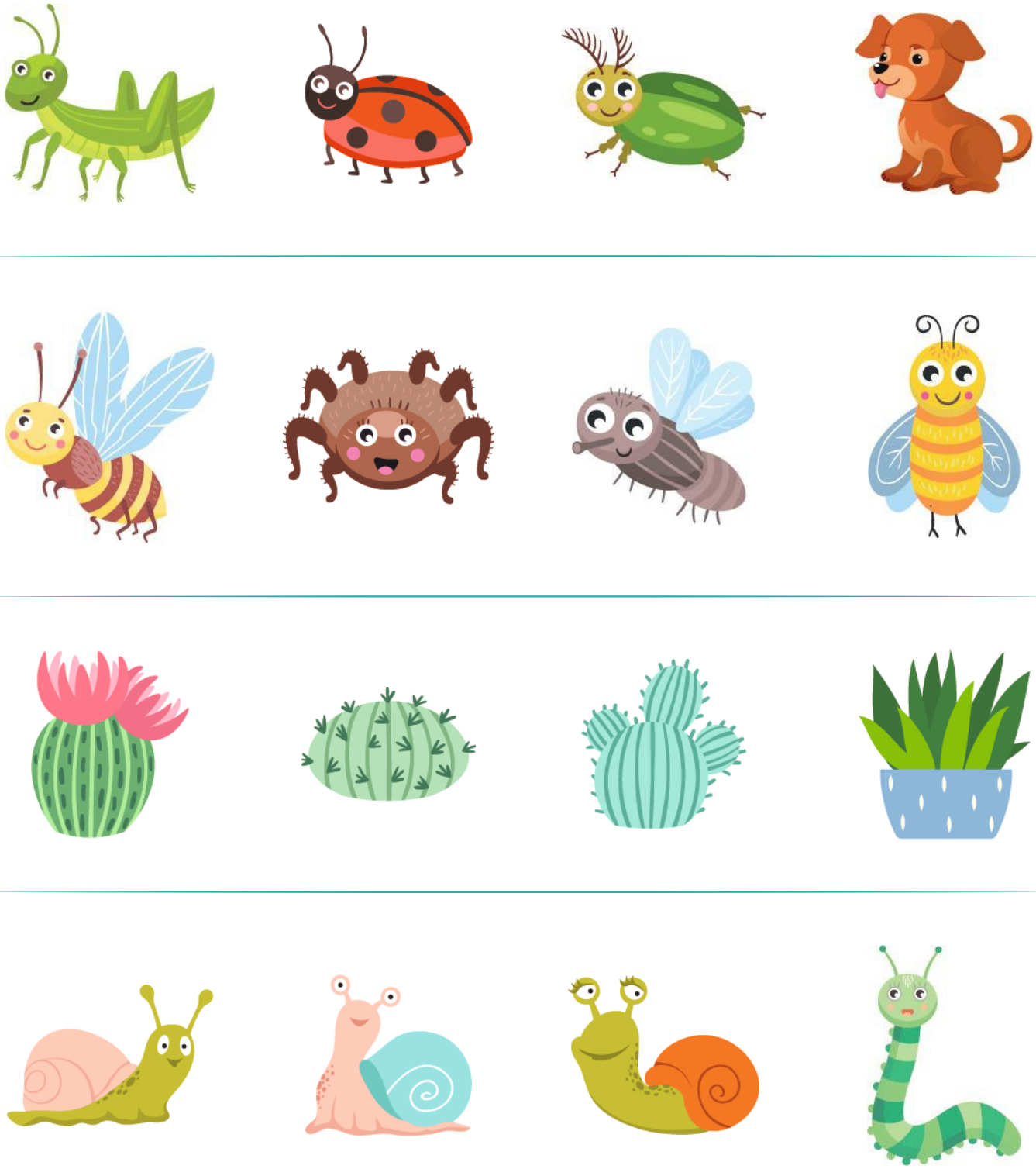

Circle the picture that doesn't belong.

Belong or not belong?

Answers:

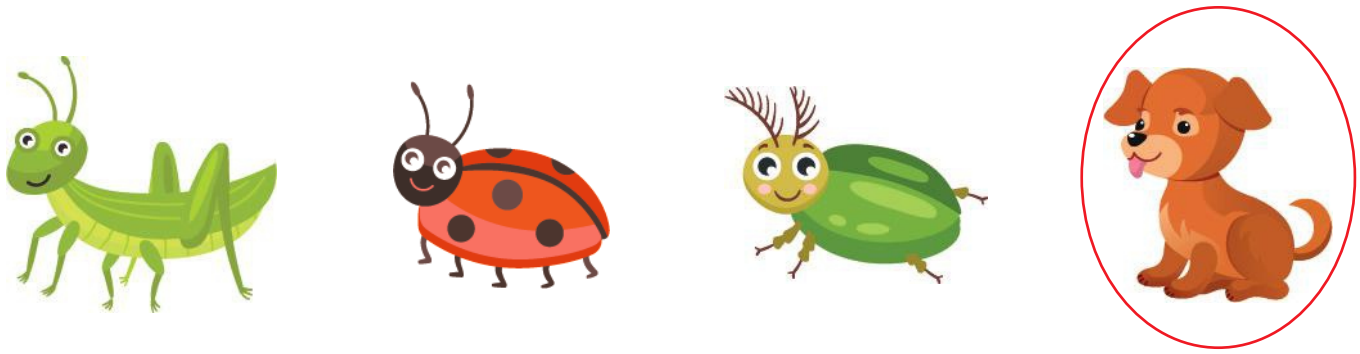

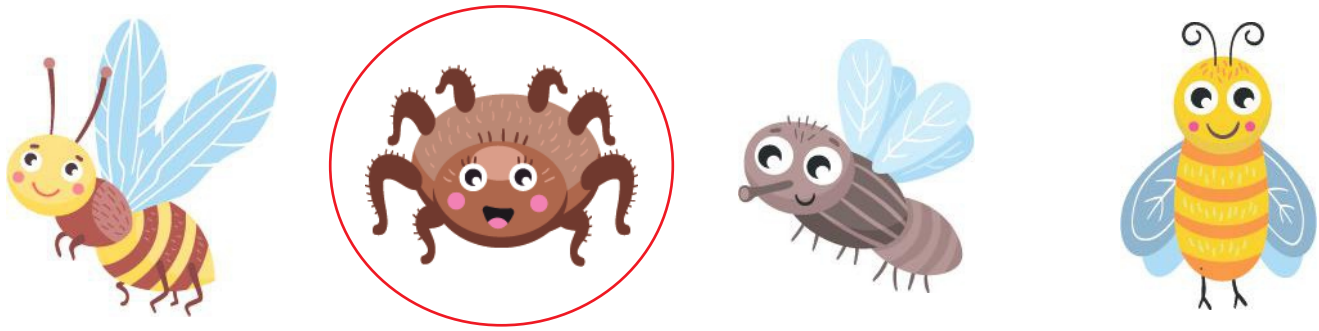

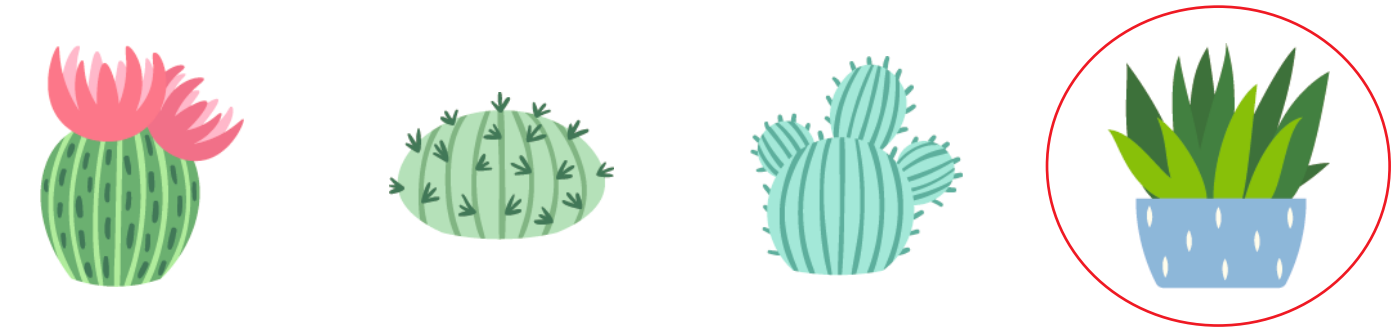

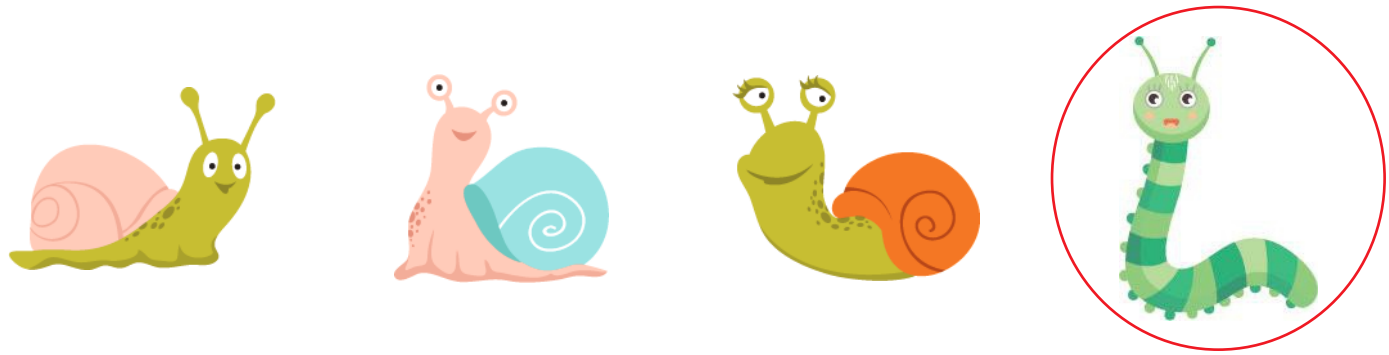

SARASWATI
ENGLISH HIGH SCHOOL & JR. COLLEGE

Belong or not belong?

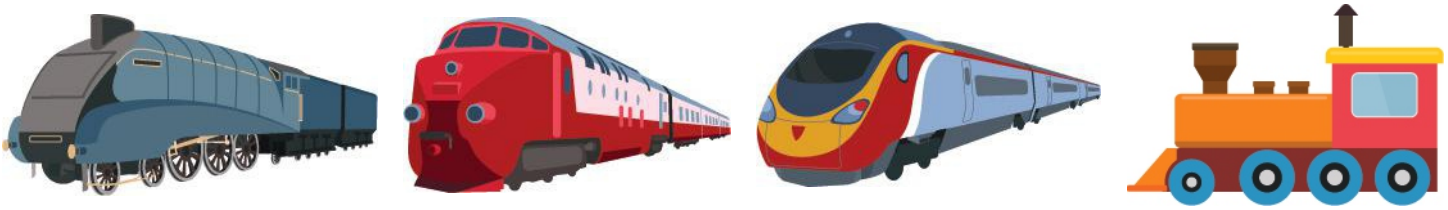

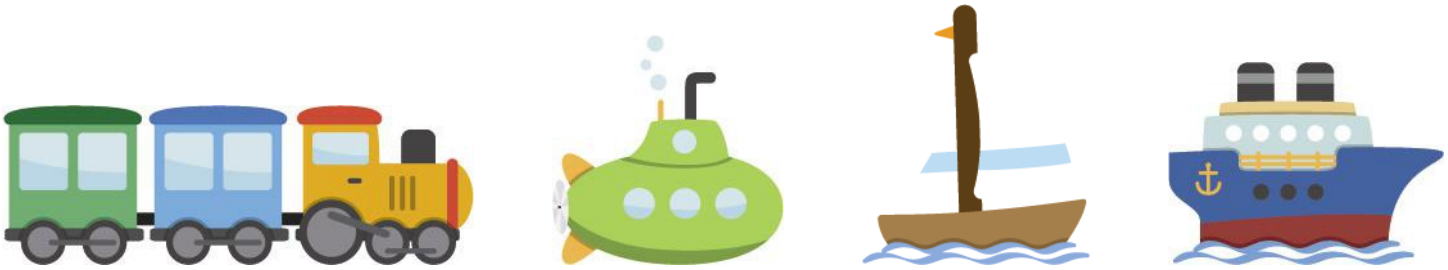

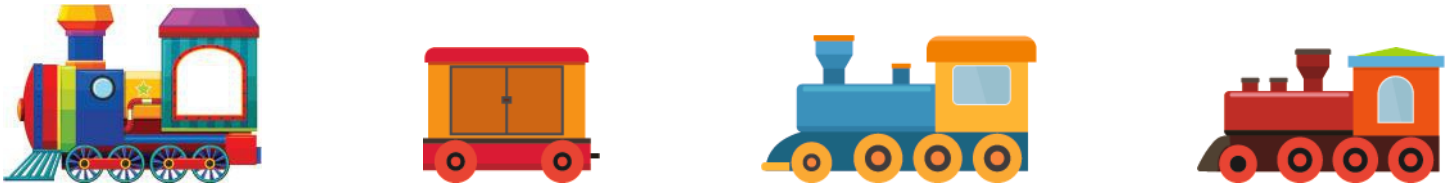

Grade 1 Data & Graphing Worksheet

Circle the picture that doesn't belong.

Belong or not belong?

Answers:

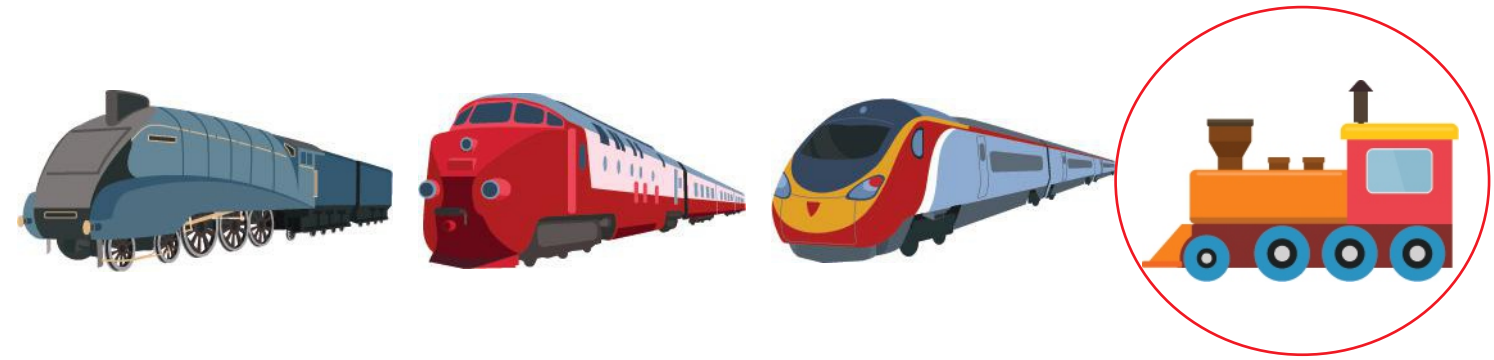

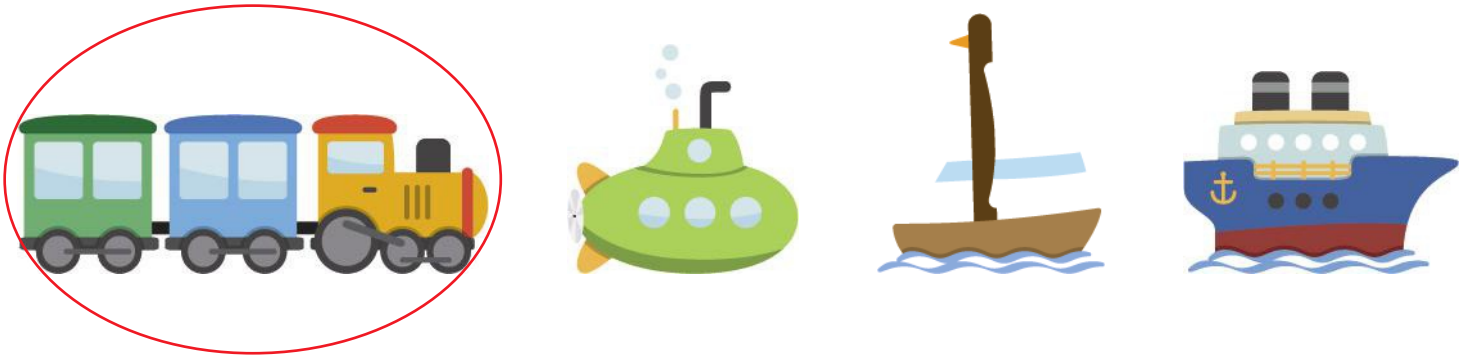

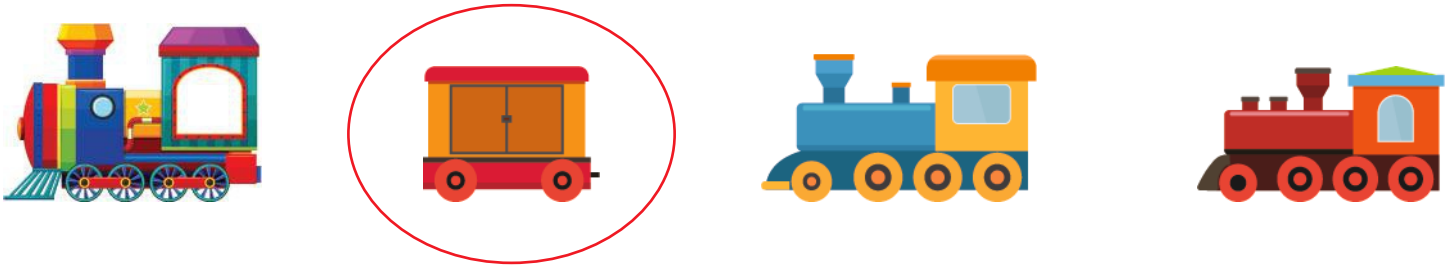

Belong or not belong?

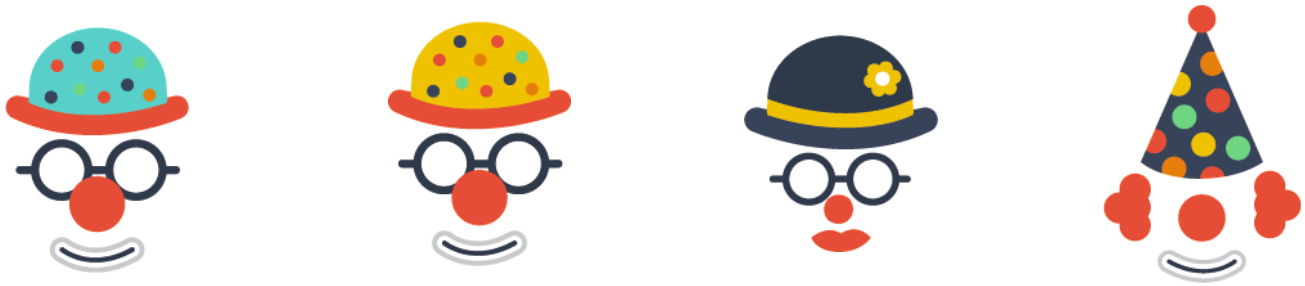

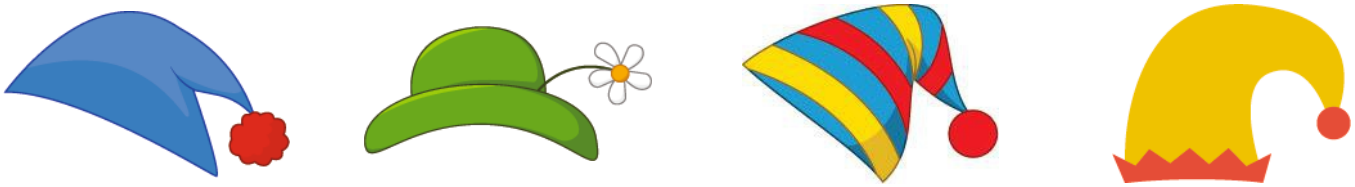

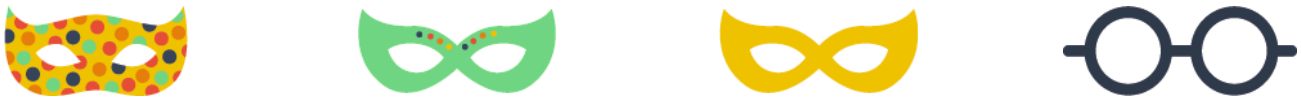

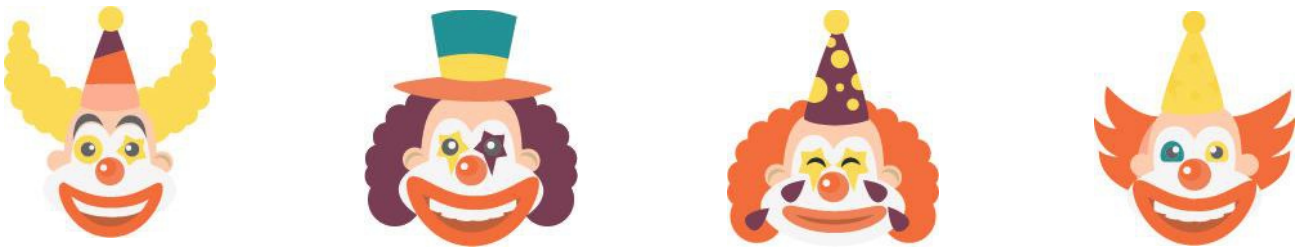

Grade 1 Data & Graphing Worksheet

Circle the picture that doesn't belong.

Belong or not belong?

Answers:

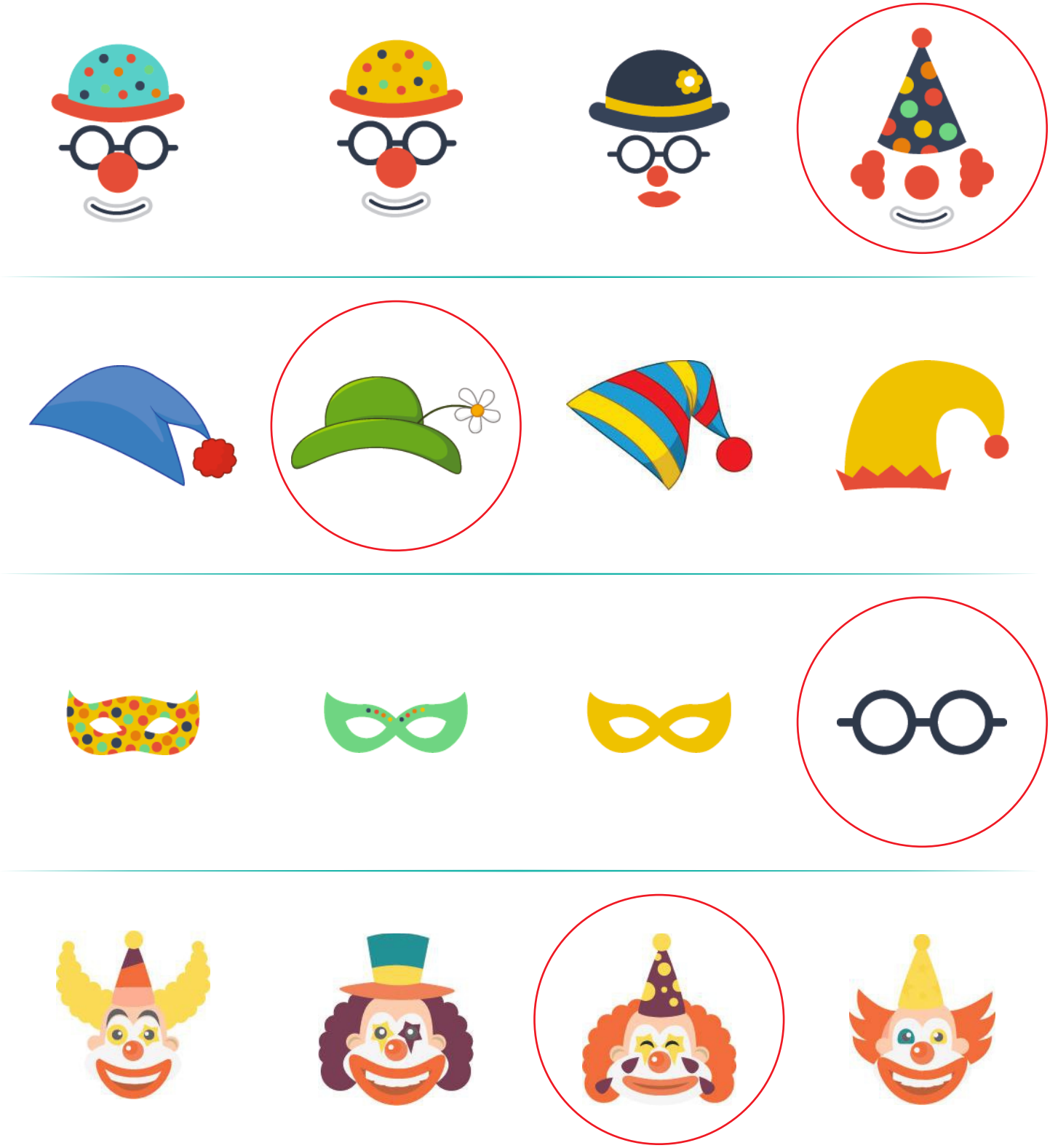

SARASWATI
ENGLISH HIGH SCHOOL & JR. COLLEGE

Belong or not belong?

Grade 1 Data & Graphing Worksheet

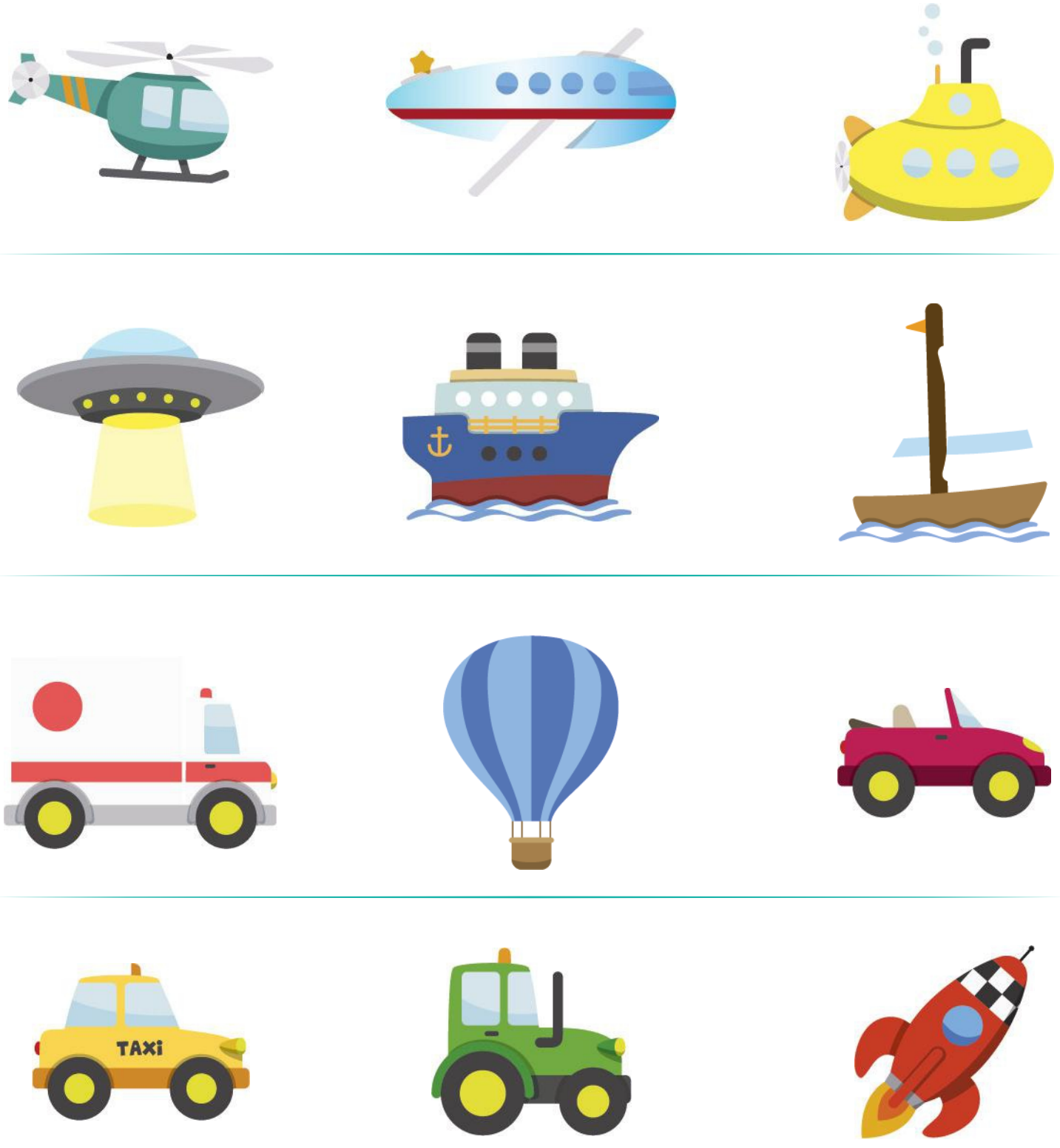

Circle the picture that doesn't belong.

Belong or not belong?

Answers:

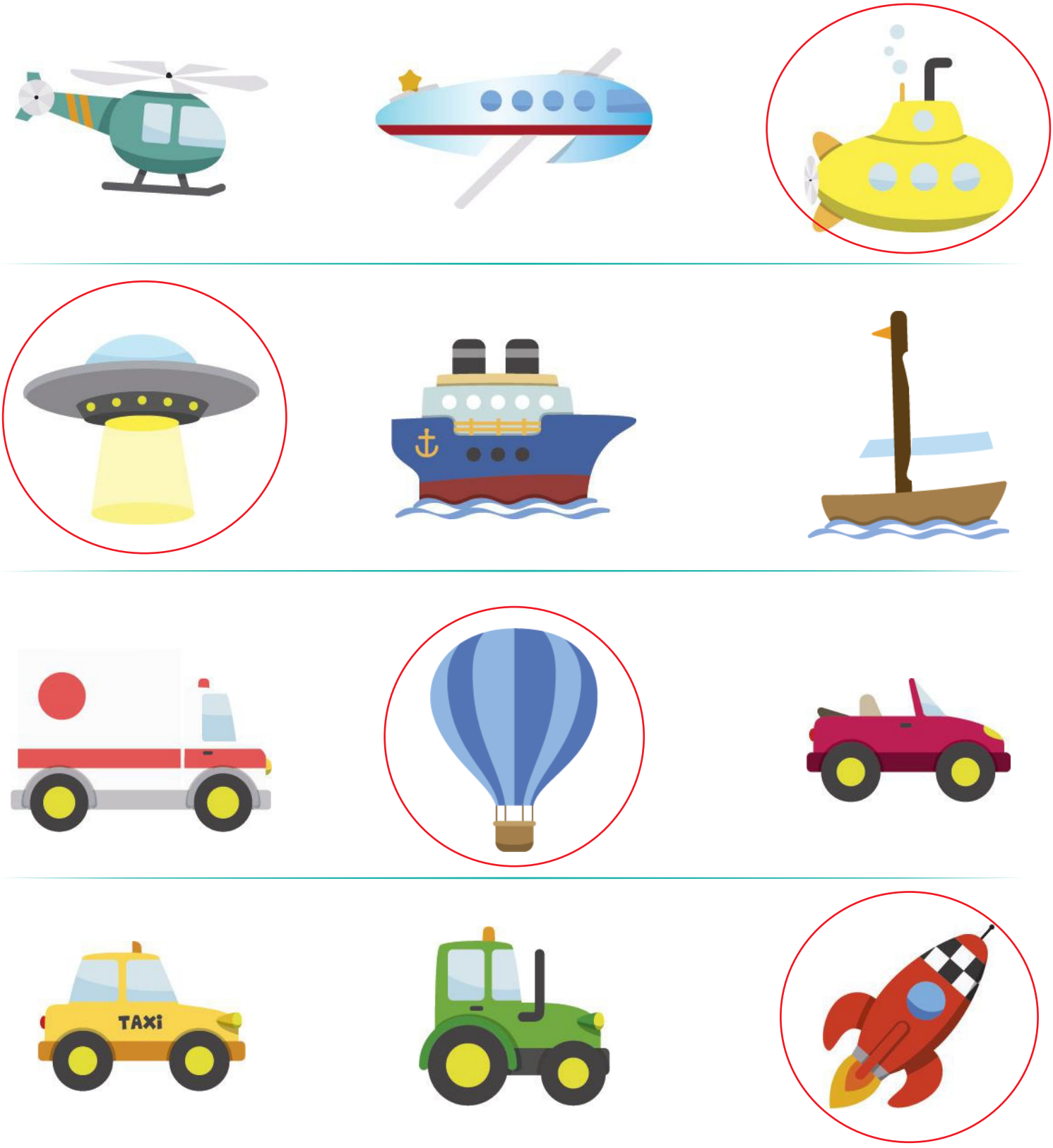

SARASWATI
ENGLISH HIGH SCHOOL & JR. COLLEGE

Belong or not belong?

Grade 1 Data & Graphing Worksheet

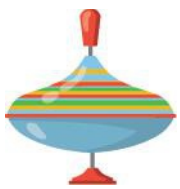

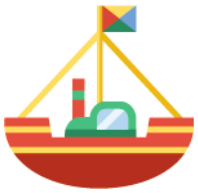

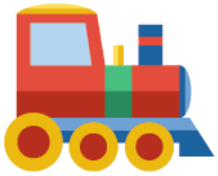

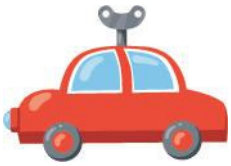

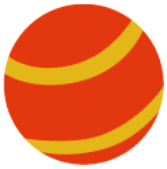

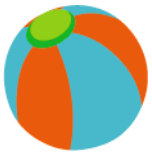

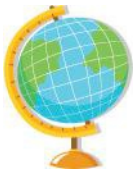

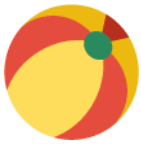

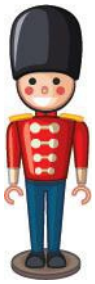

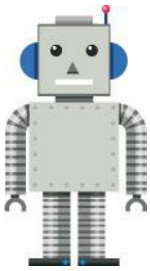

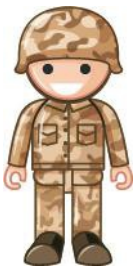

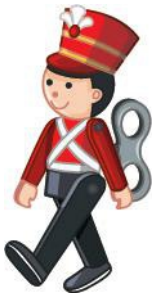

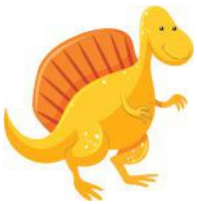

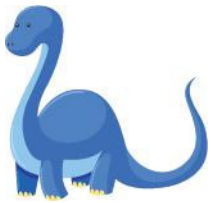

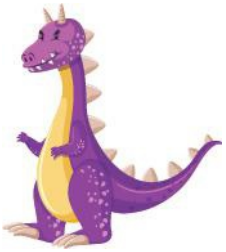

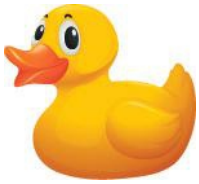

Circle the picture that doesn't belong.

Belong or not belong?

Answers:

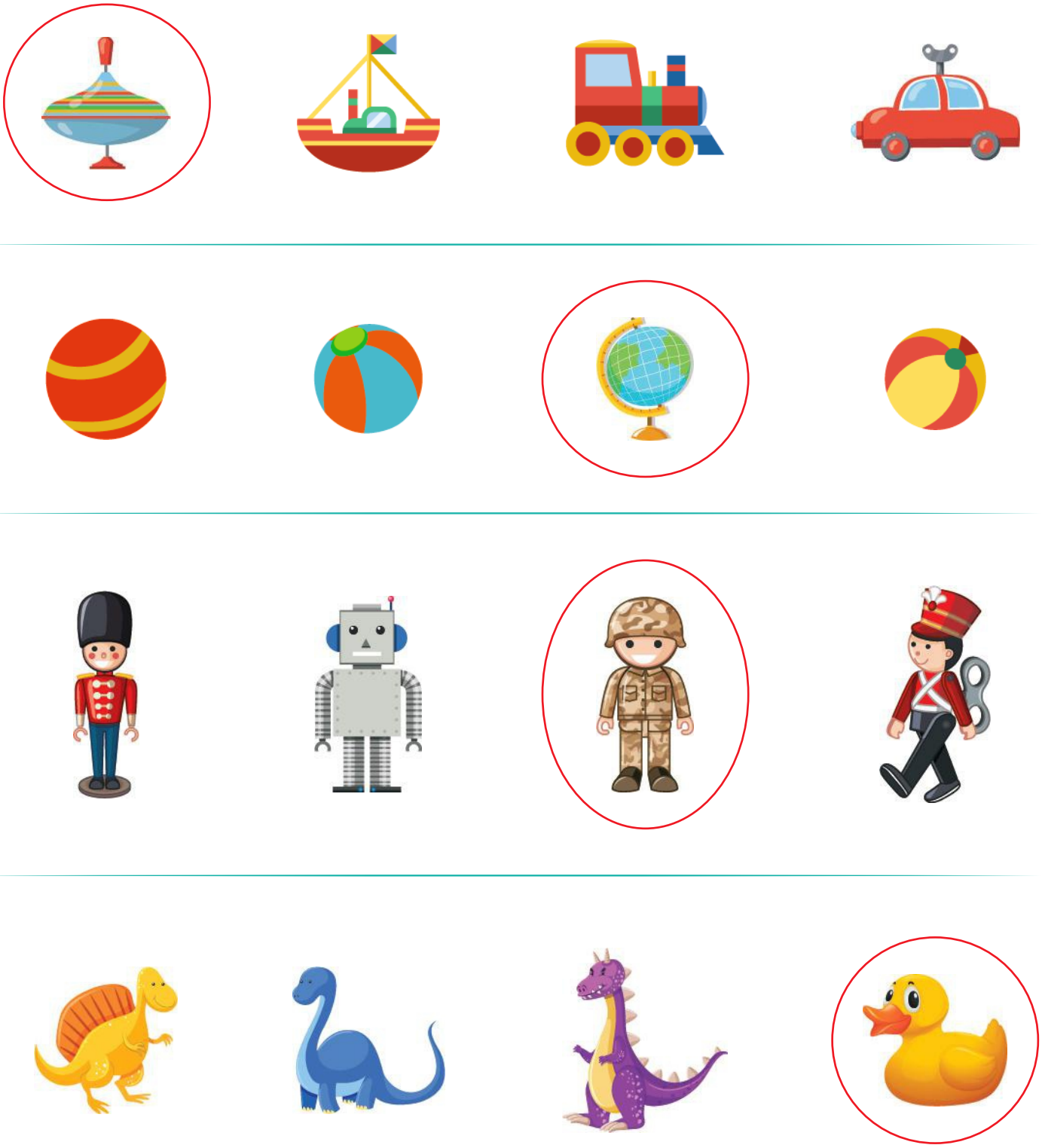

SARASWATI
ENGLISH HIGH SCHOOL & JR. COLLEGE

Belong or not belong?

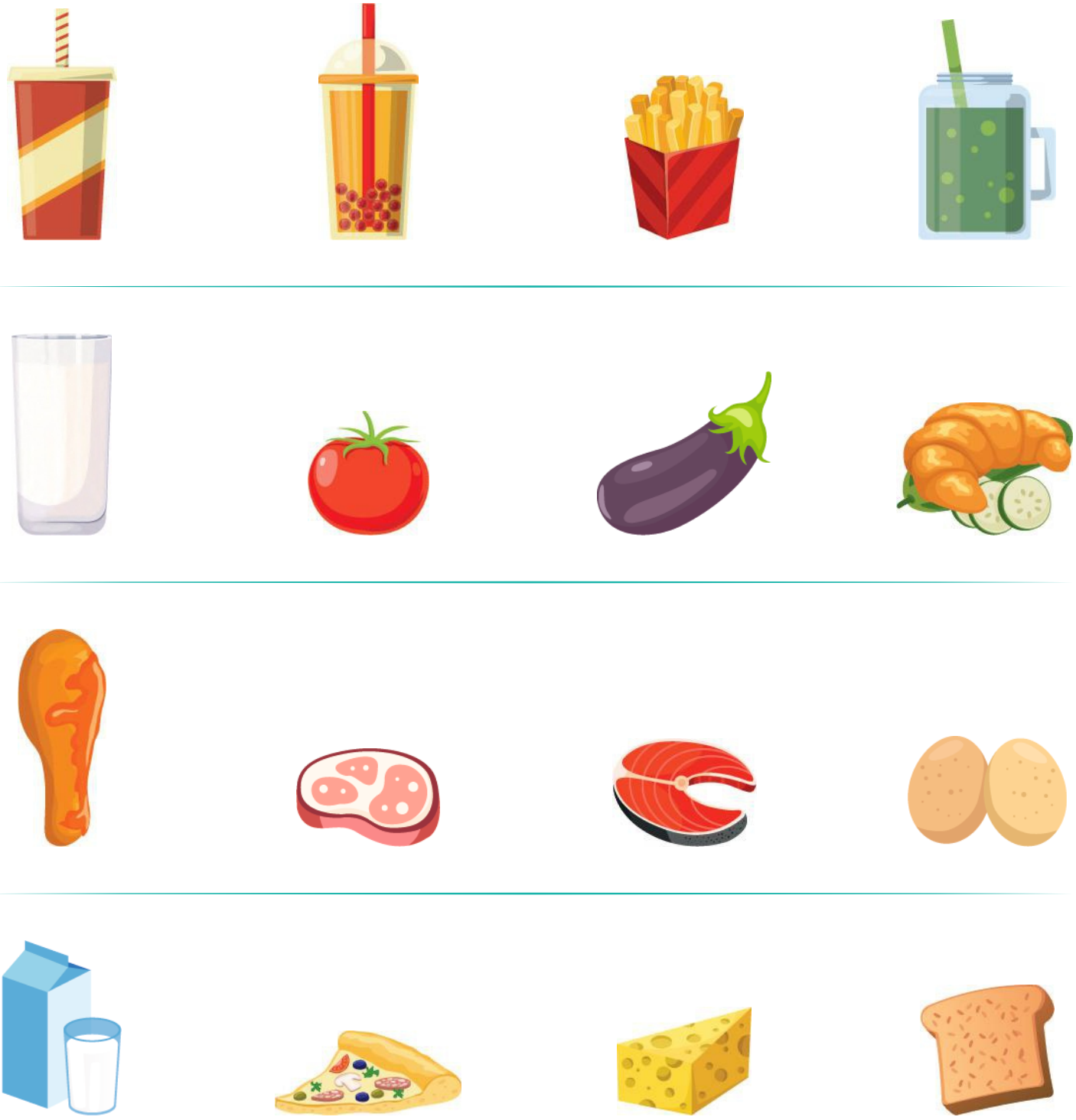

Grade 1 Data & Graphing Worksheet

Circle the picture that doesn't belong.

Belong or not belong?

Answers:

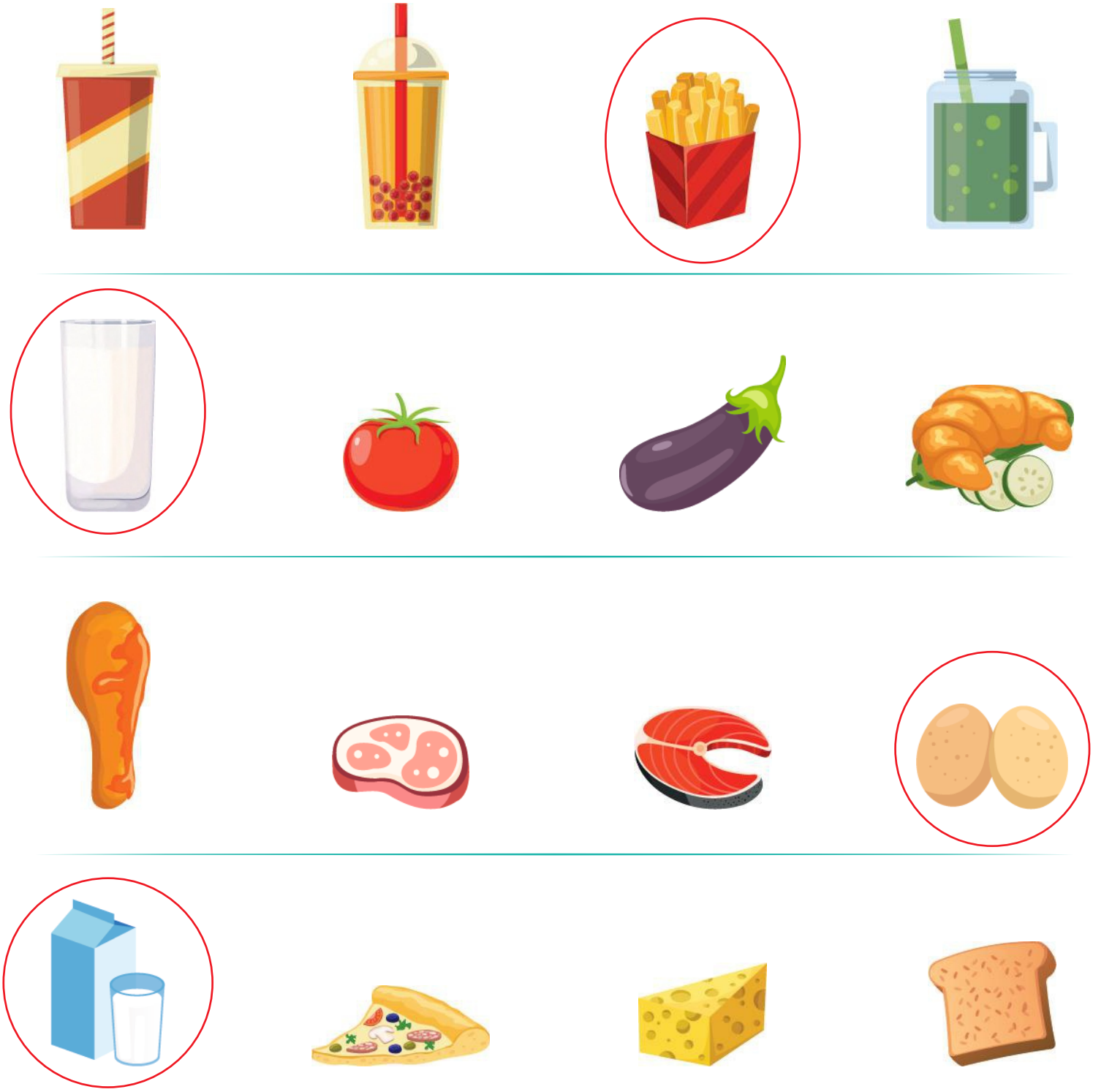

Sorting fruits and vegetables

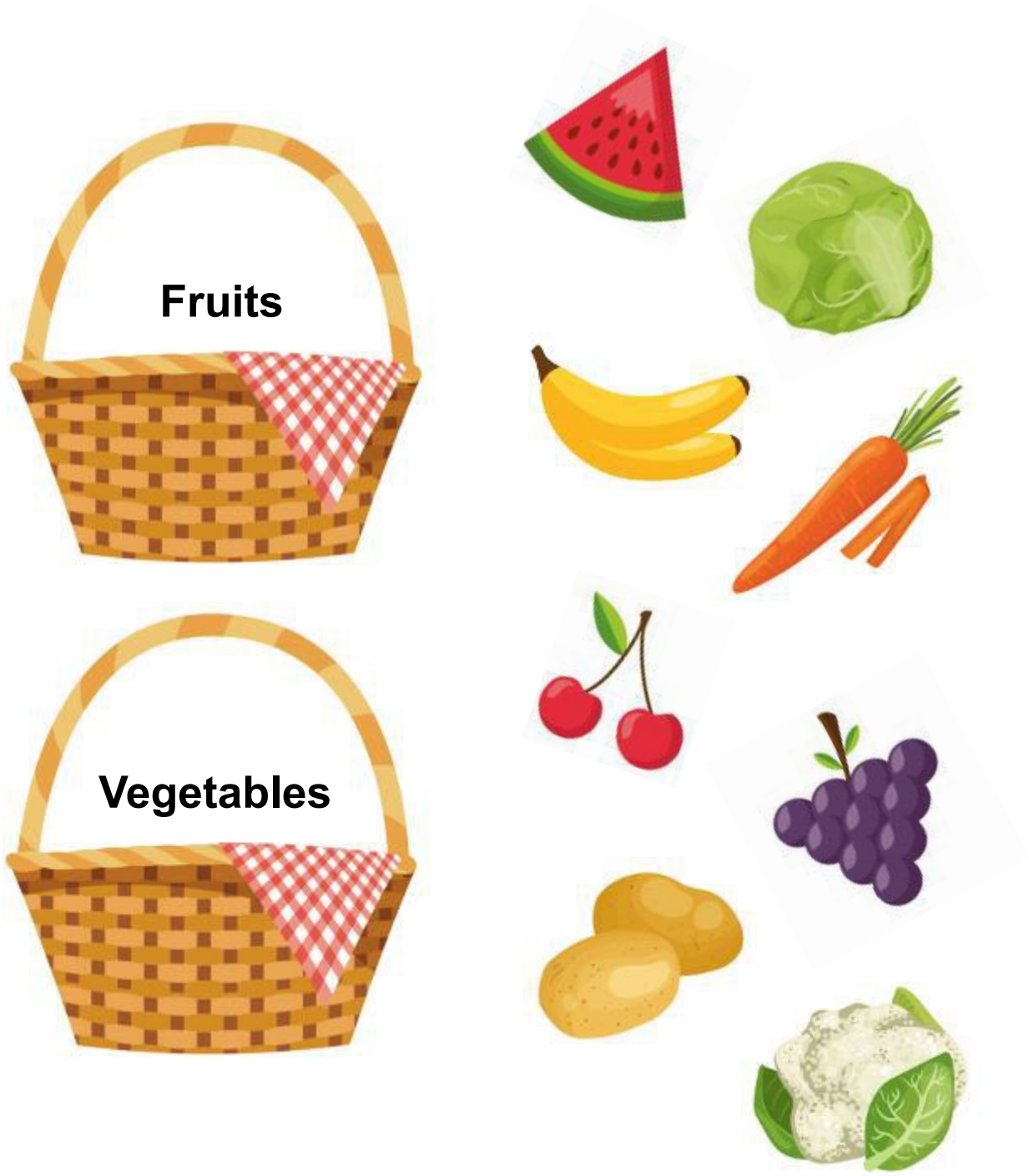

Data and Graphing Worksheet

Draw lines to place each item in the proper basket.

Answers

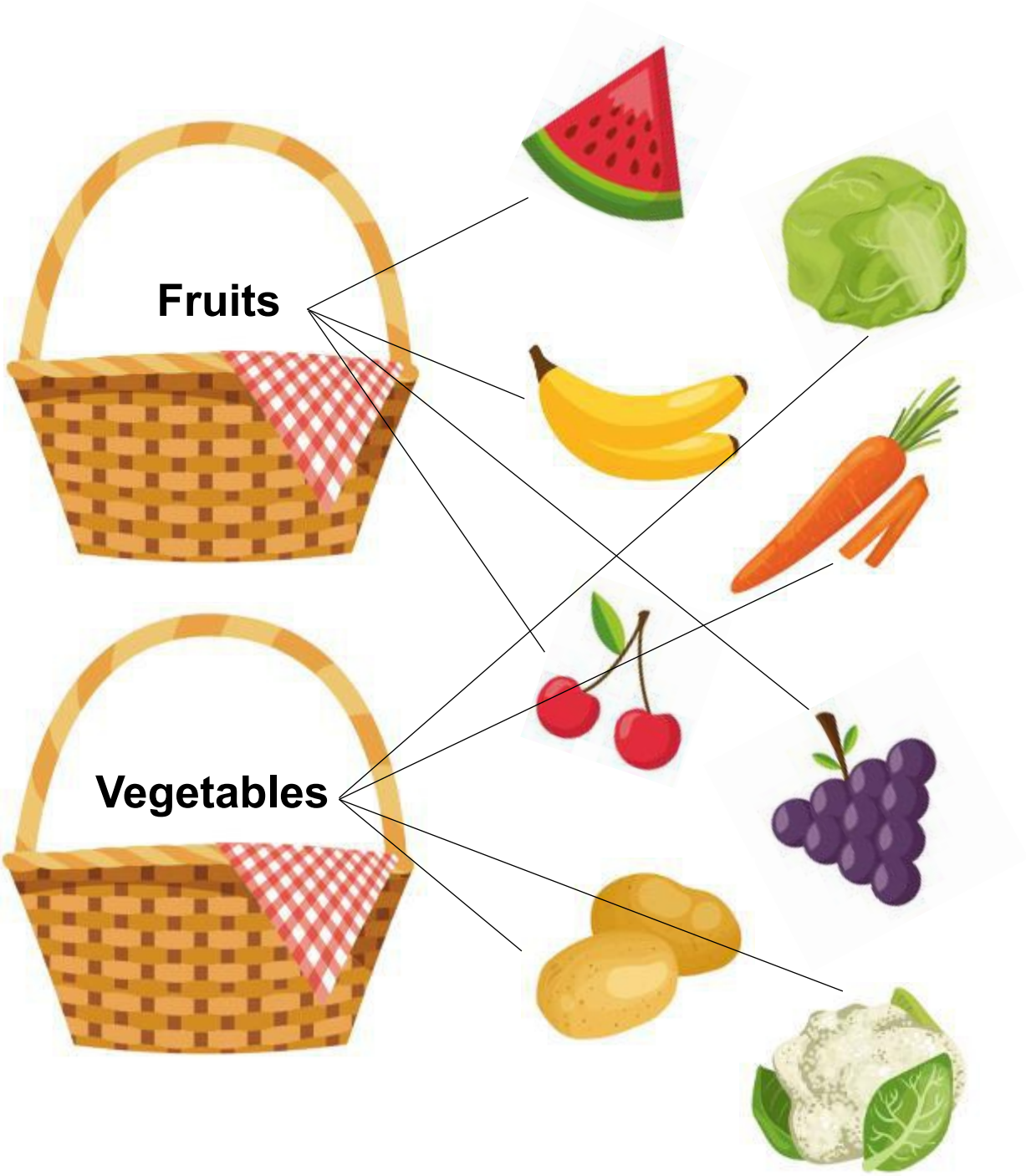

Sorting household items

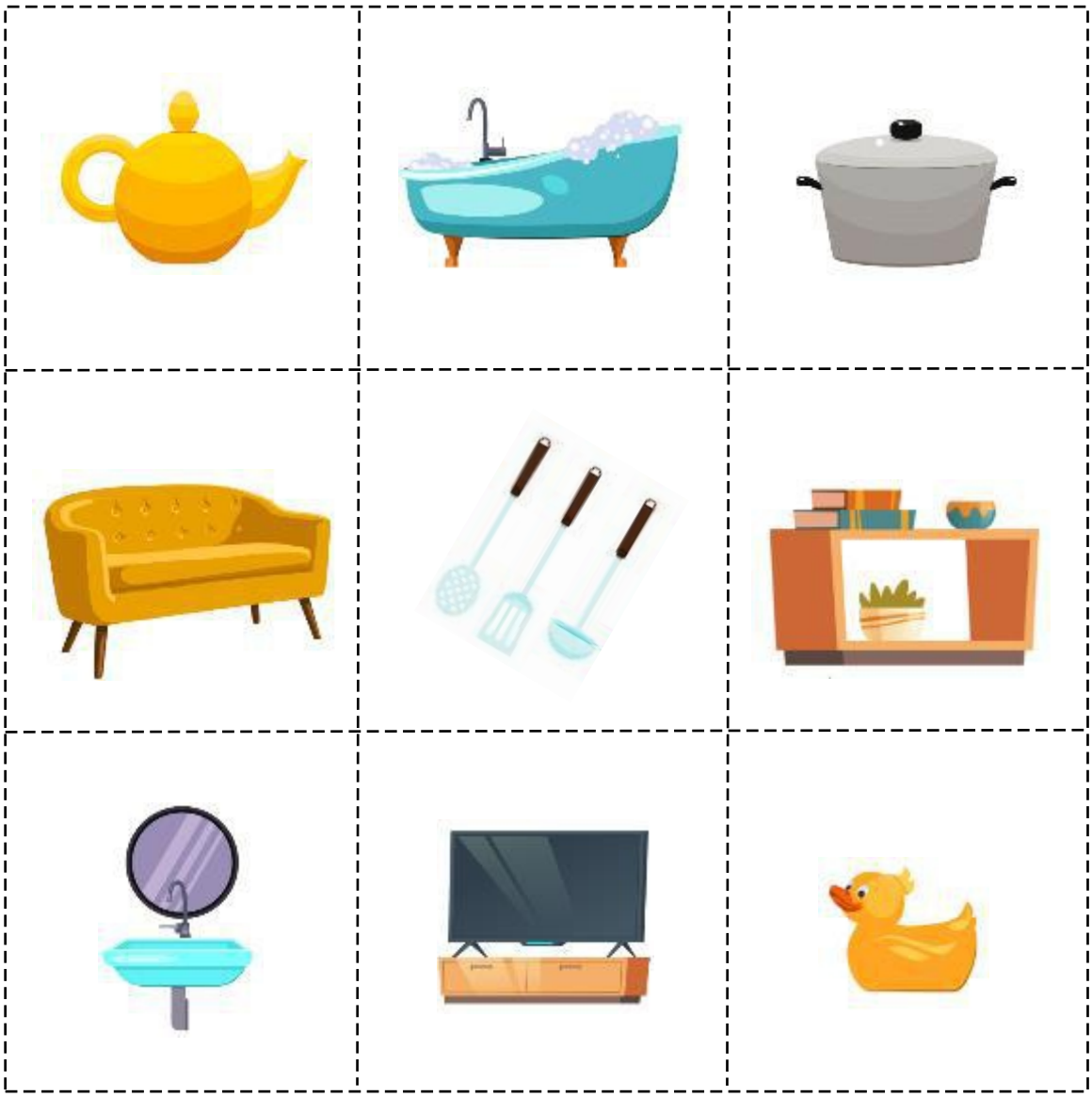

Data and Graphing Worksheet

Cut out the pictures and paste them into the room you think they belong.

Sorting household items

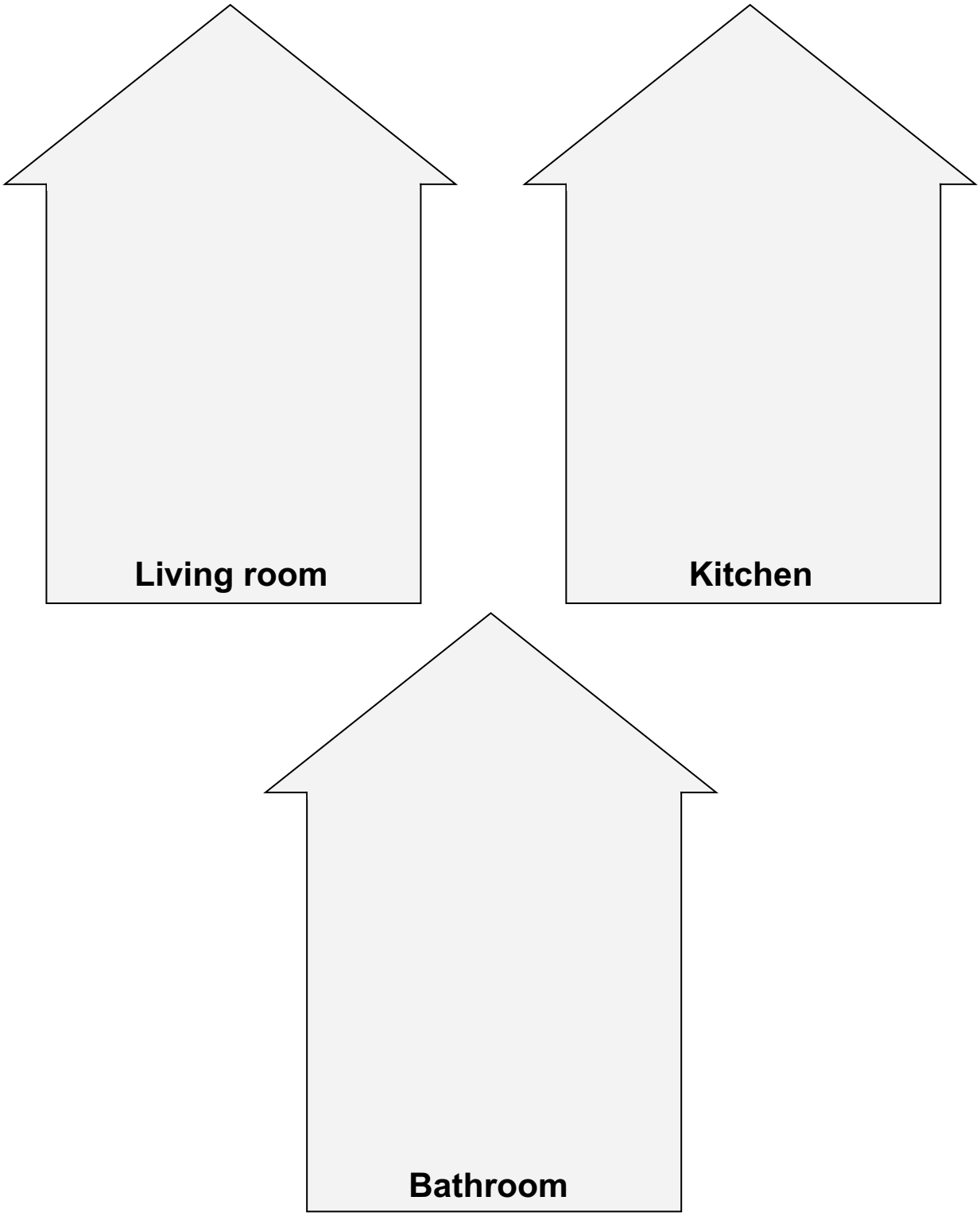

Data and Graphing Worksheet

Answers

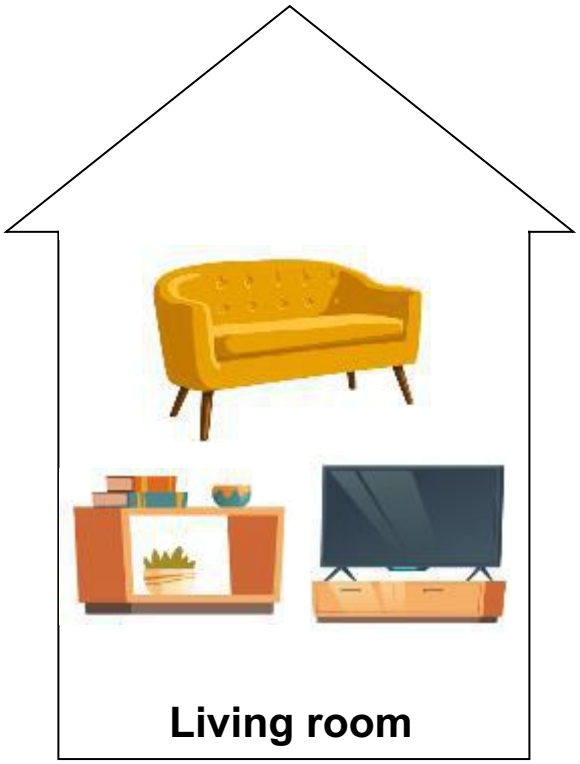

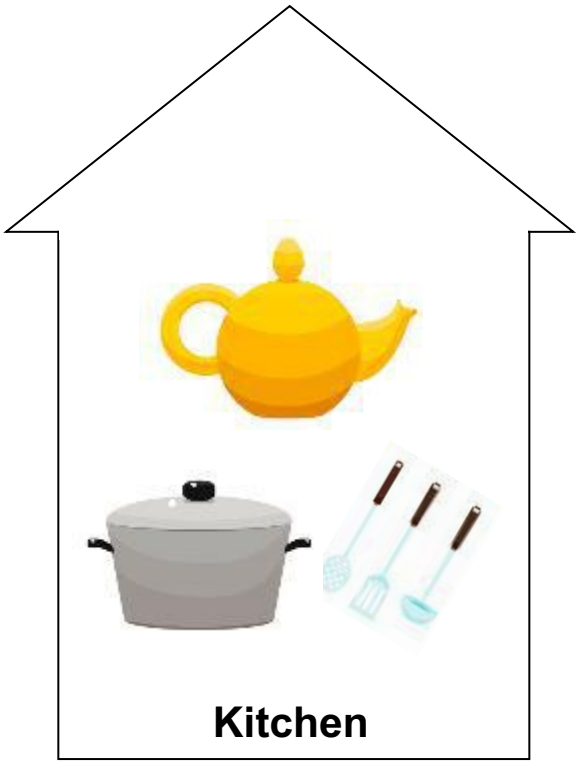

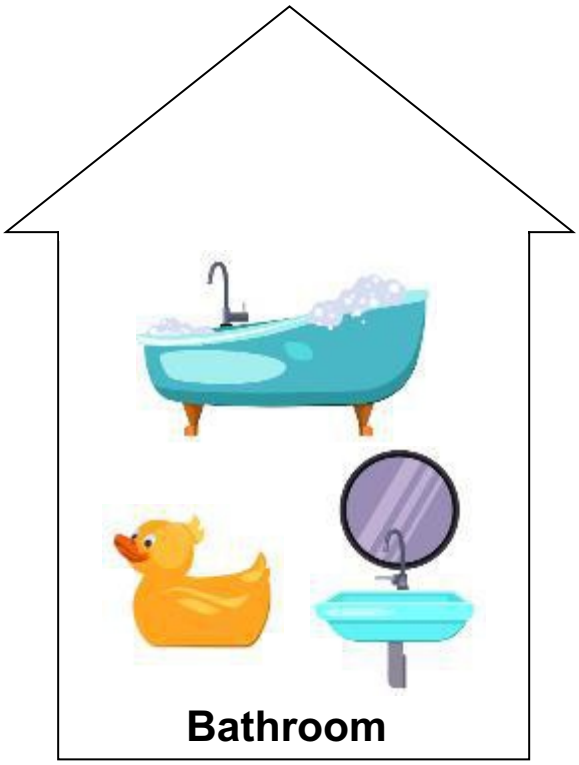

Sorting animals into groups

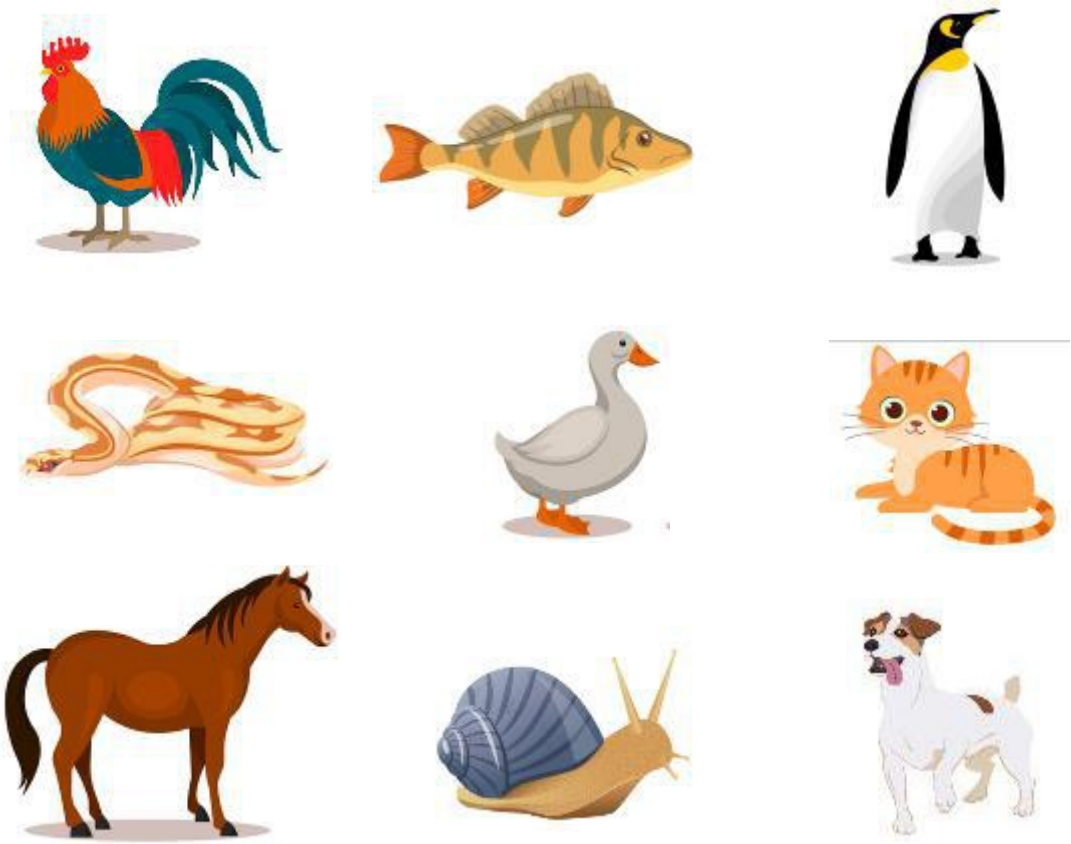

Data and Graphing Worksheet

Draw lines to connect and sort each animal according to their number of legs.

4 - legs	2 - legs	0 - legs

Answers

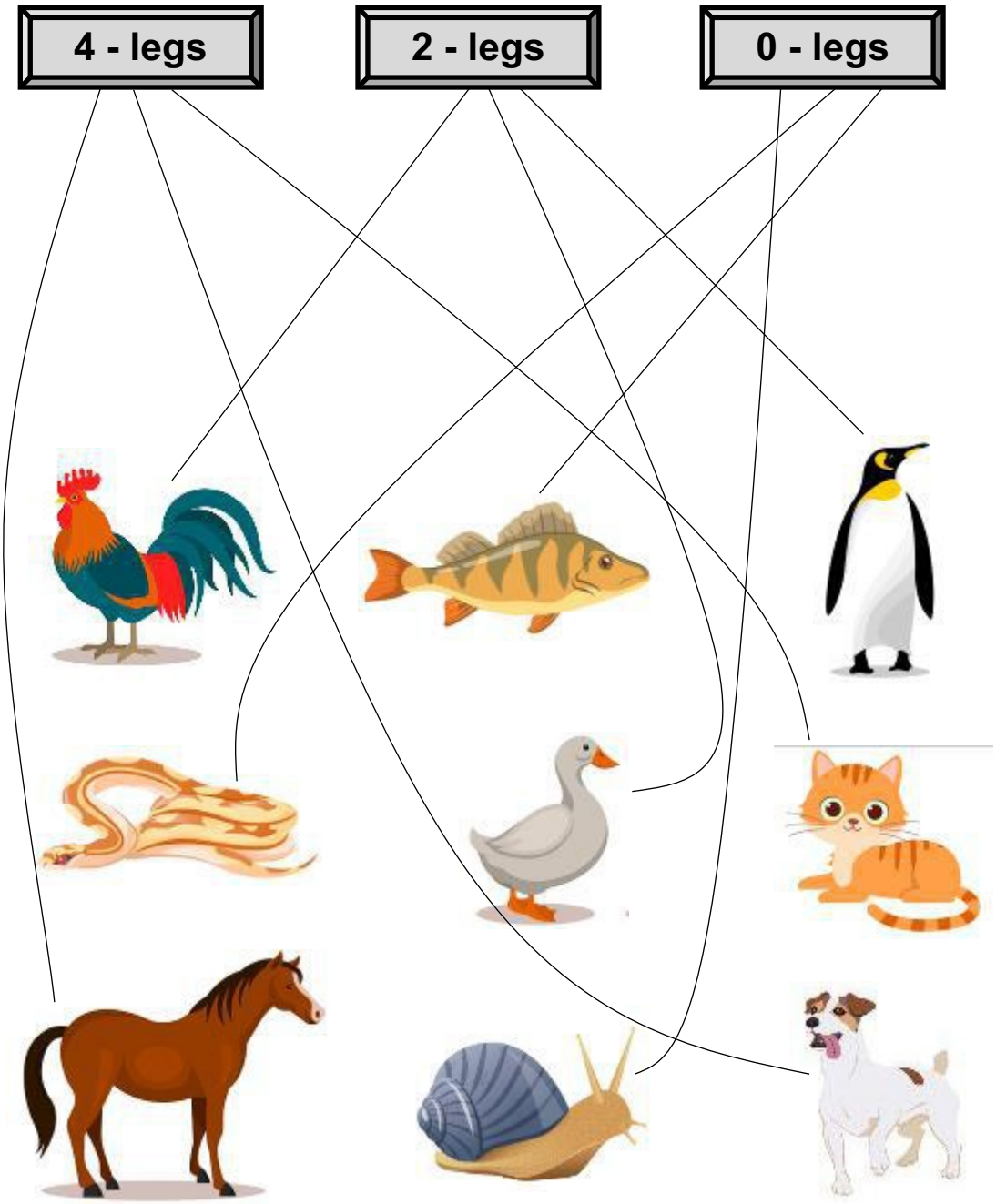

Sort and count leaves and flowers

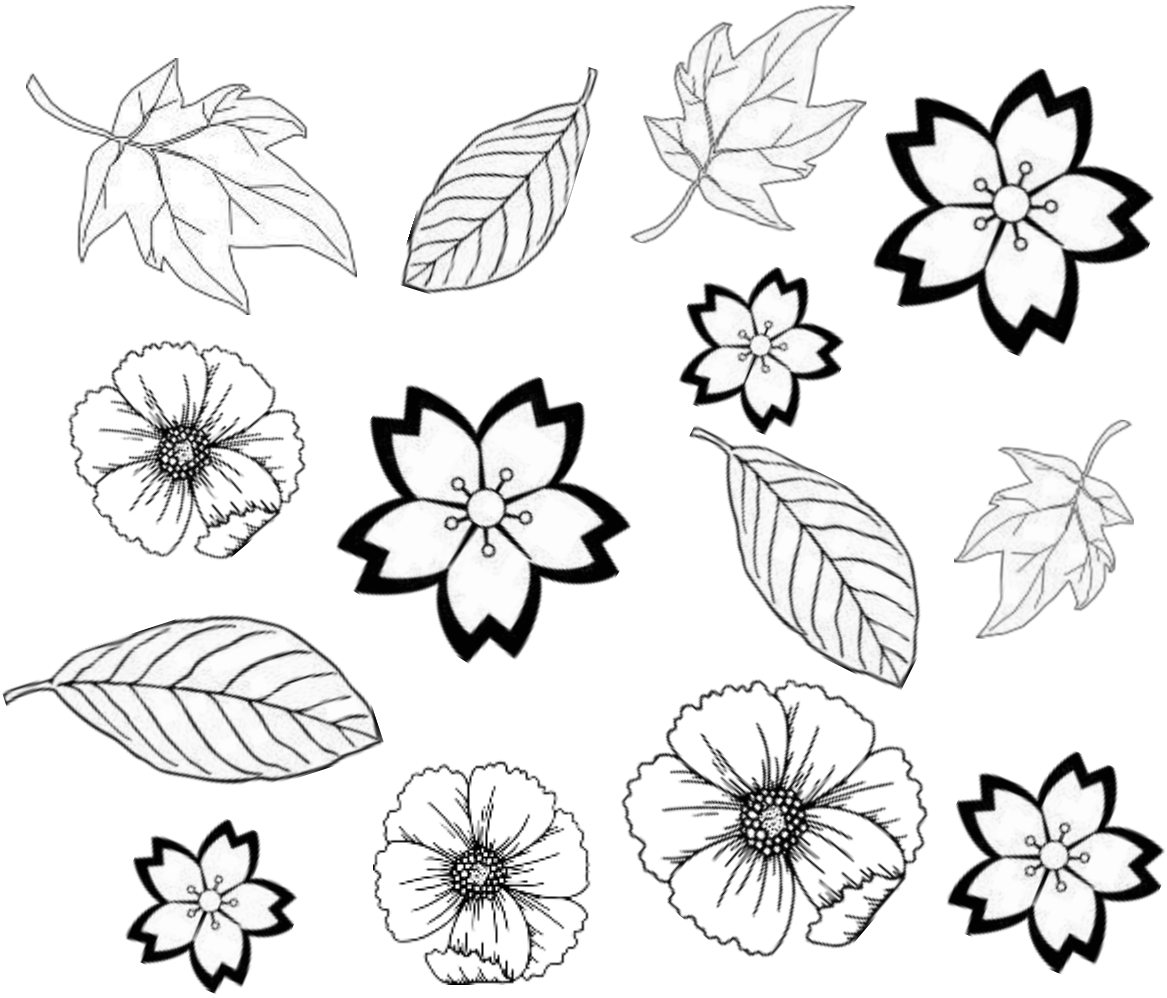

Data and Graphing Worksheet

Color the flowers red and leaves green. Count and write the total number of each item.

flowers	leaves

Answers

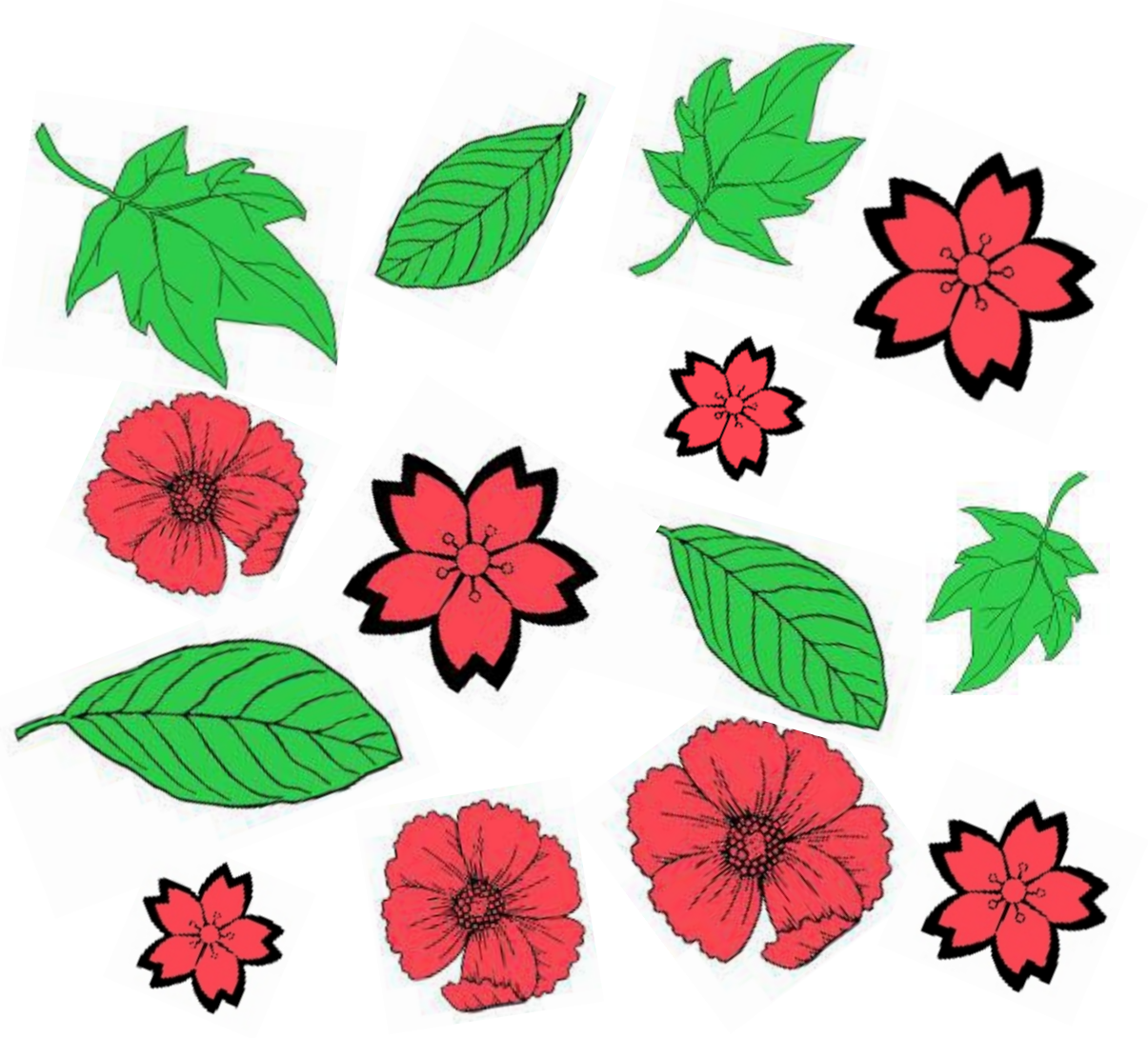

flowers	leaves
8	6

Sort and count desserts

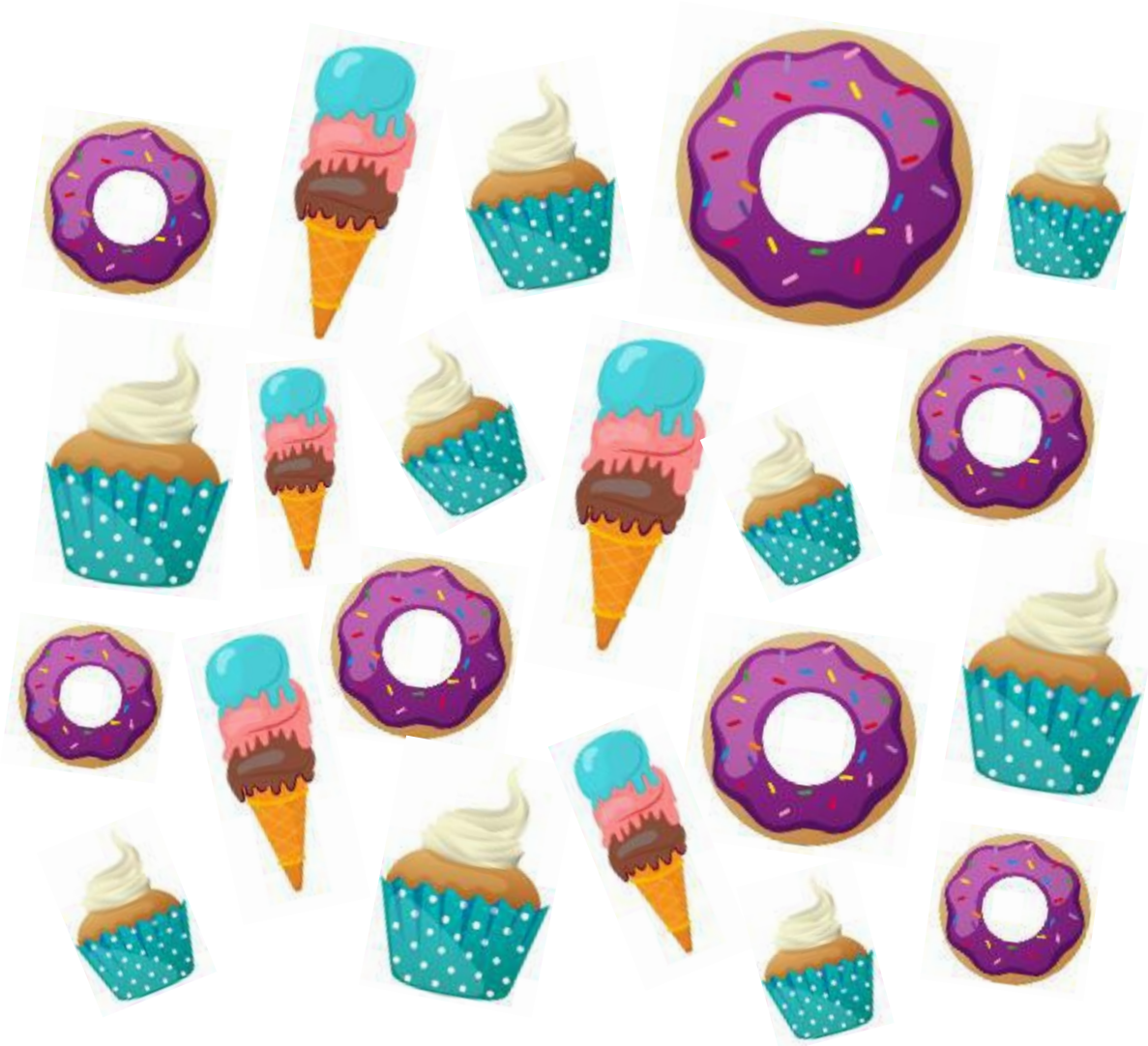

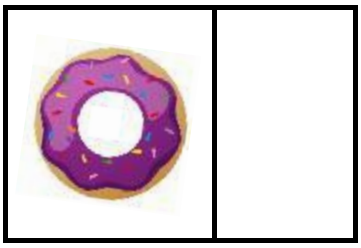

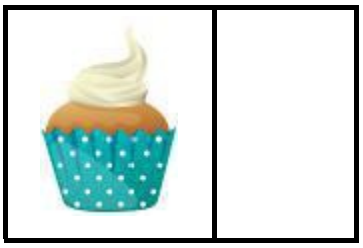

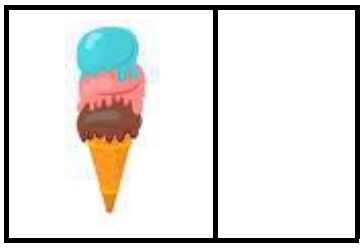

Data and Graphing Worksheet

Count each dessert and write the numbers in the boxes.

Answers

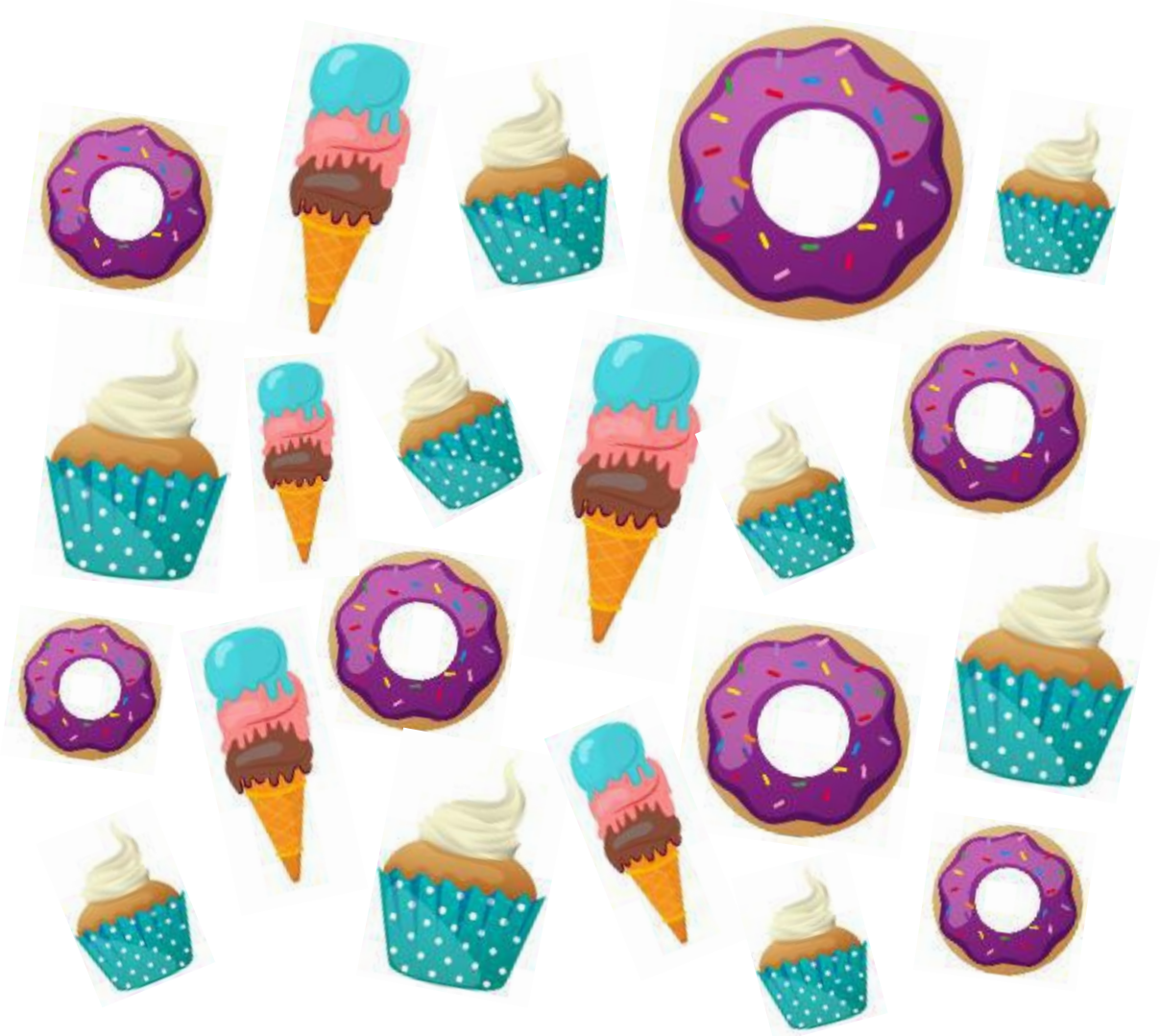

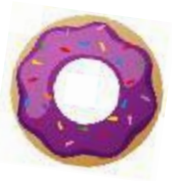	7
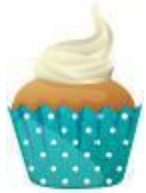	9
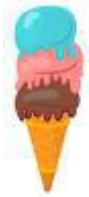	5

Sort and count different colors of cars

Data and Graphing Worksheet

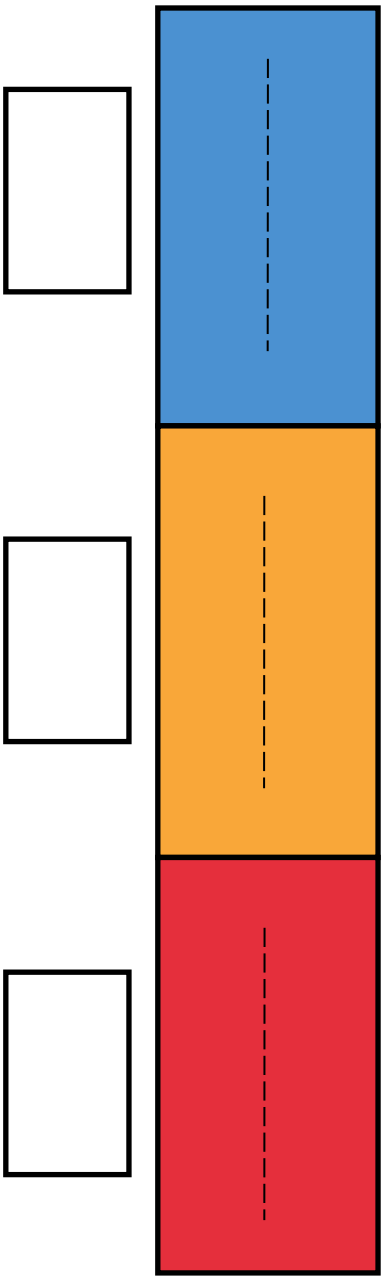

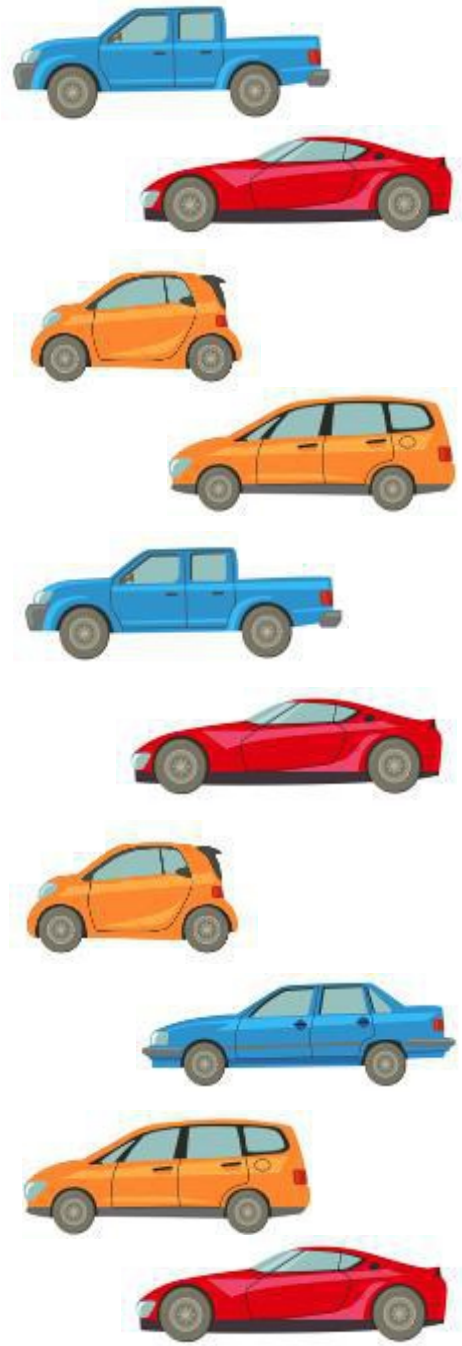

Draw a line to match the color of each car.
Then, count and write the totals for each color.

Answers

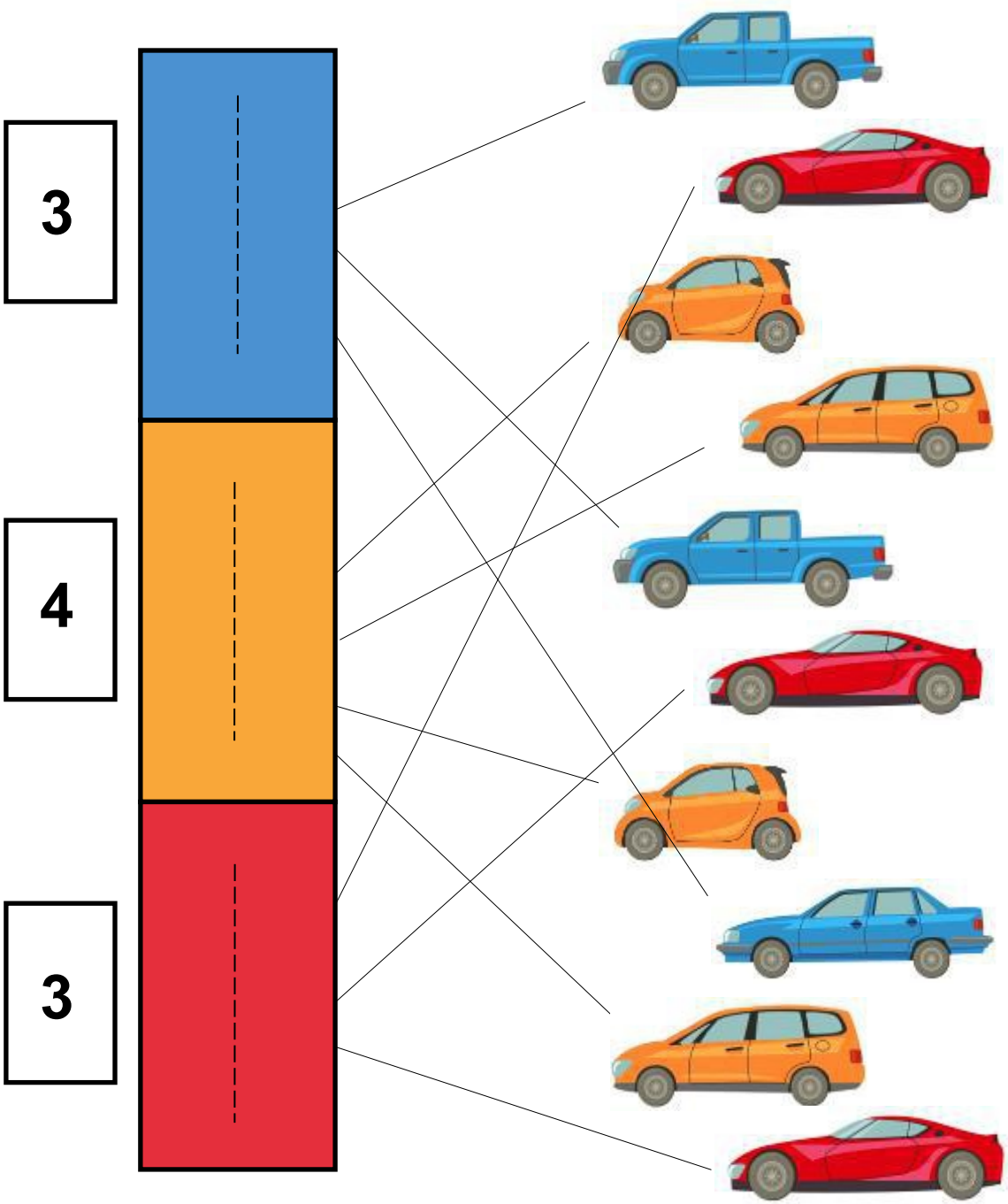

Sort and count the shapes

Data and Graphing Worksheet

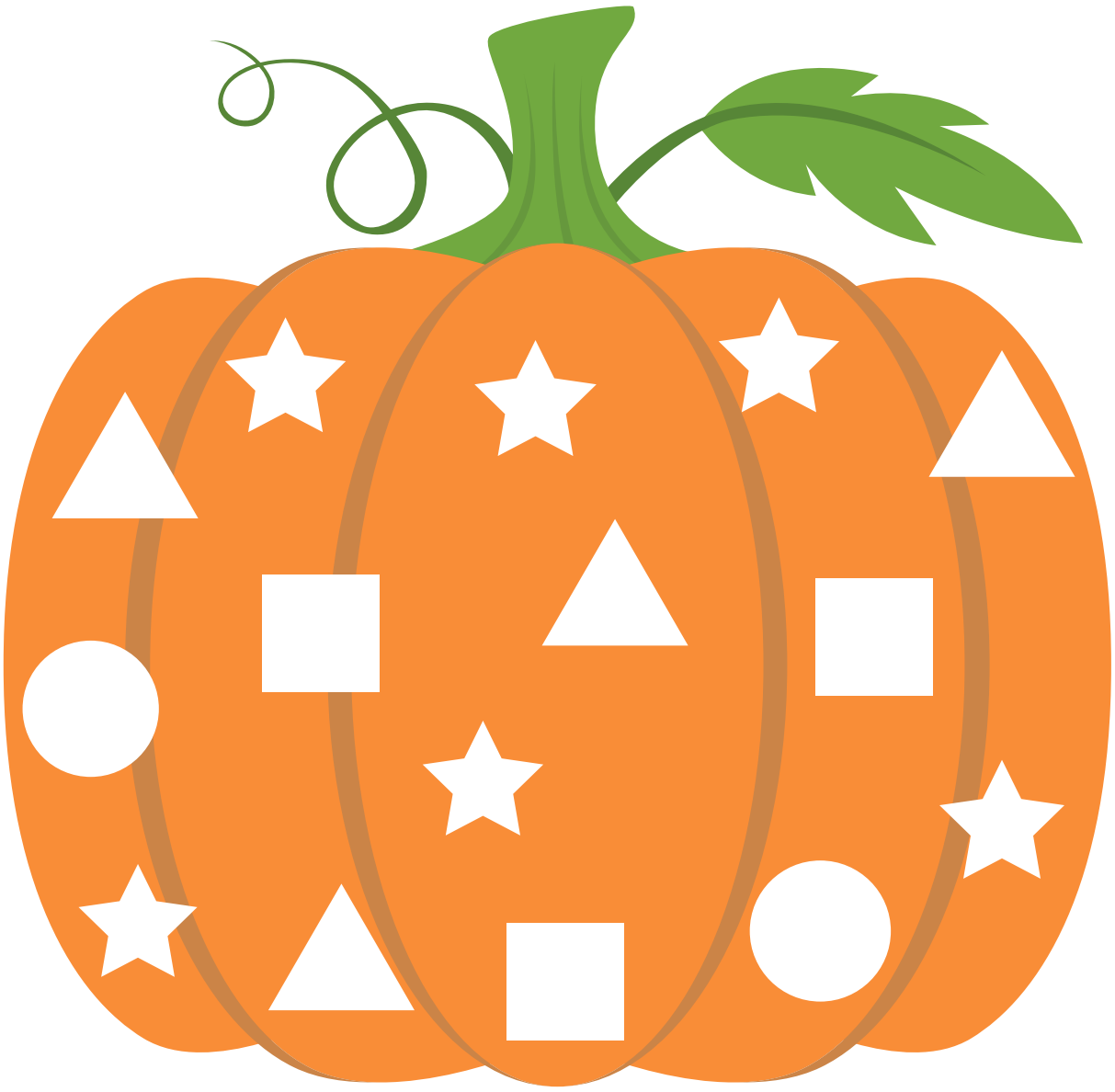

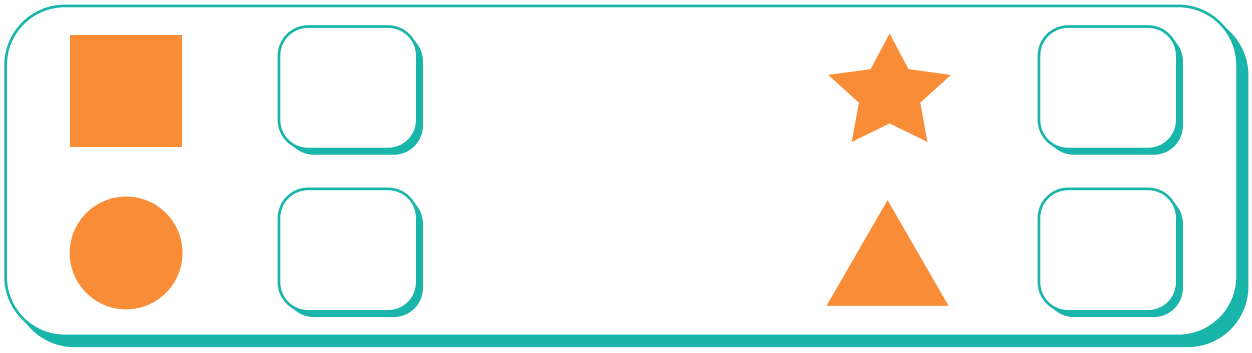

Count how many of each type there are.

Answers

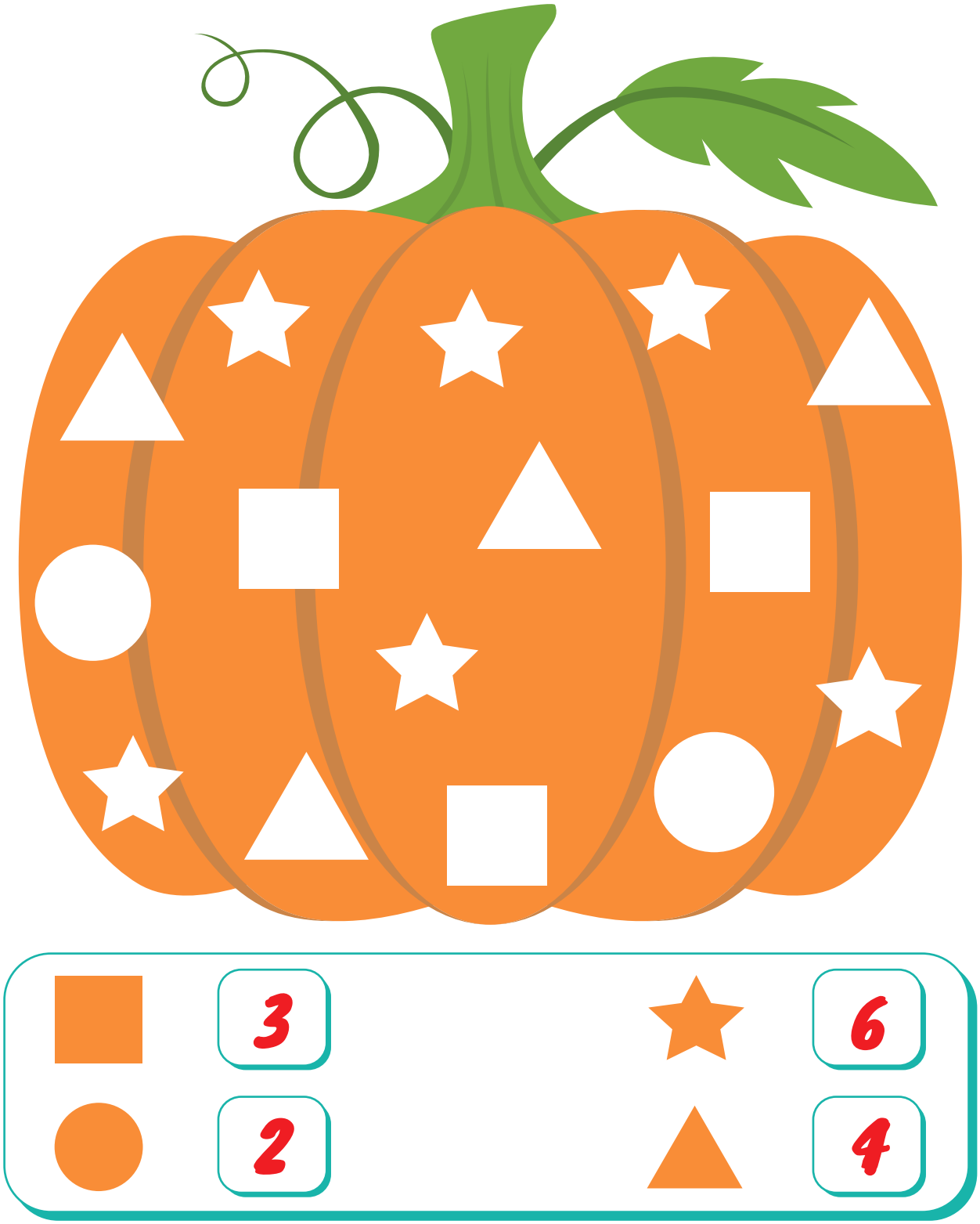

SARASWATI
ENGLISH HIGH SCHOOL & JR. COLLEGE

Sort and count the planets

Data and Graphing Worksheet

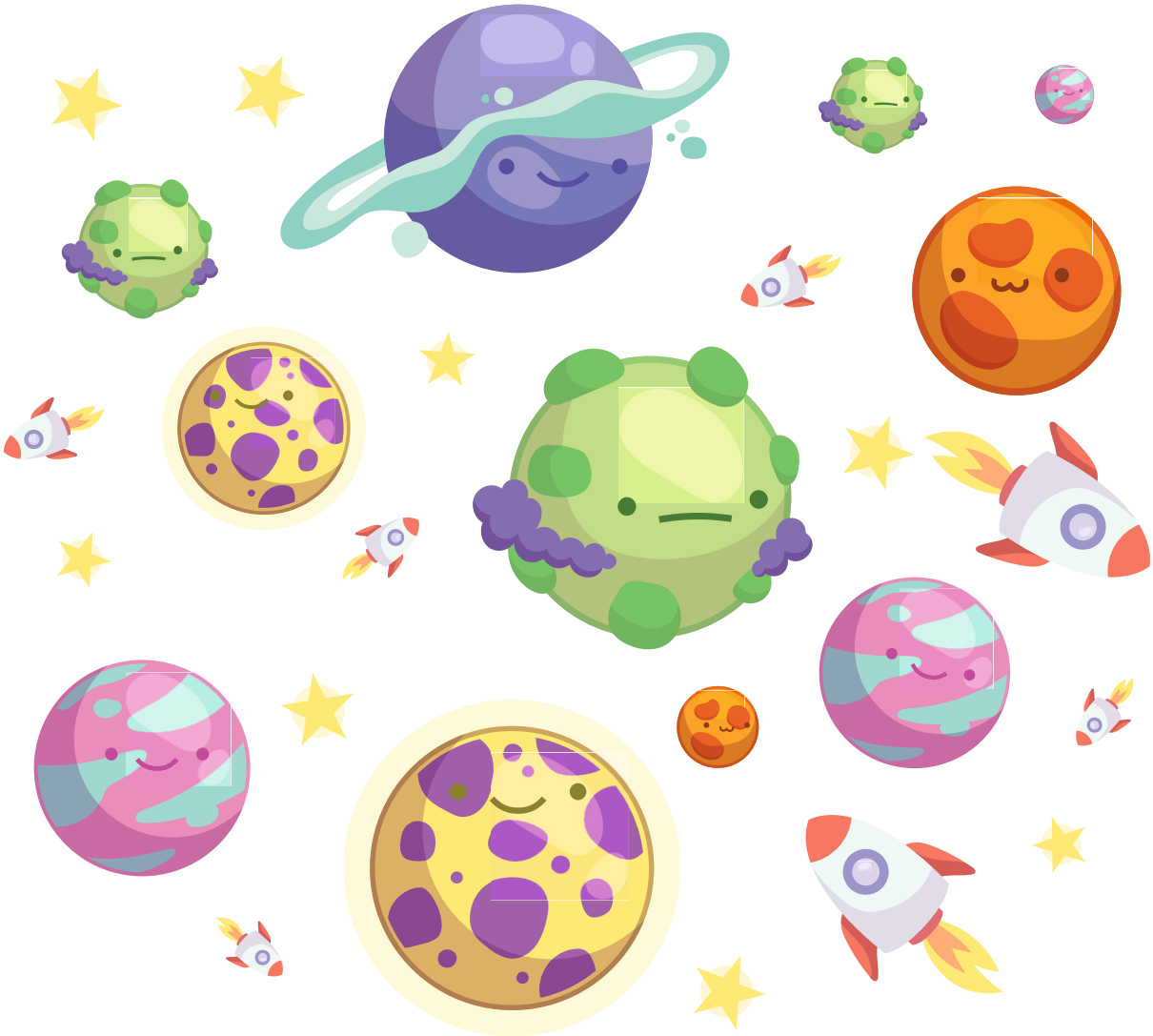

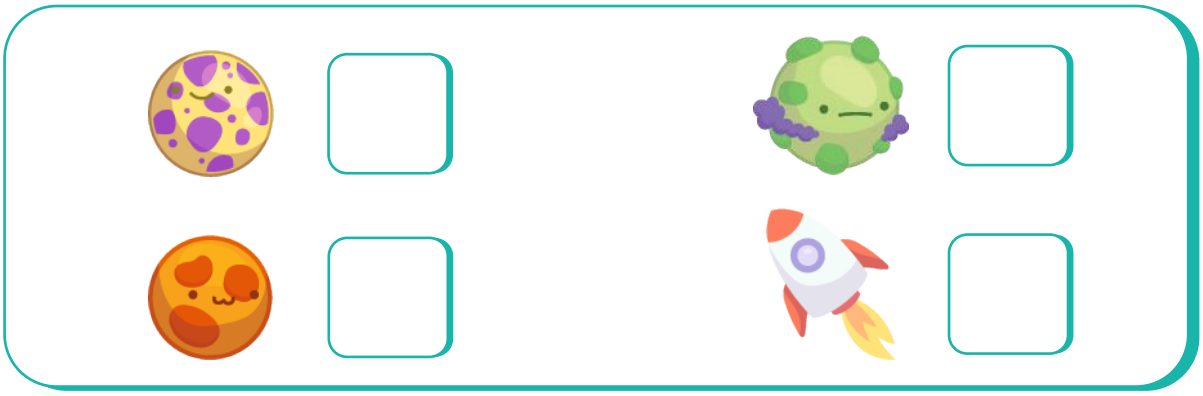

Count how many of each type there are.

Answers

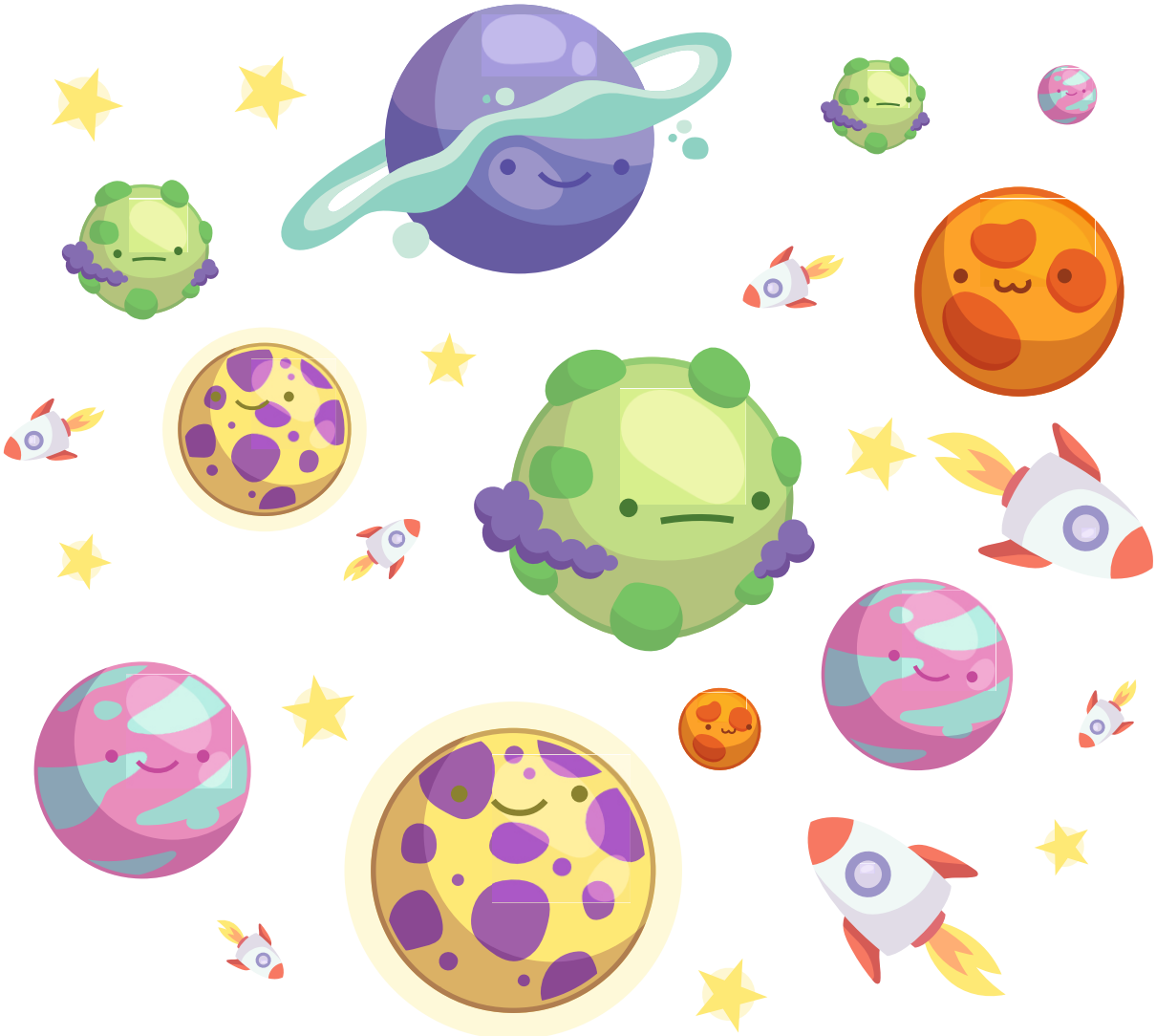

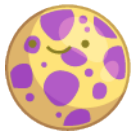

2

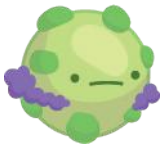

3

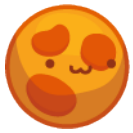

2

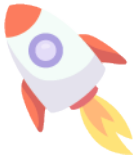

7

SARASWATI
ENGLISH HIGH SCHOOL & JR. COLLEGE

Sort and count the beach items

Data and Graphing Worksheet

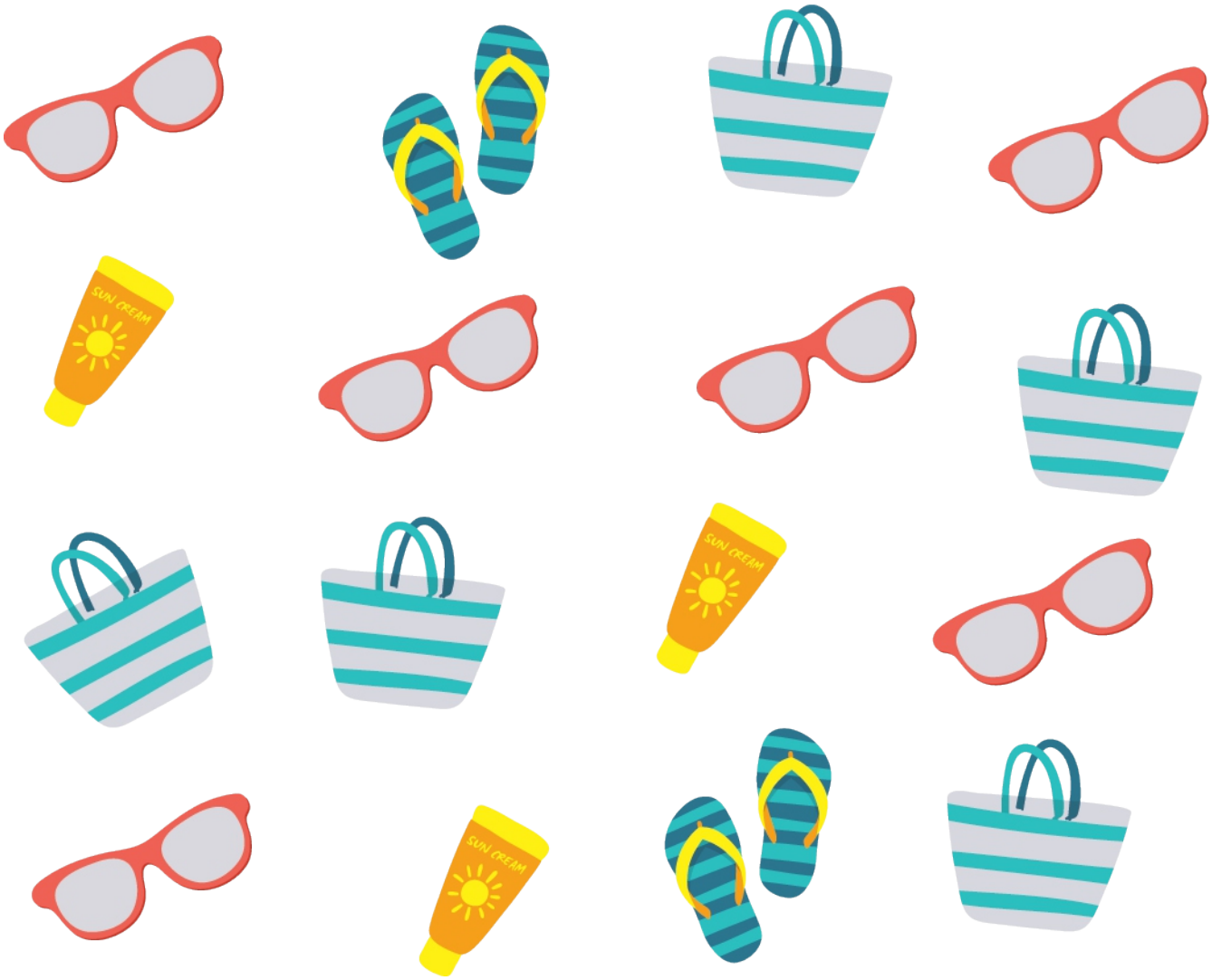

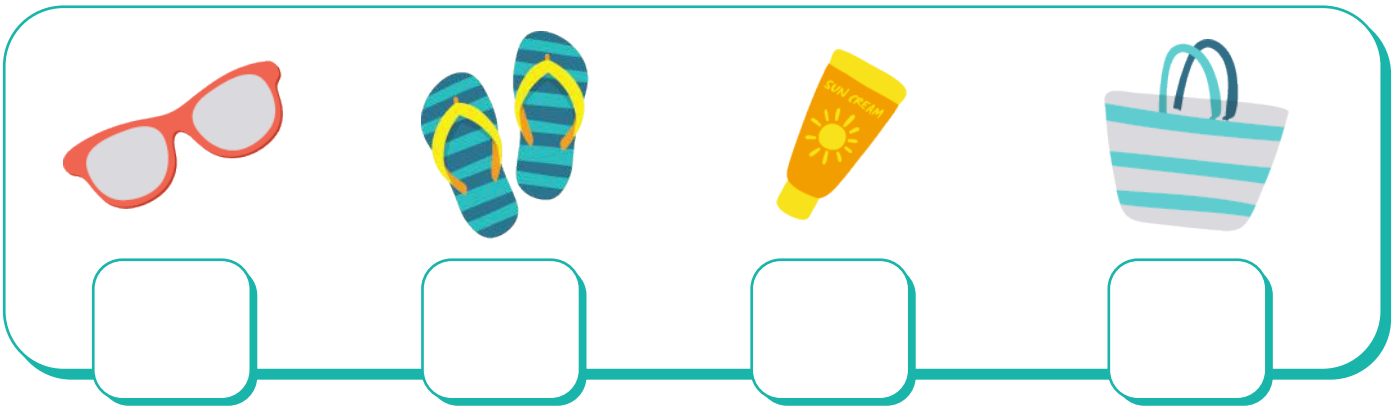

Count how many of each type there are.

Answers

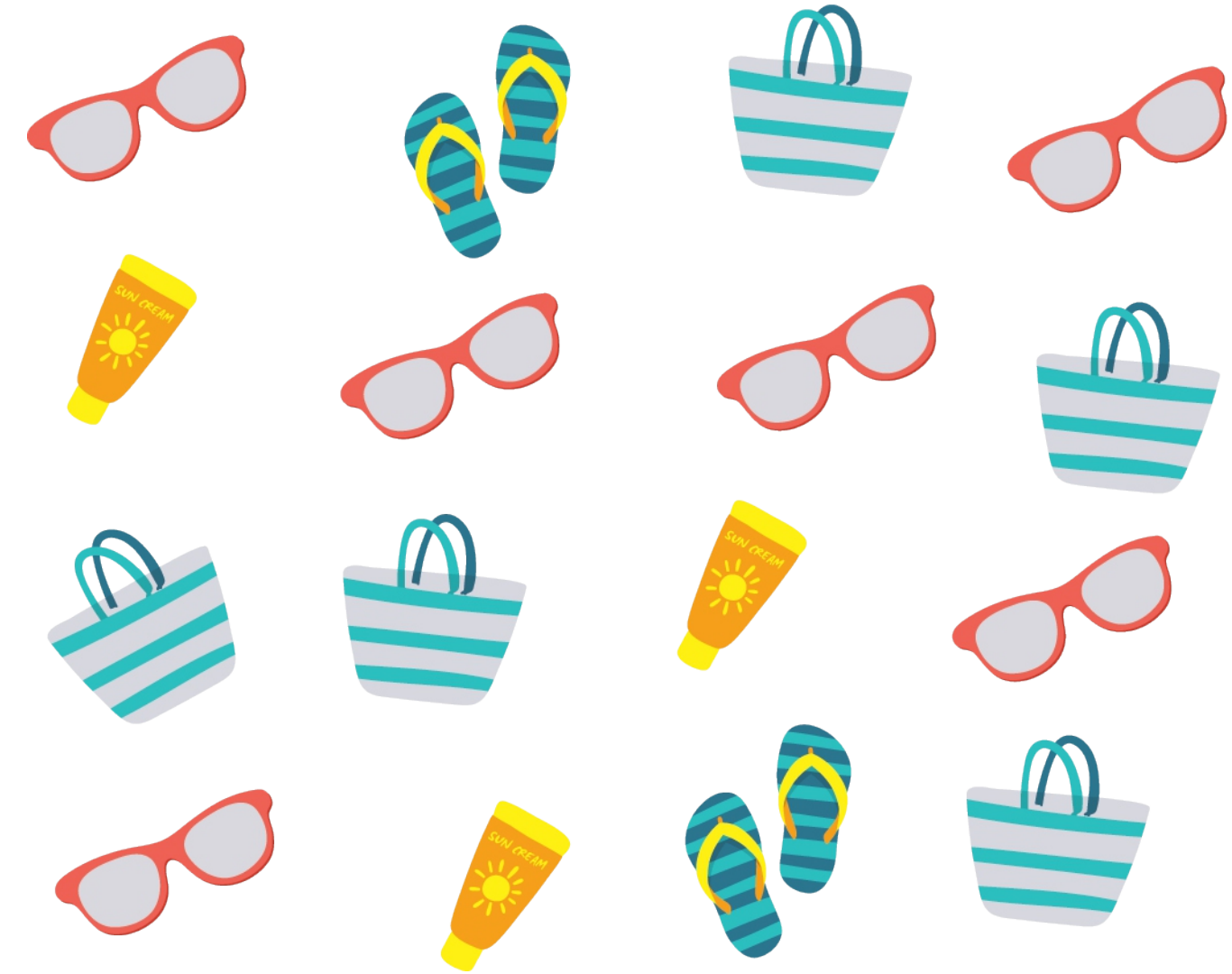

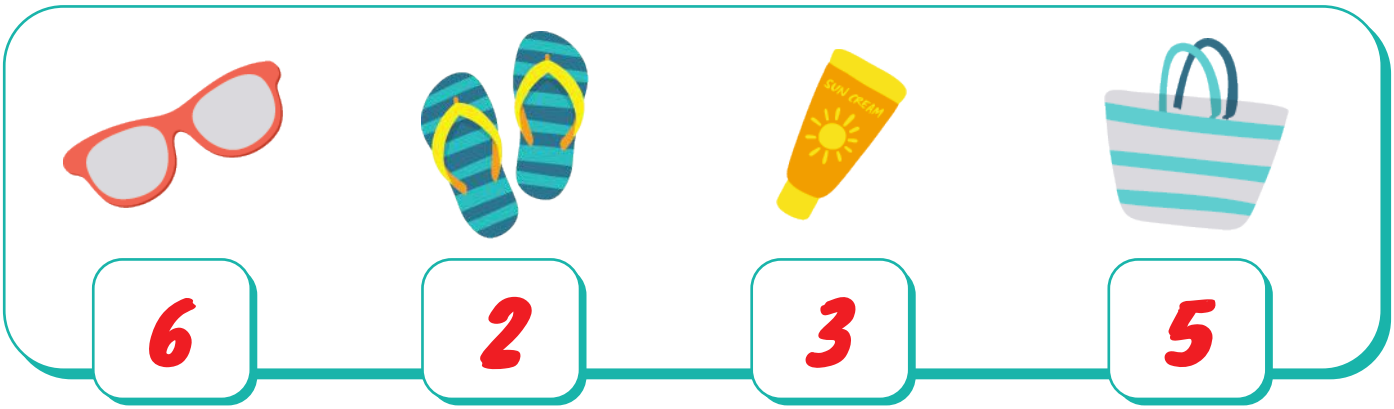

Counting tally marks

Data and Graphing Worksheet

Count the tally marks and write the number.

Tally marks	Number
𝍸 𝍷	
𝍸	
𝍸 𝍸	
𝍸 𝍷	
𝍷	
𝍸 𝍷	

Answers

Tally marks	Number
𝍸 𝍸 𝍸

Counting tally marks

Data and Graphing Worksheet

Count the tally marks and write the number.

Tally marks	Number
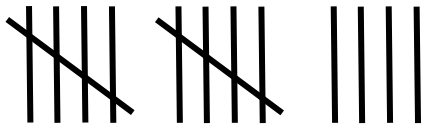	
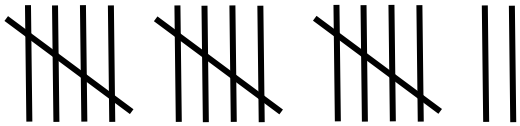	
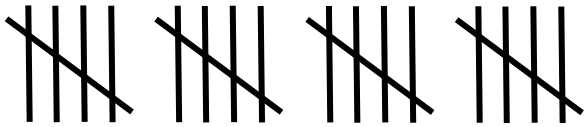	
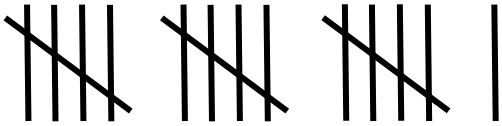	
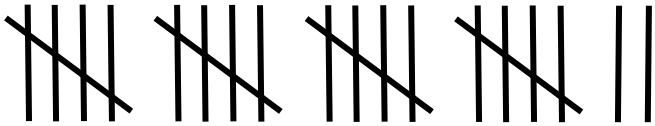	
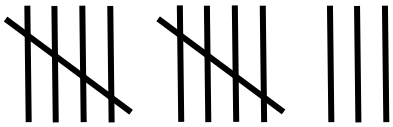	

Answers

Tally marks	Number
𝍸 𝍸 𝍷	14
𝍸 𝍸 𝍸 𝍷	17
𝍸 𝍸 𝍸 𝍸	20
𝍸 𝍸 𝍸 𝍷	16
𝍸 𝍸 𝍸 𝍸 𝍷	22
𝍸 𝍸 𝍷	13

Drawing tally marks

Data and Graphing Worksheet

Draw tally marks for each number.

	=	9
	=	5
	=	7
	=	2
	=	10

Answers

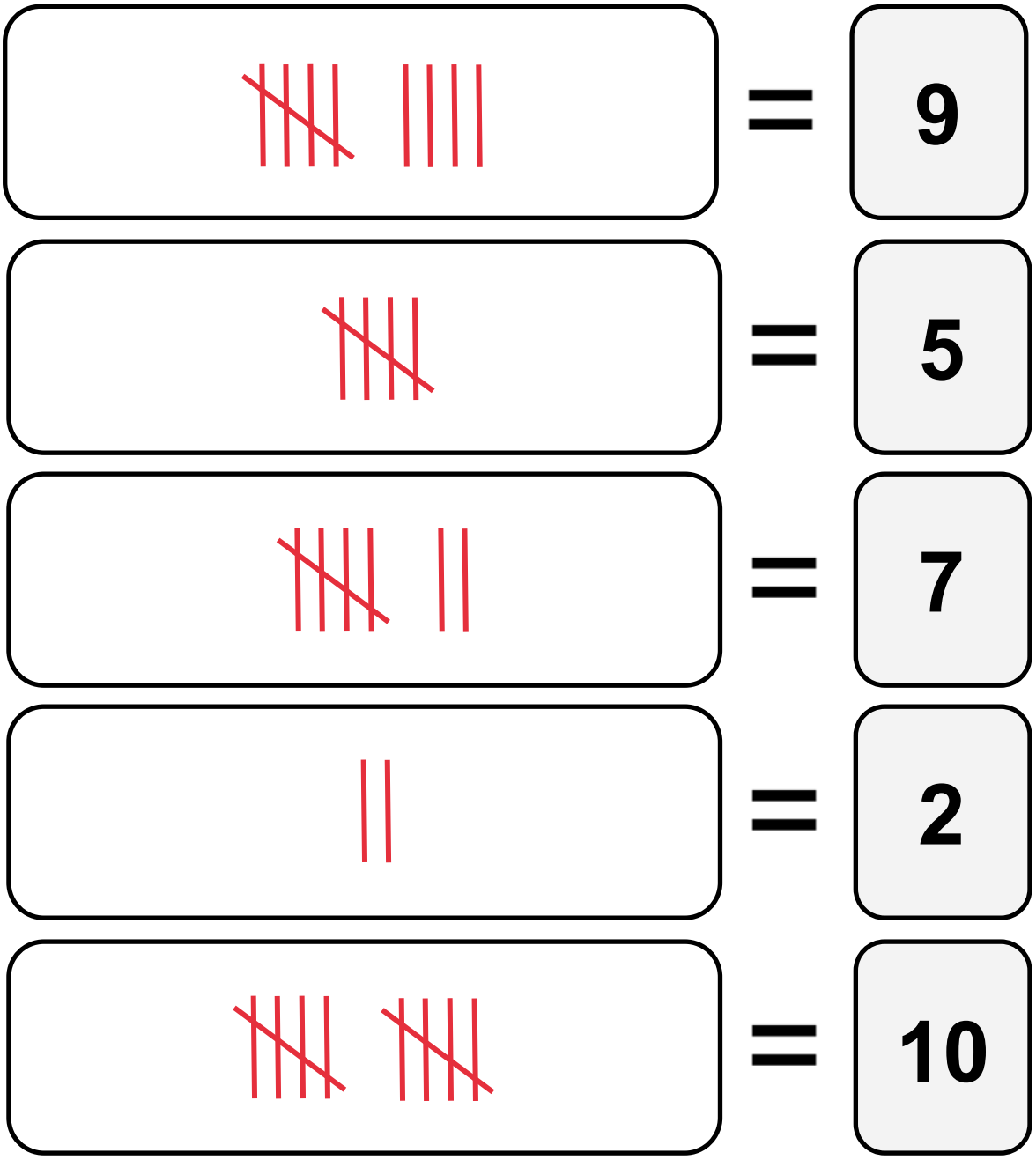

Drawing tally marks

Data and Graphing Worksheet

Draw tally marks for each number.

	=	18
	=	22
	=	15
	=	11
	=	25

Answers

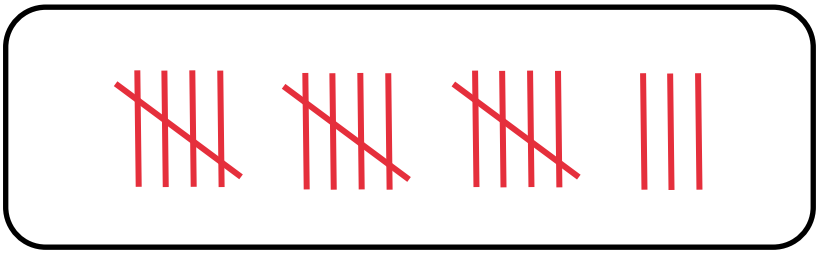 = 18

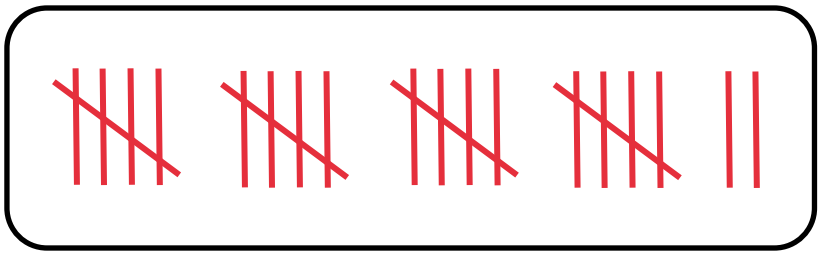 = 22

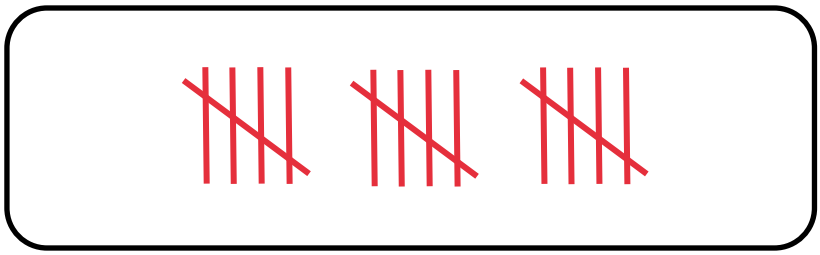 = 15

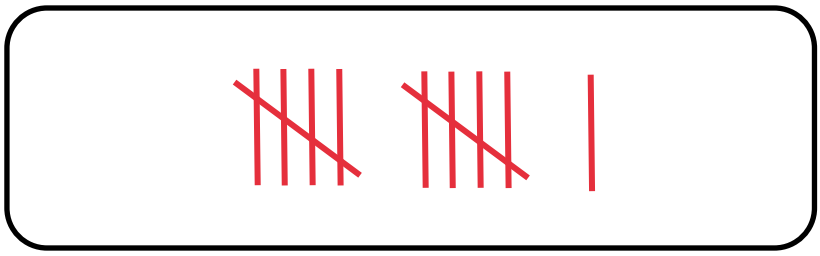 = 11

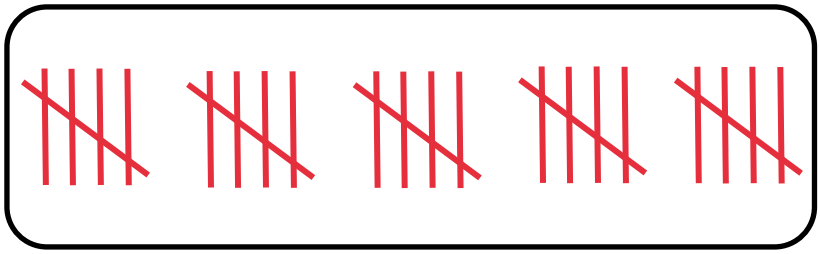 = 25

Count and draw tally marks

Data and Graphing Worksheet

Count the tally marks and write the number.

Tally marks	Number
IIII	
~~IIII~~	
~~IIII~~ II	
~~IIII~~ ~~IIII~~ IIII	

Draw tally marks for each number.

Tally marks	Number
	6
	2
	11
	15

Answers

Tally marks	Number
IIII	4
~~IIII~~	5
~~IIII~~ II	7
~~IIII~~ ~~IIII~~ IIII	14

Tally marks	Number
~~IIII~~ I	6
II	2
~~IIII~~ ~~IIII~~ I	11
~~IIII~~ ~~IIII~~ ~~IIII~~	15

Tally marks for shapes

Data and Graphing Worksheet

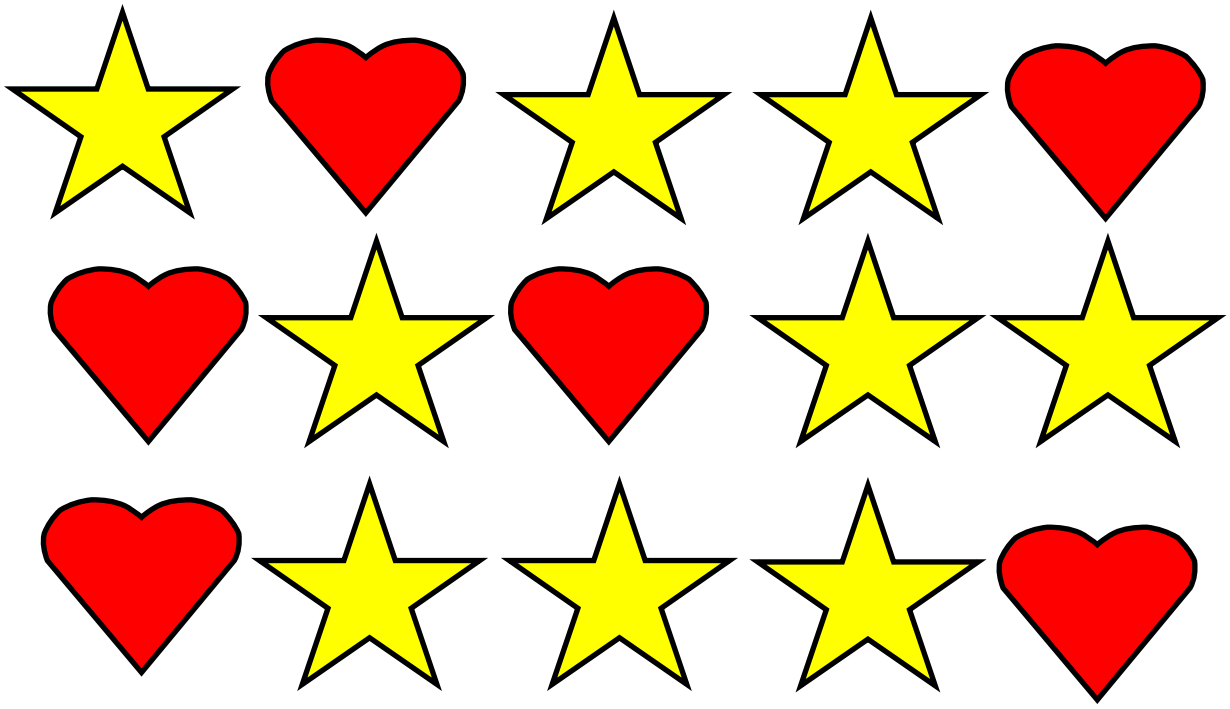

Cross out the shapes, adding tally marks to the table.

Write the total number of each shape.

Shape	Tally marks	Total
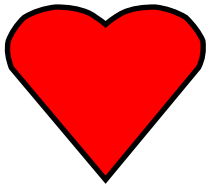		
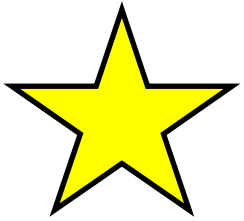		

Answers

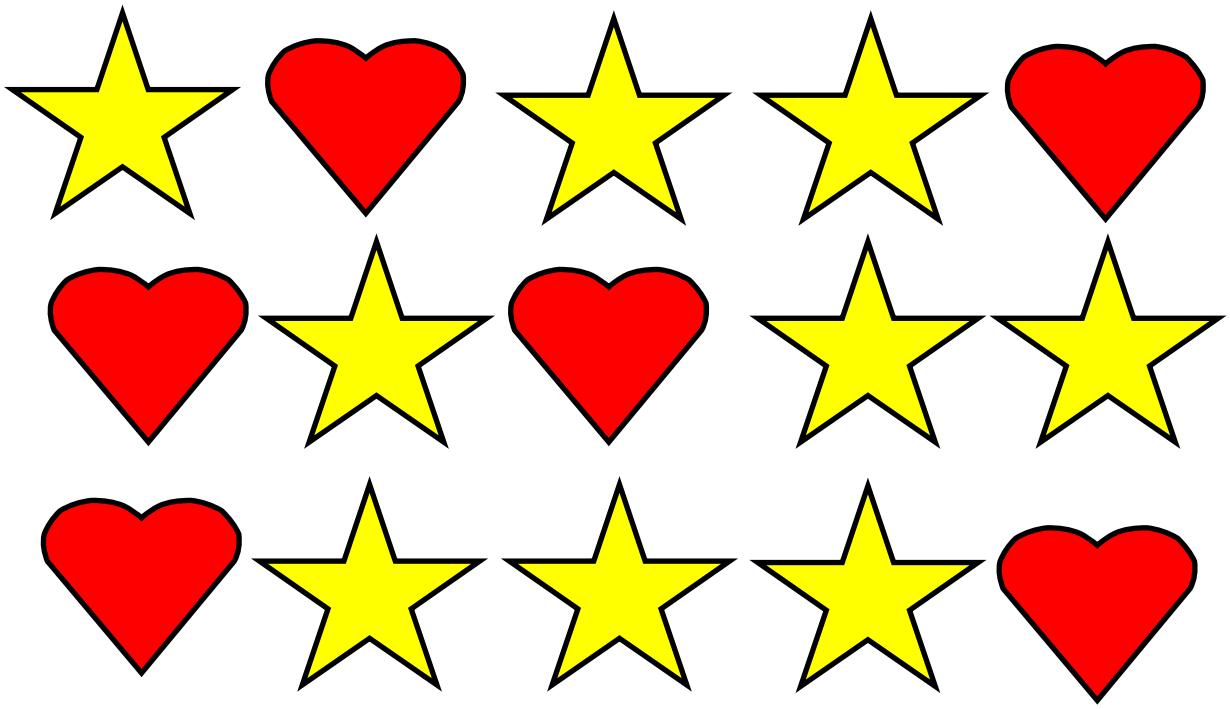

Shape	Tally marks	Total
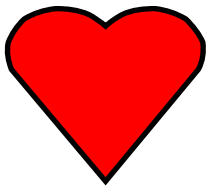	𝍸 I	6
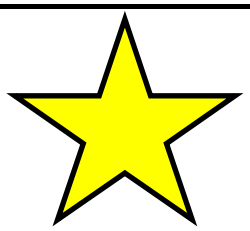	𝍸 IIII	9

SARASWATI
ENGLISH HIGH SCHOOL & JR. COLLEGE

School materials tally

Data and Graphing Worksheet

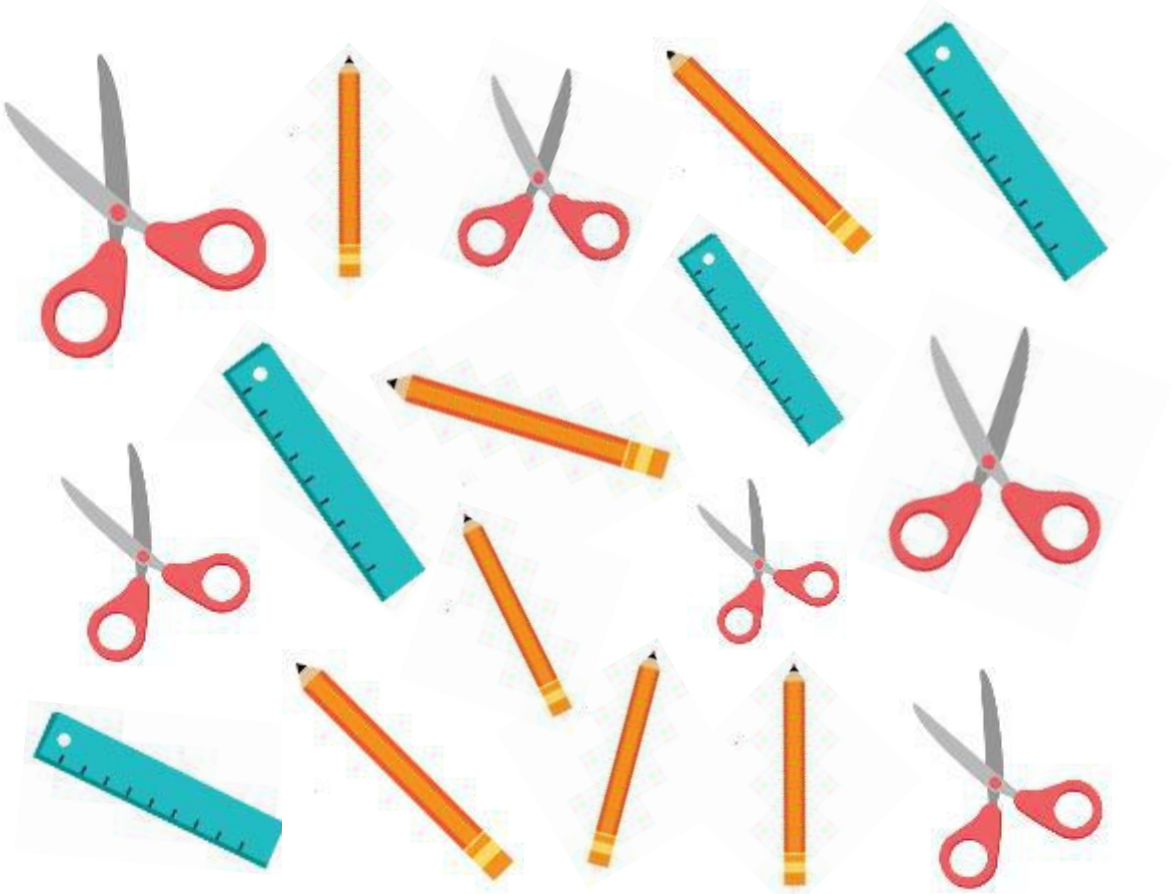

Draw tally marks and write the totals.

School material	Tally marks	Total
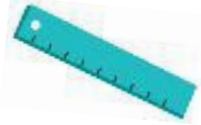		
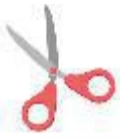		
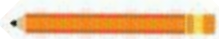		

Answers

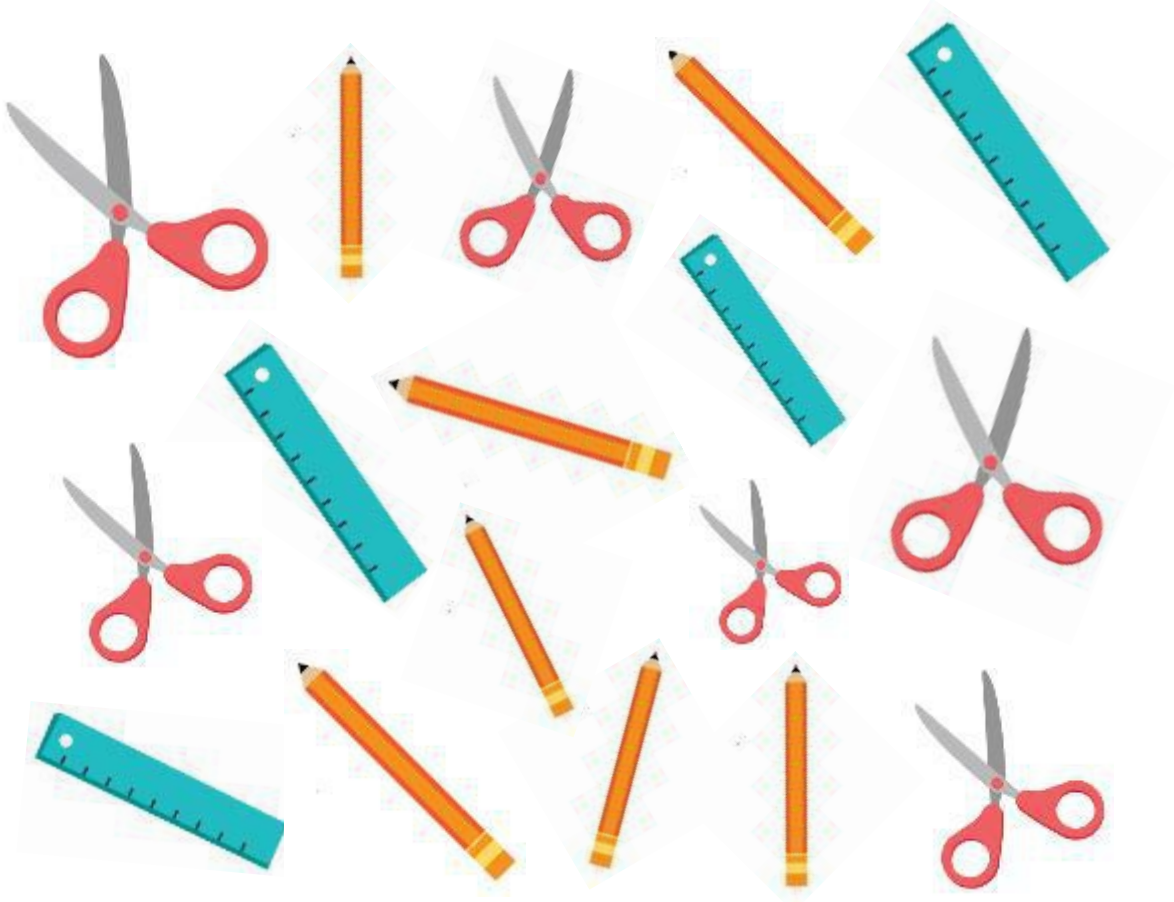

School material	Tally marks	Total
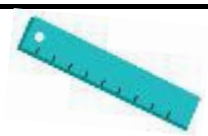	IIII	4
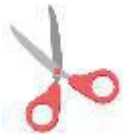	~~IIII~~ I	6
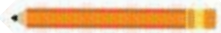	~~IIII~~ II	7

Sea creatures tally marks

Data and Graphing Worksheet

Draw tally marks and write the totals.

Sea creature	Tally marks	Total
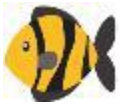		
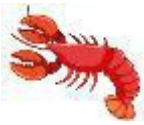		
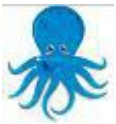		

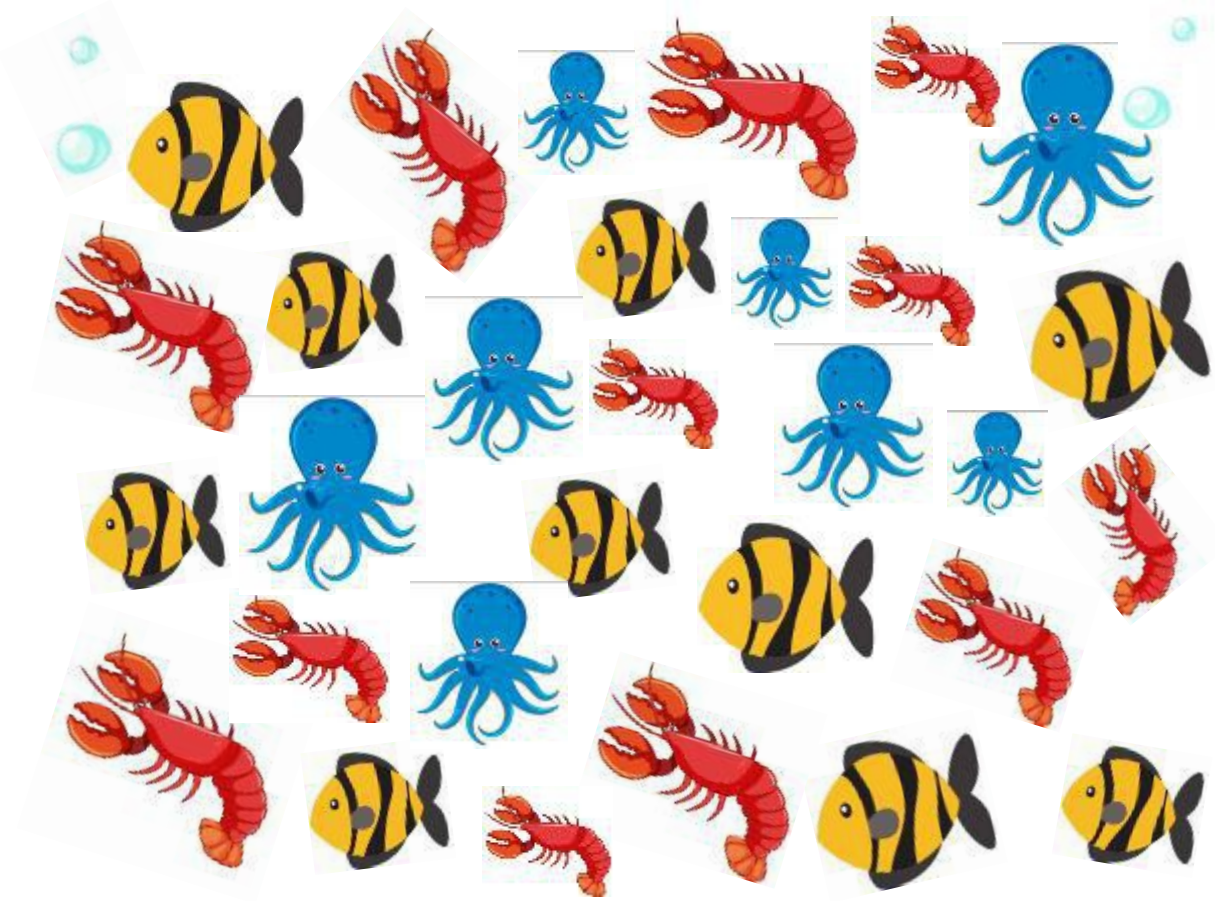

Answers

Sea creature	Tally marks	Total
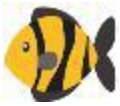	𝍸 𝍸	10
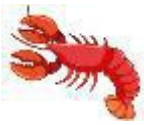	𝍸 𝍸 ||	12
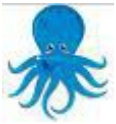	𝍸 |||	8

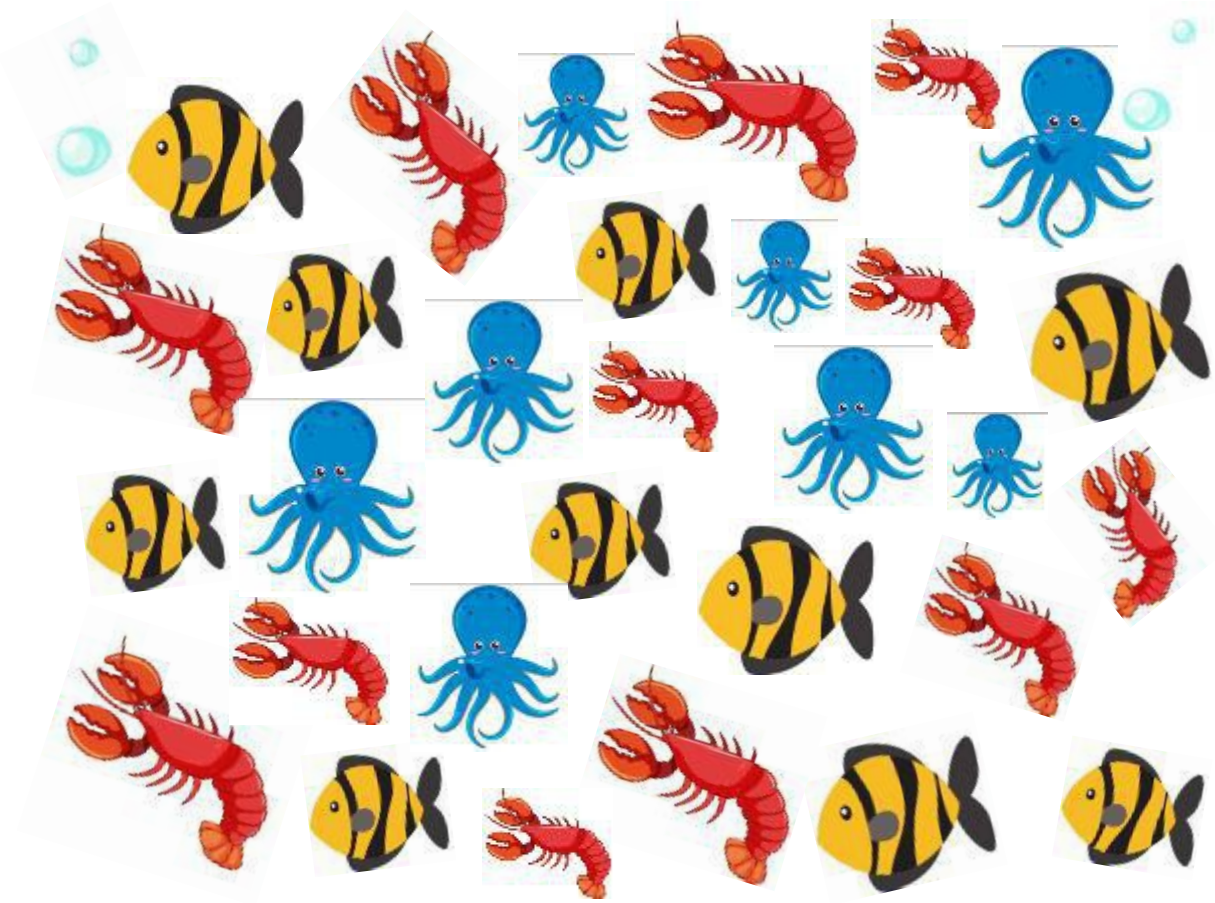

SARASWATI
ENGLISH HIGH SCHOOL & JR. COLLEGE

Party decorations tally sheet

Data and Graphing Worksheet

Jessica has made a tally sheet for her party.
Write the totals and answer the questions.

Decoration	Tally marks	Total
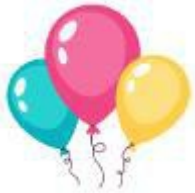 Balloons	𝍸 𝍸	
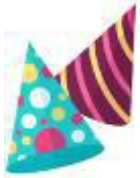 Party hats	𝍸 𝍸 |||	
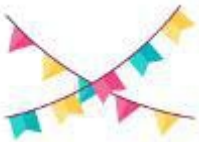 Banners	𝍸 ||	

1. How many balloons are there?

2. How many party hats are there?

1. What item does Jessica have the fewest of?

2. What item does Jessica have the most of?

Answers

Decoration	Tally marks	Total
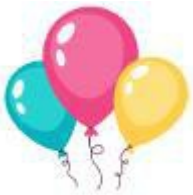 Balloons	𝍸 𝍸	10
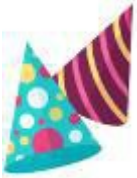 Party hats	𝍸 𝍸 |||	13
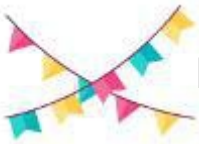 Banners	𝍸 ||	7

1. How many balloons are there? **10**

2. How many party hats are there? **13**

1. What item does Jessica have the fewest of? **Banners**

2. What item does Jessica have the most of? **Party hats**

SARASWATI
ENGLISH HIGH SCHOOL & JR. COLLEGE

Counting sports balls tally sheet

Data and Graphing Worksheet

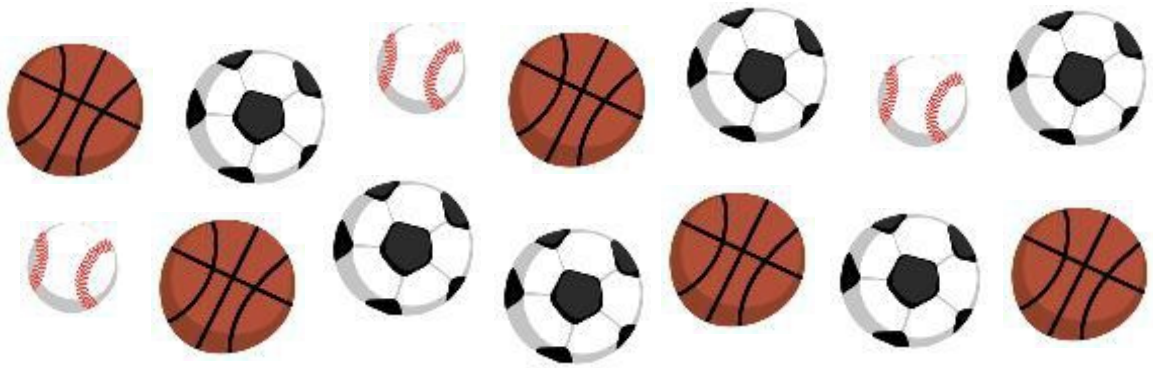

Count the sports balls and draw the tally marks. Then, write the total number of each in the chart.

Sports balls	Tally marks	Total
Basketball		
Soccer ball		
Baseball		

1. **How many basketballs are there?**

2. **Which sports ball is the greatest in number?**

3. **Which sports ball is the fewest in number?**

Answers

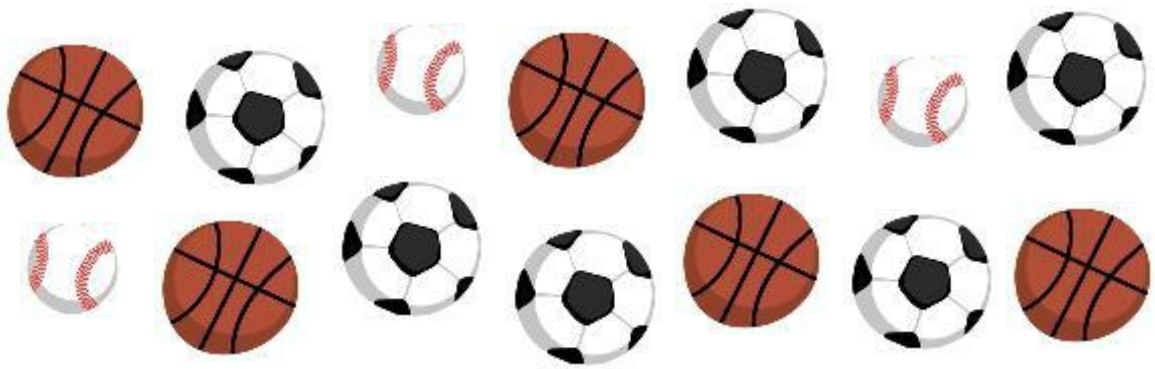

Sports balls	Tally marks	Total
Basketball	~~IIII~~	5
Soccer ball	~~IIII~~ I	6
Baseball	III	3

1. How many basketballs are there? **5**

2. Which sports ball is the greatest in number? **Soccer ball**

3. Which sports ball is the fewest in number? **Baseball**

Number of books pictograph

Data and Graphing Worksheet

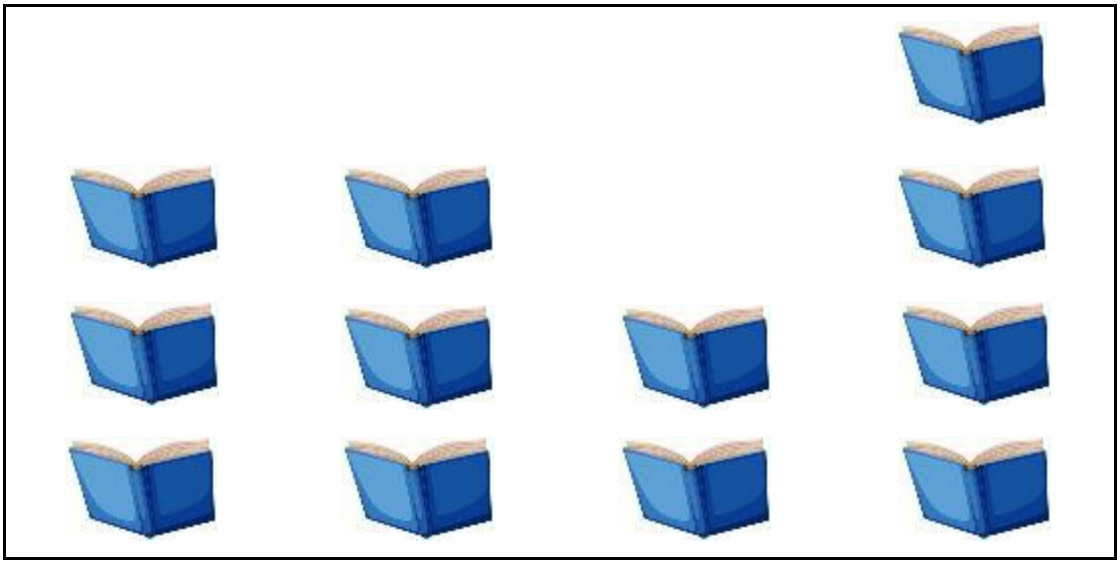

Count the books that Marco completed reading in four weeks.
Write the number of books inside the box.

Numbers of books

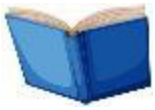 **= 1 book**

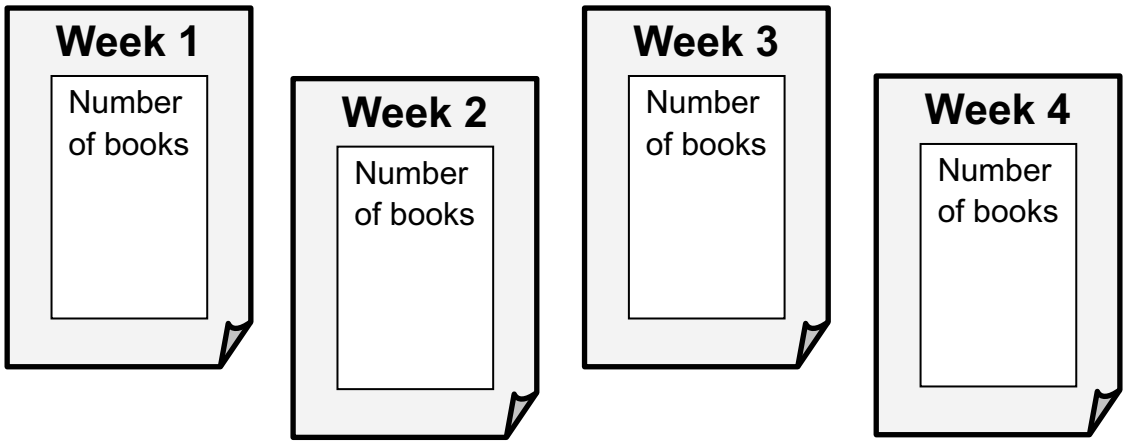

How many books did Marco read in each week?

Answers

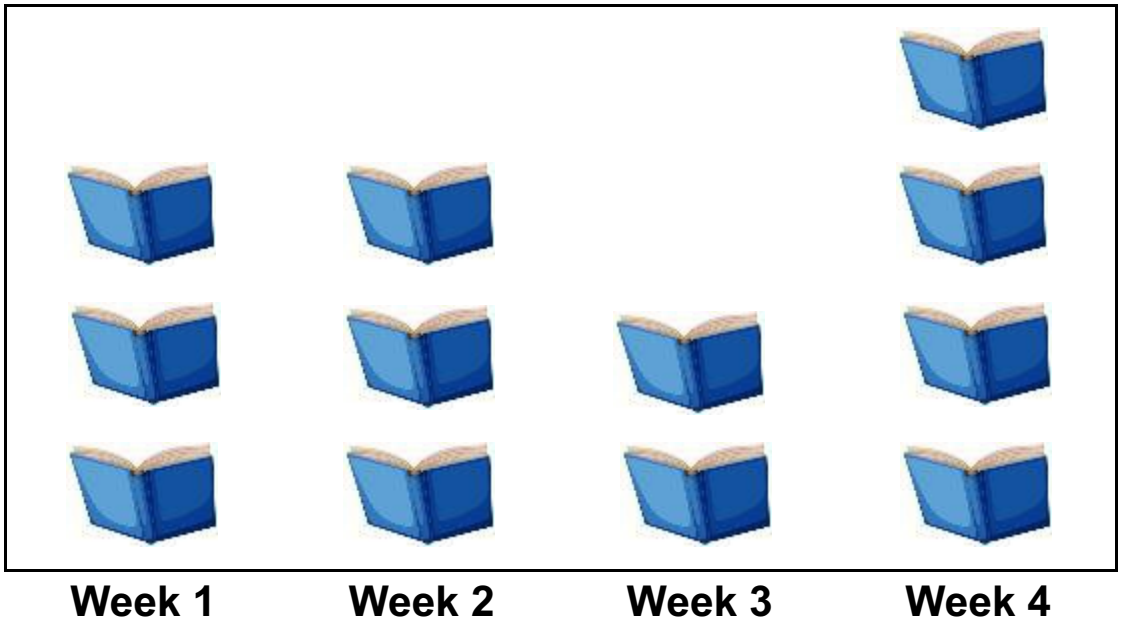

Numbers of books

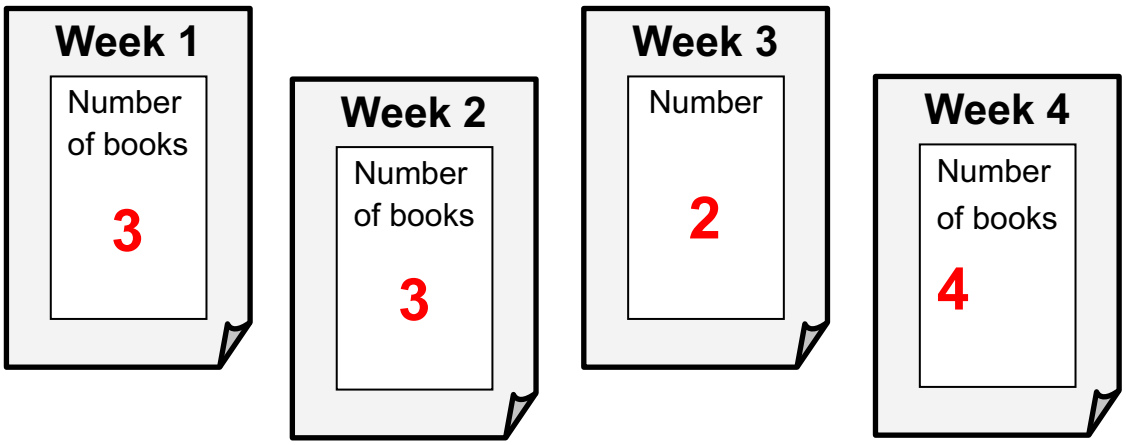

How many books did Marco read in each week?

Greeting cards pictograph

Data and Graphing Worksheet

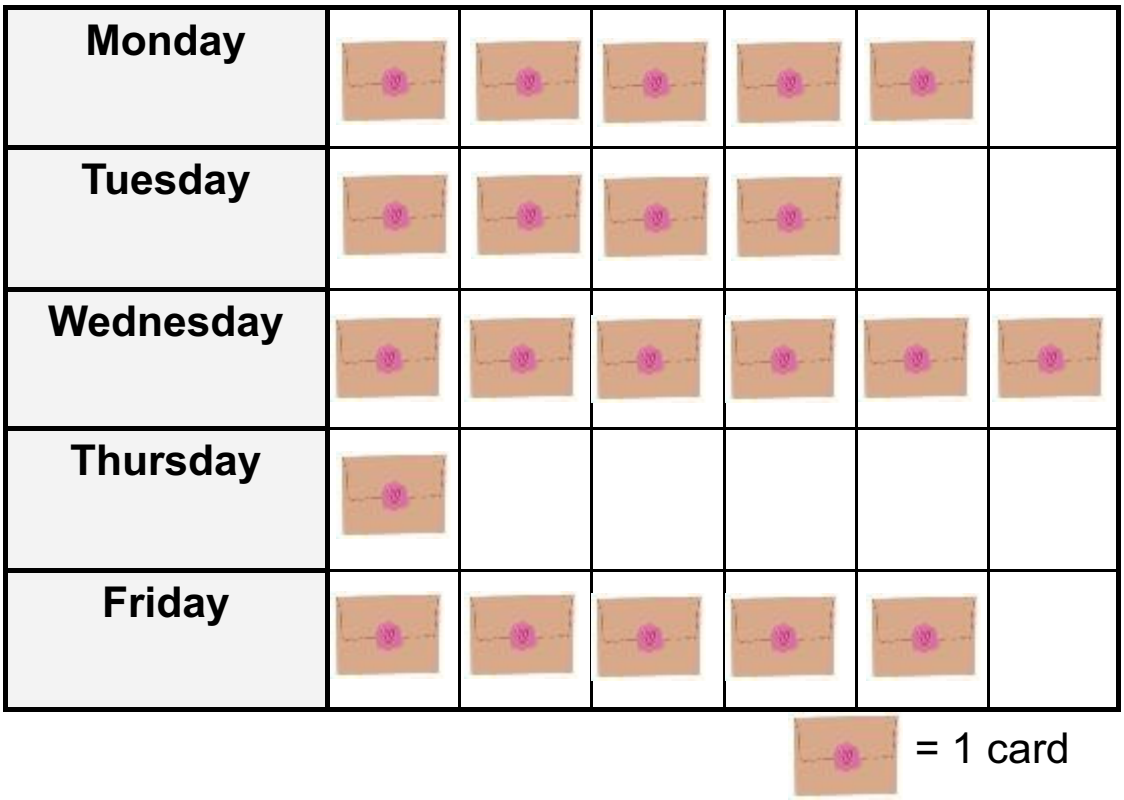

Anna made greeting cards for her friends from Monday to Friday.
Write the number of cards each day inside the box.

Number of greeting cards made by Anna

How many greeting cards did Anna make each day?

Monday	
Tuesday	
Wednesday	
Thursday	
Friday	

Answers

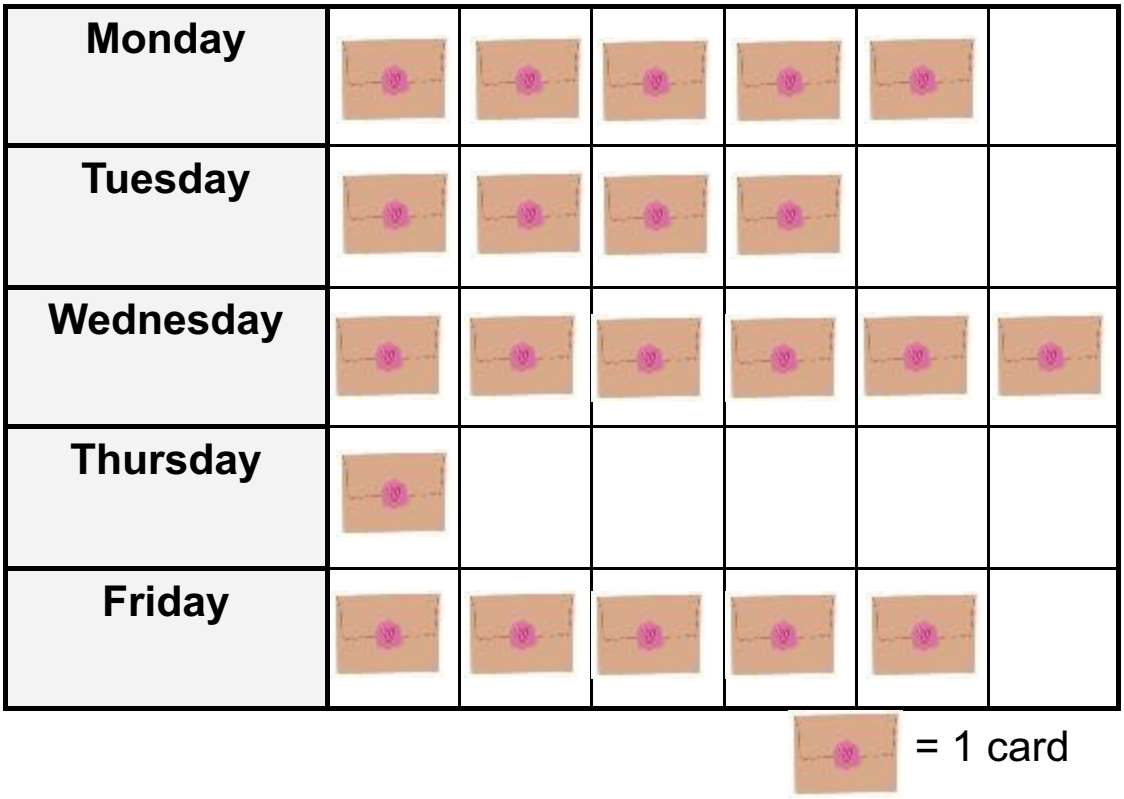

Number of greeting cards made by Anna

How many greeting cards did Anna make each day?

Monday	5
Tuesday	4
Wednesday	6
Thursday	1
Friday	5

Cookies giveaway pictograph

Data and Graphing Worksheet

Marie baked cookies for her friends.

Read the chart and answer the questions.

Number of cookies received by her friends

Margie	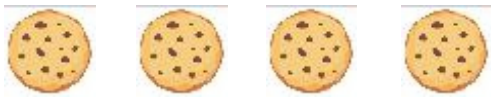
Riana	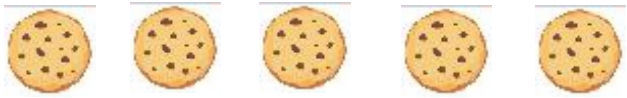
Joan	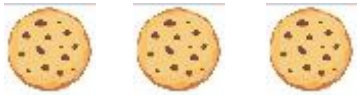
Lucho	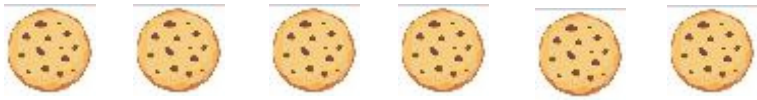

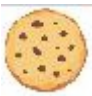 = 1 cookie

1. How many cookies did Margie receive? ☐

1. Who received 5 cookies? ☐

2. Who received the most cookies? ☐

3. Who received the fewest cookies? ☐

Answers

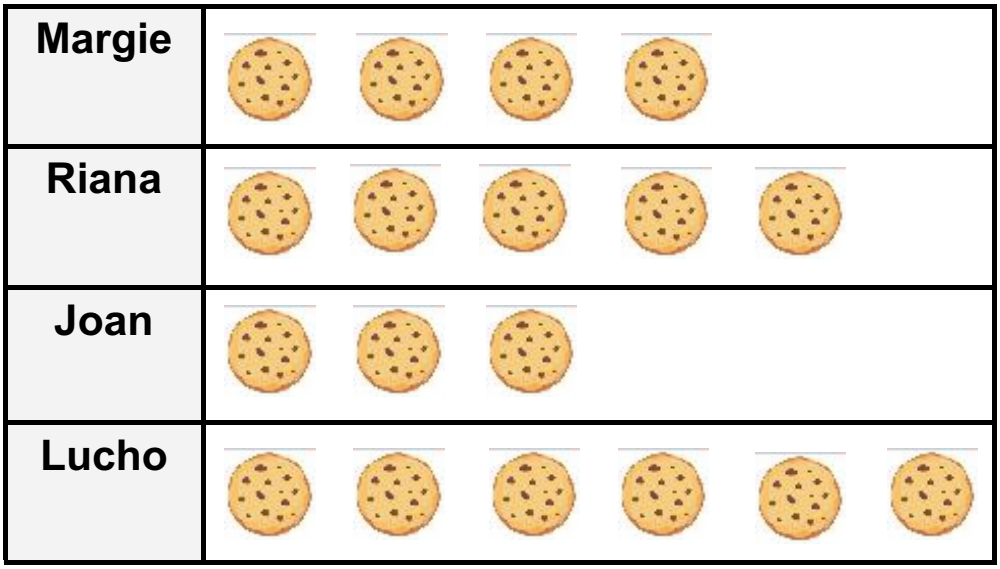

Number of cookies received by her friends

= 1 cookie

1. How many cookies did Margie receive? **4**

1. Who received 5 cookies? **Rianna**

2. Who received the most cookies? **Lucho**

3. Who received the fewest cookies? **Joan**

SARASWATI
ENGLISH HIGH SCHOOL & JR. COLLEGE

Favorite toy pictograph

Data and Graphing Worksheet

A group of children voted for their favorite toys.

Number of children who voted

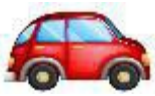 Toy car	♥	♥	♥	♥	♥
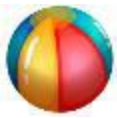 Ball	♥	♥			
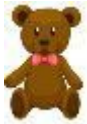 Teddy bear	♥	♥	♥		
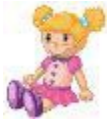 Doll	♥	♥	♥	♥	

♥ = 1 child

1. How many children voted for the doll? ☐

1. How many children voted for the teddy bear? ☐
2. What toy is liked the most by the children? ☐
3. What toy is liked the least by the children? ☐

5. How many children voted in total? ☐

Answers

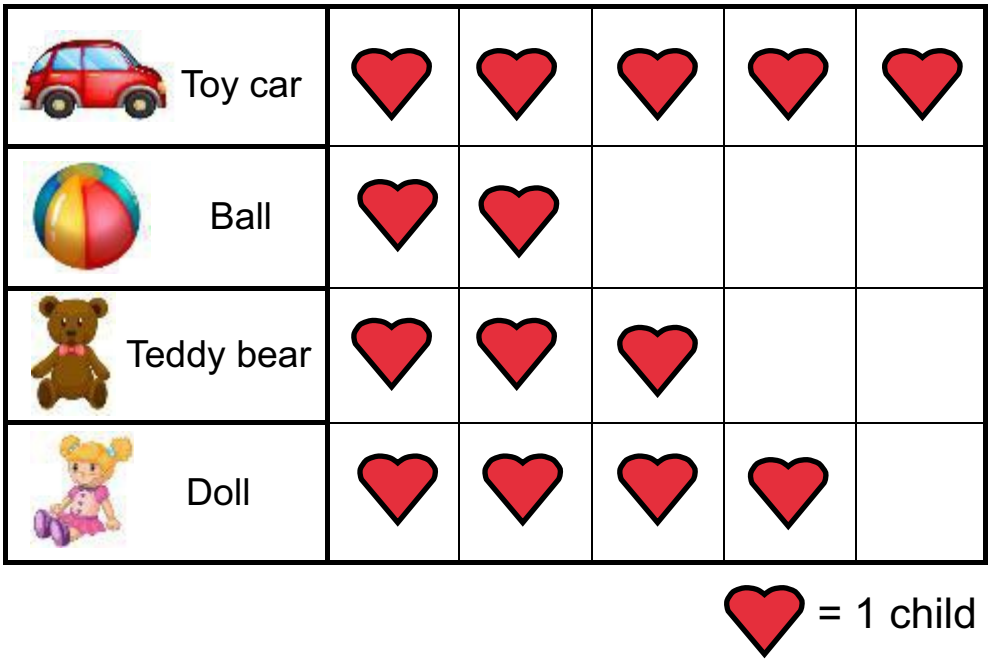

Number of children voted

1. How many children voted for the doll? **4**

2. How many children voted for the teddy bear? **3**

1. What toy is liked the most by the children? **Toy car**

2. What toy is liked the least by the children? **Ball**

5. How many children voted in total? **14**

Farm animals bar chart

Data and Graphing Worksheet

Count each farm animal.

Make a bar graph by coloring one box for each animal.

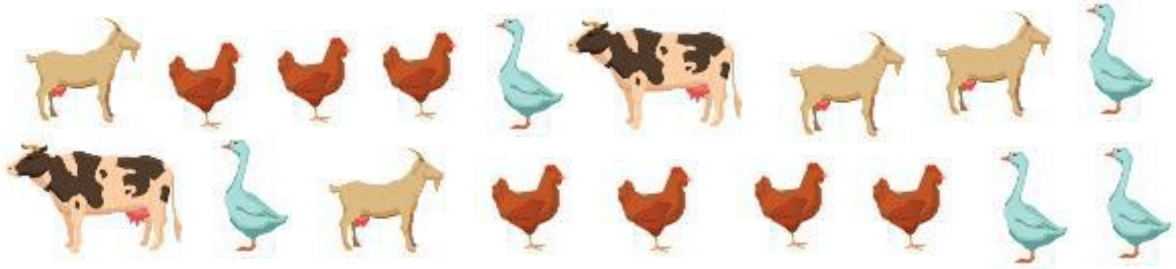

Number of farm animals

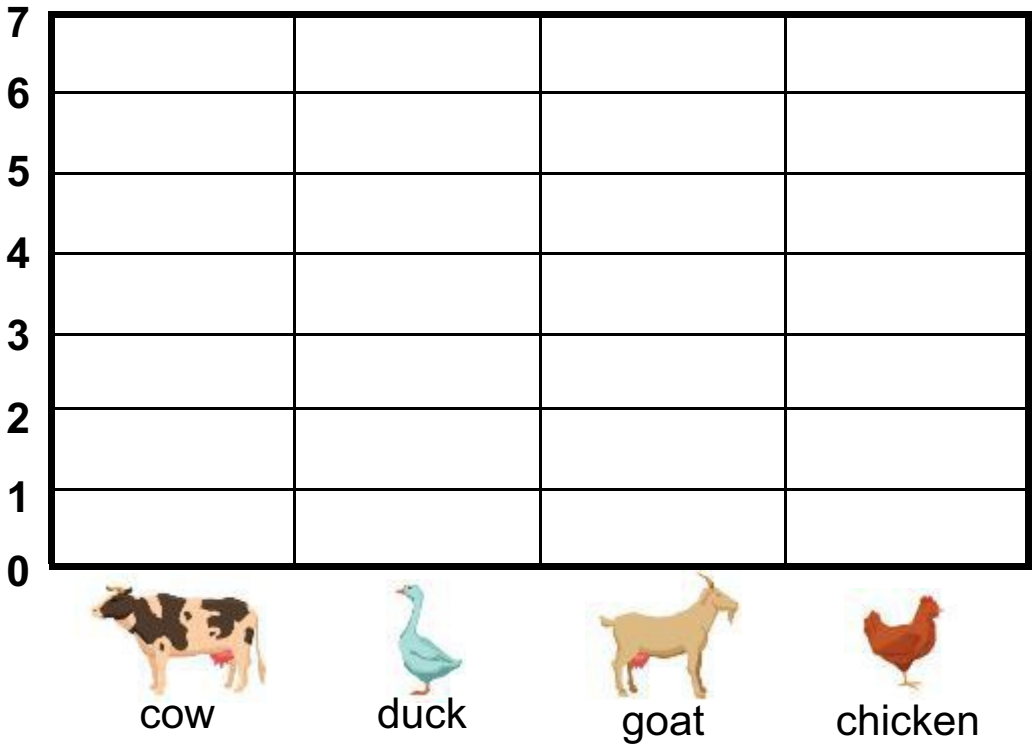

1. How many ducks are there? _____
2. Which farm animal has the greatest in number? _____
3. Which farm animal has the least in number? _____

Answers

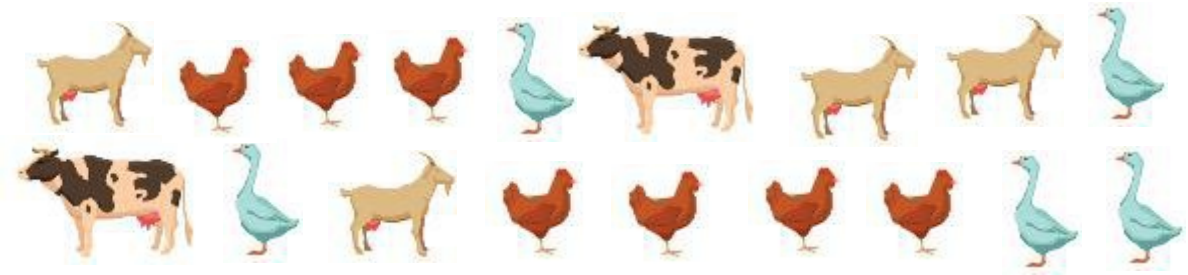

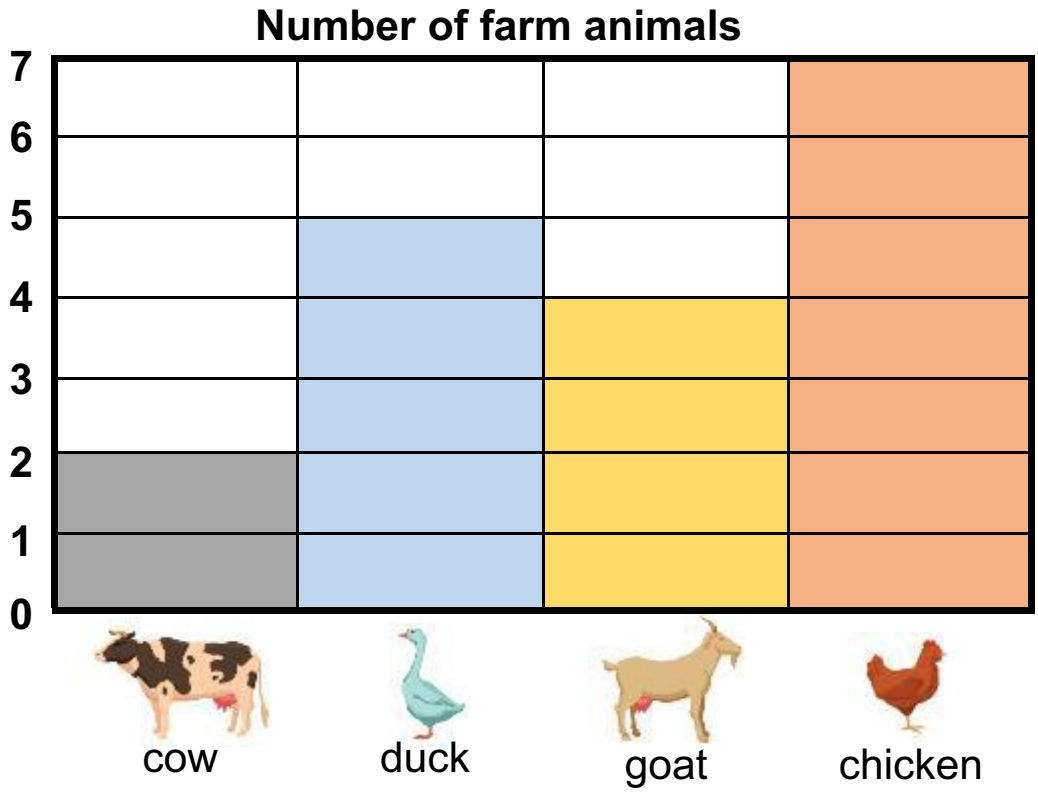

1. How many ducks are there? 5
2. Which farm animal has the greatest in number? chicken
3. Which farm animal has the least in number? cow

Drinks store bar chart

Data and Graphing Worksheet

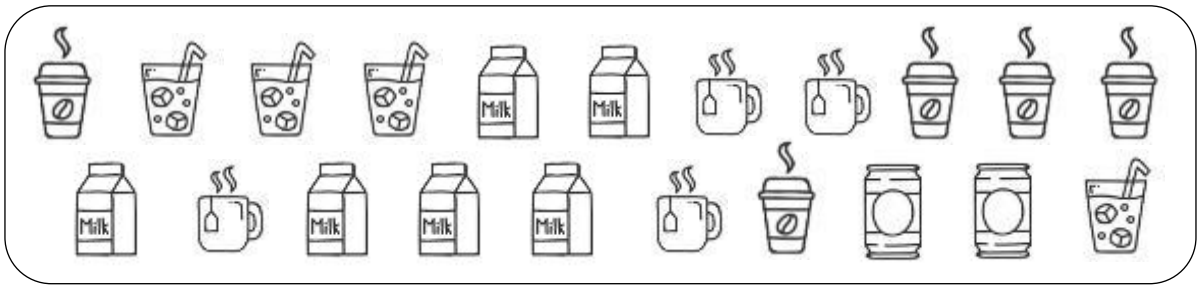

Color and count each type of drink.

Make a bar graph by coloring one box for each drink.

Number of drinks

6					
5					
4					
3					
2					
1					
0					

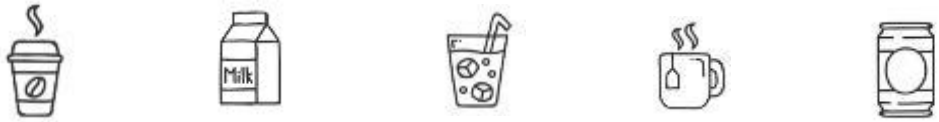

coffee milk juice tea soda

1. How many cups of coffee are available? _____
2. Which drink has the least in number? _____
3. Which drink has the greatest in number? _____
4. Which drink has the same number as the

juice? _____

Answers

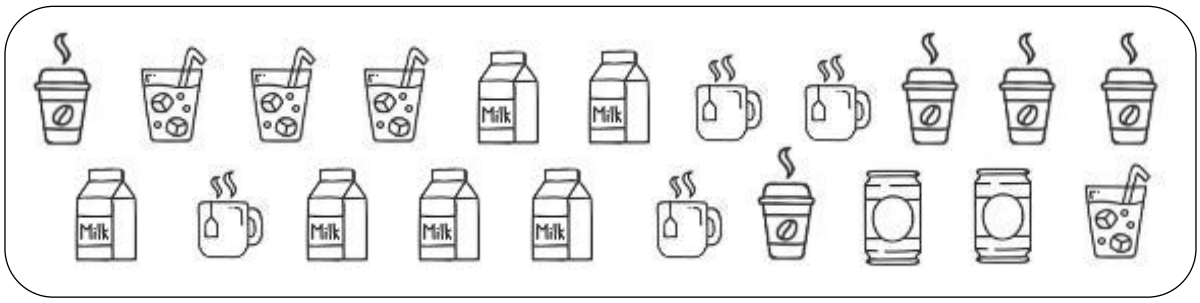

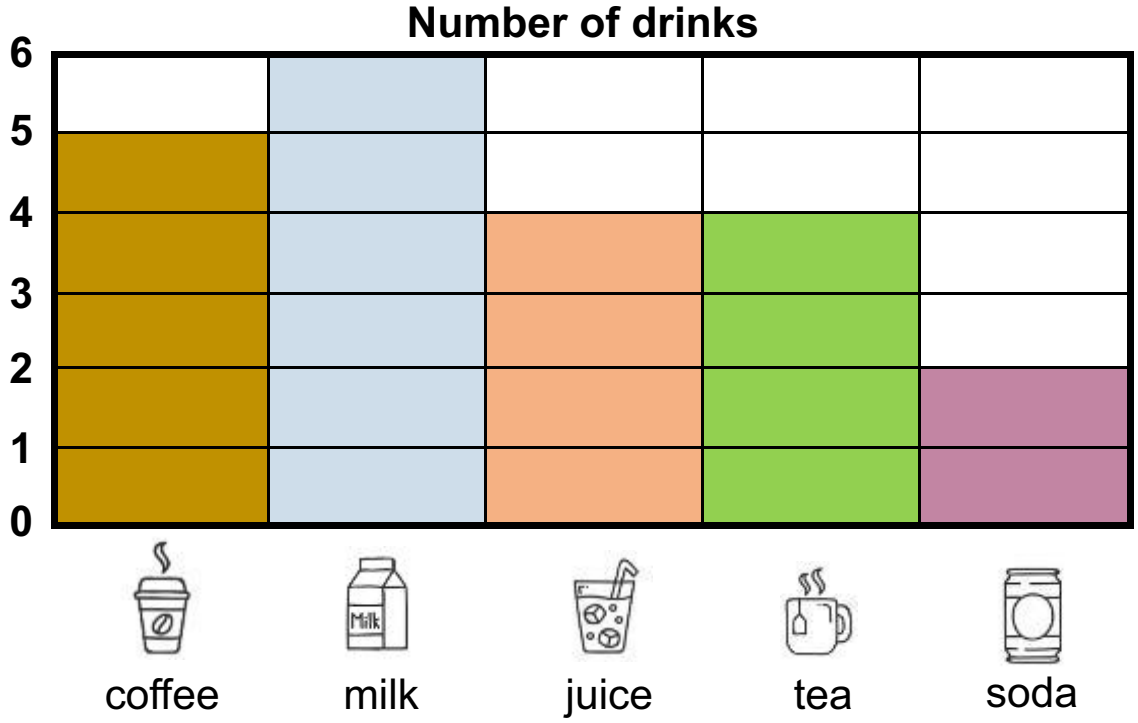

1. How many cups of coffee are available? 5
2. Which drink has the least in number? soda

1. Which drink has the greatest in number? milk
2. Which drink has the same number as the juice? tea

Counting snacks bar chart

Data and Graphing Worksheet

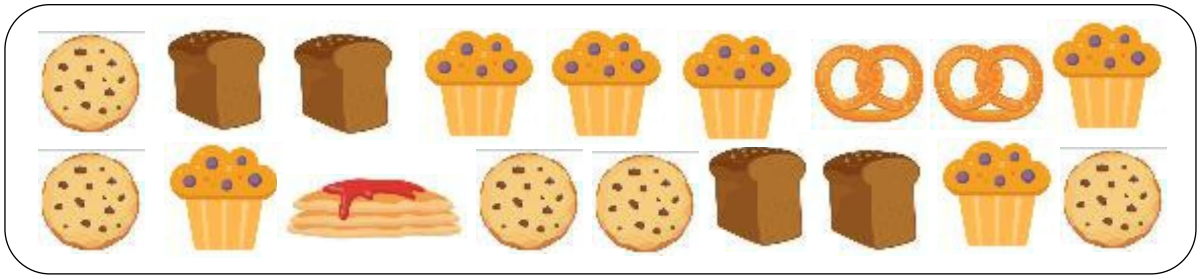

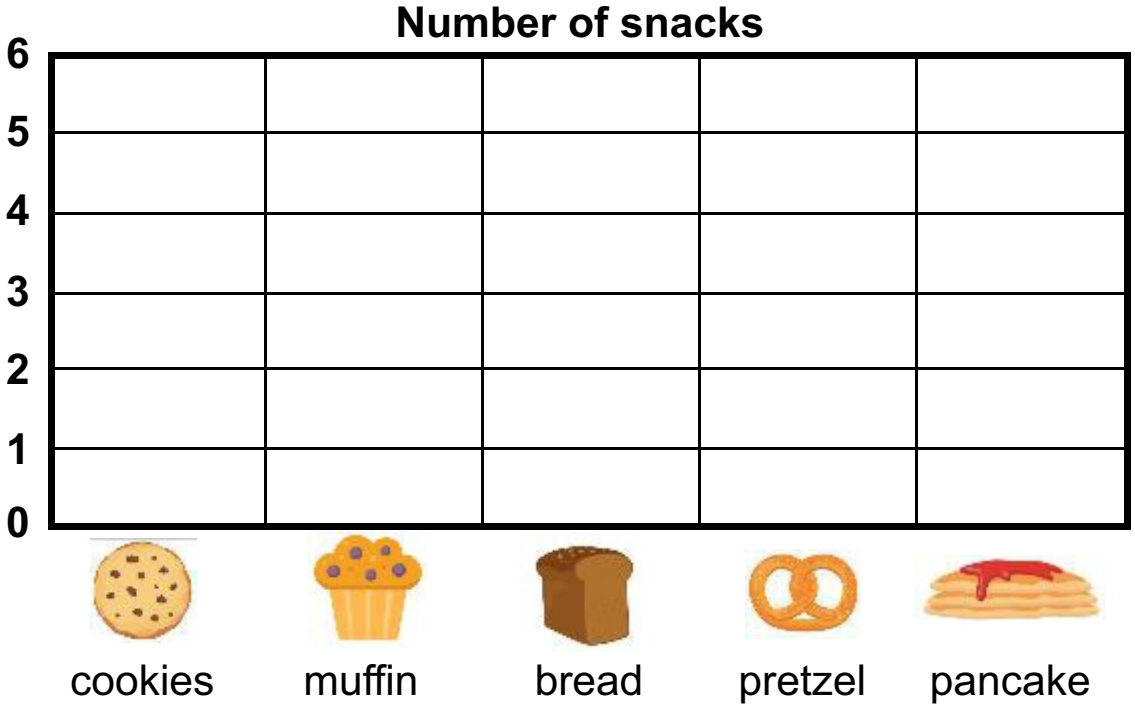

Count each snack.

Make a bar graph by coloring one box for each snack.

1. How many pretzels are there? _____
2. How many bread loaves are there? _____
3. How many cookies are there? _____
4. Which snack has the least in number? _____
5. Which snack has the greatest in number?

_____

Answers

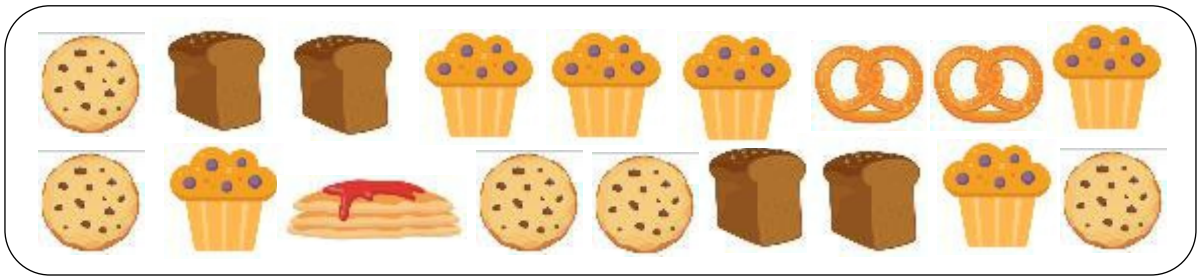

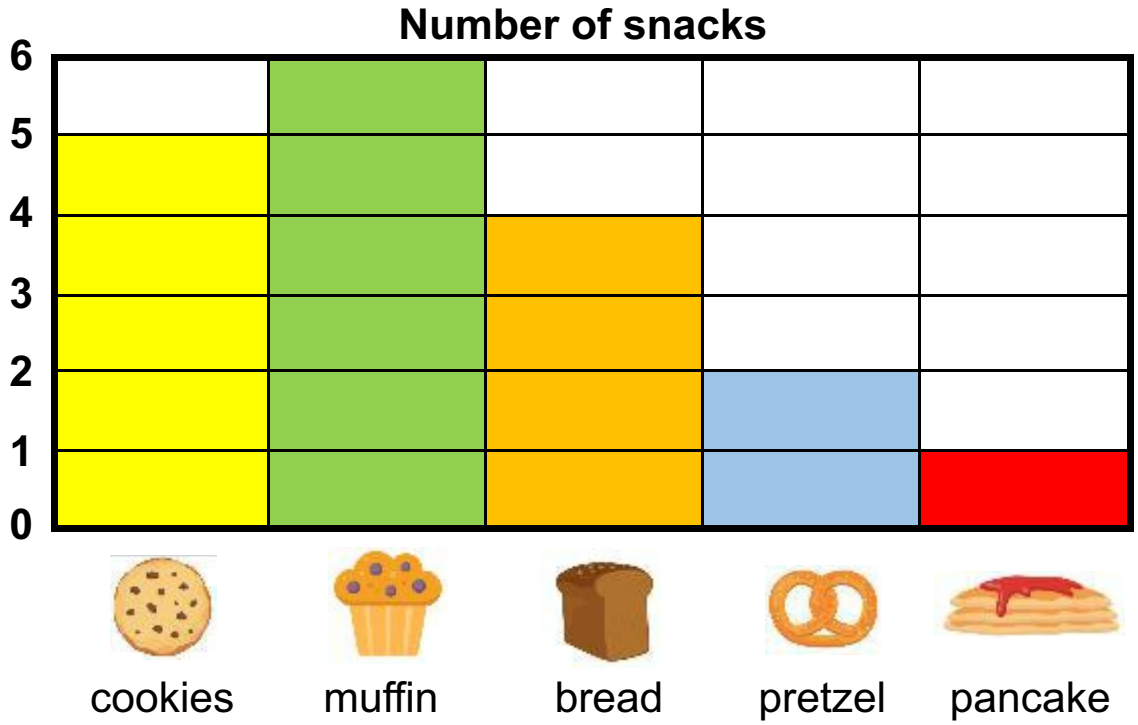

1. How many pretzels are there? _____2 _
2. How many bread loaves are there? _____4

3. How many cookies are there? _____ 5

1. Which snack has the least in number? ____pancake
2. Which snack has the greatest in number? _____muffin_____

Favorite season bar chart

Data and Graphing Worksheet

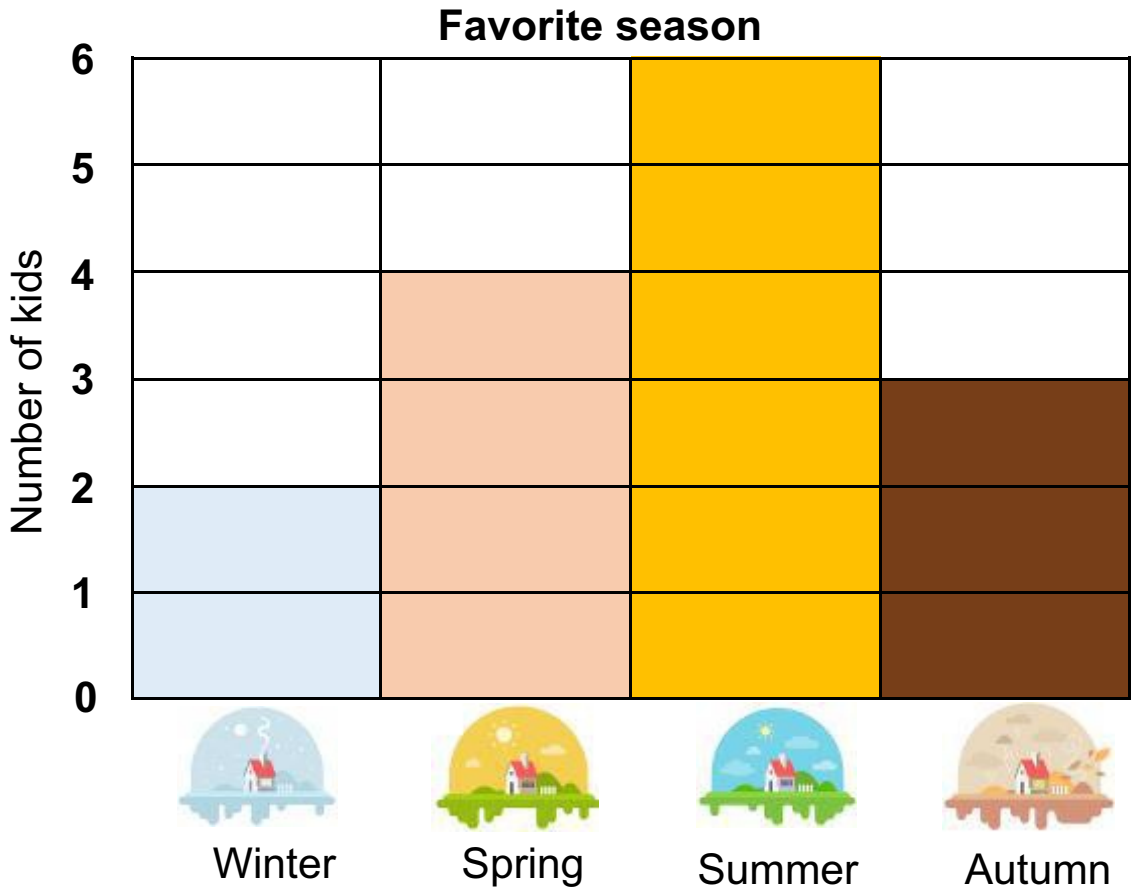

A group of kids voted for their favorite season.

Use the bar chart to answer the questions.

1. How many votes did the following seasons get?

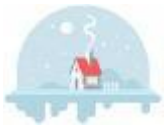
Winter _____

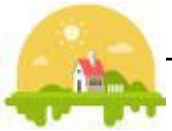
Spring _____

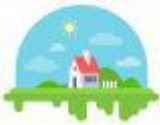
Summer _____

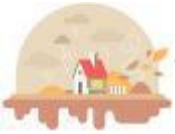
Autumn _____

1. Which season got the most votes? _____
2. Which season got the fewest votes? _____

Answers

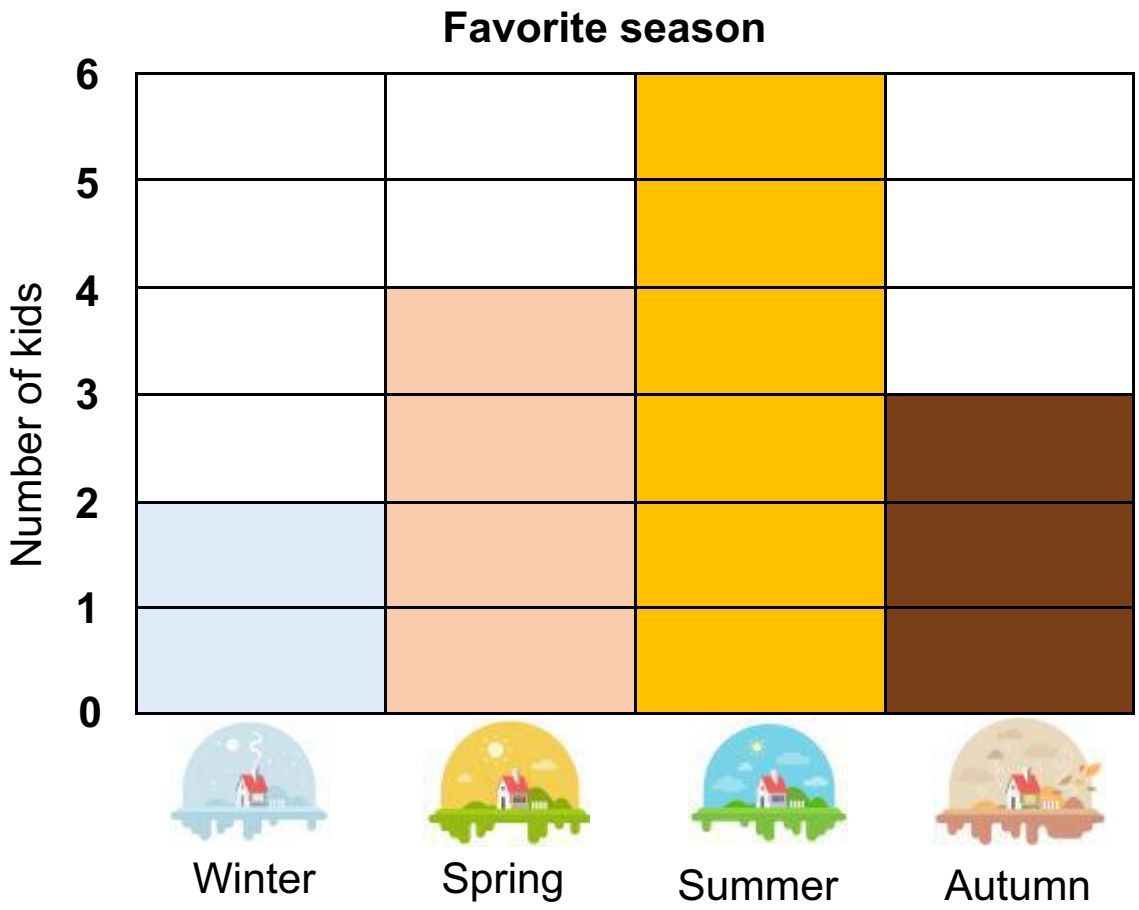

1. How many votes did the following seasons get?

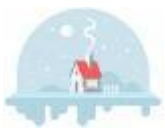
2

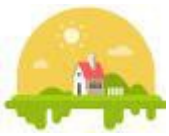
4

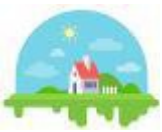
6

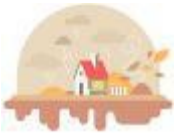
3

Winter Spring Summer Autumn

2. Which season got the most votes? summer
3. Which season got the fewest votes? winter

Egg hunt bar chart

Data and Graphing Worksheet

Five friends collected eggs during the egg hunt.

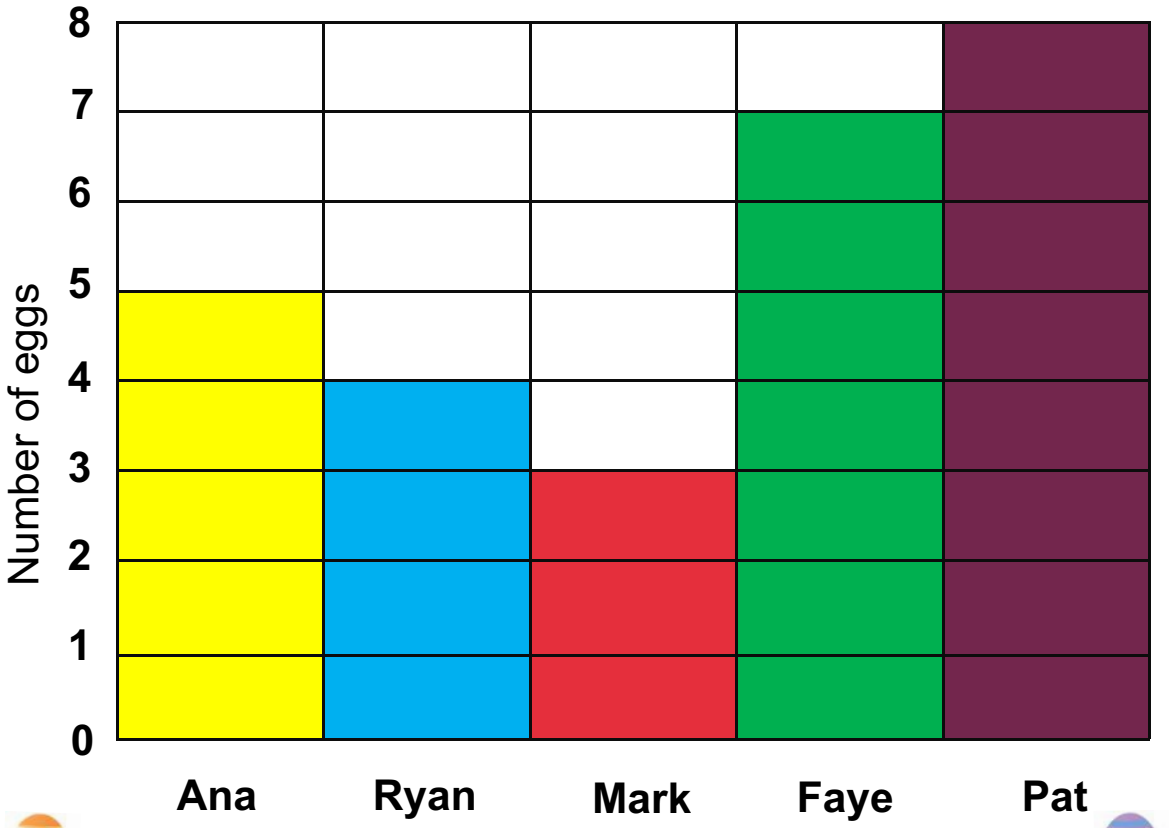

Use the bar chart to answer the questions.

Egg hunting activity

1. How many eggs did Ryan collect? _____
2. How many eggs did Ana collect? _____
3. How many eggs did Faye collect? _____
4. Who collected the most eggs? _____
5. Who collected the fewest eggs? _____

Answers

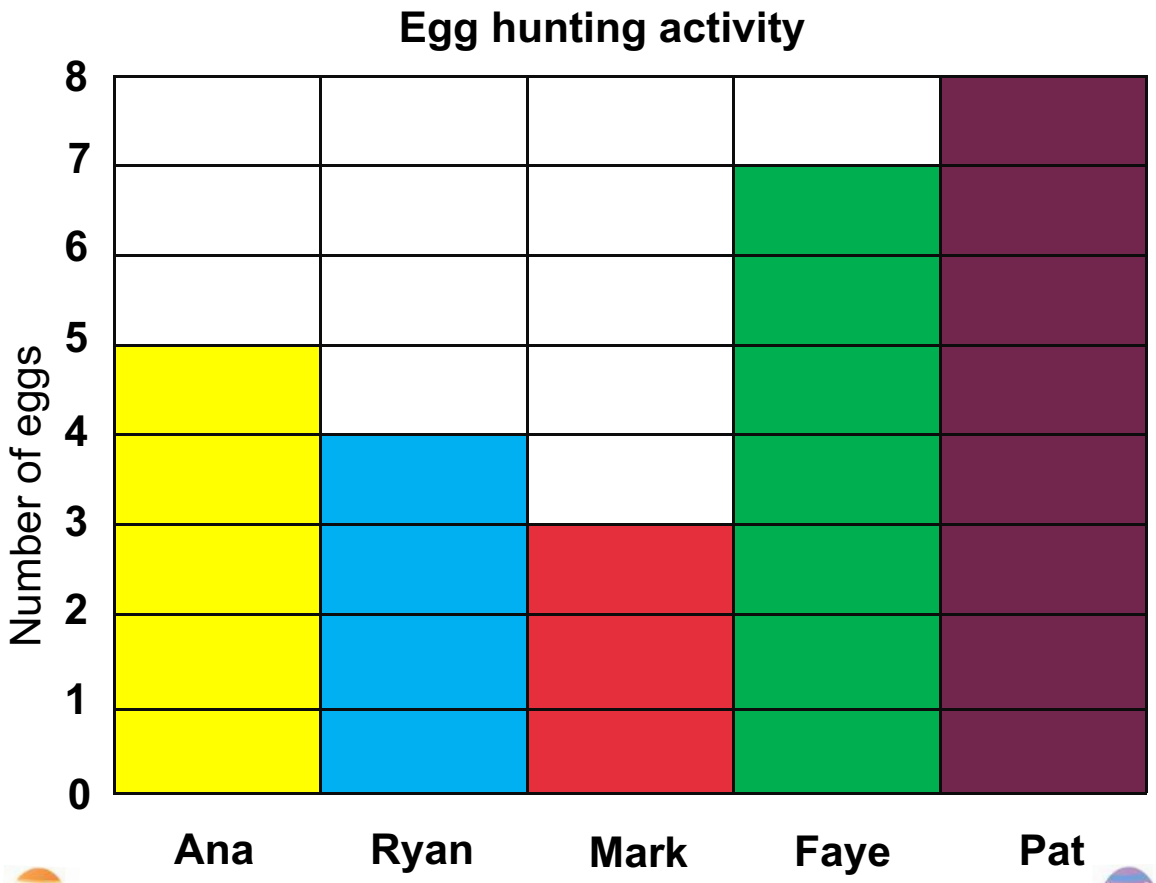

1. How many eggs did Ryan collect? 4
2. How many eggs did Ana collect? 5
3. How many eggs did Faye collect? 7
4. Who collected the most eggs? Pat
5. Who collected the fewest eggs? Mark

Counting insects bar chart

Data and Graphing Worksheet

Rose walked around the garden and saw different insects.

Use the bar chart to answer the questions.

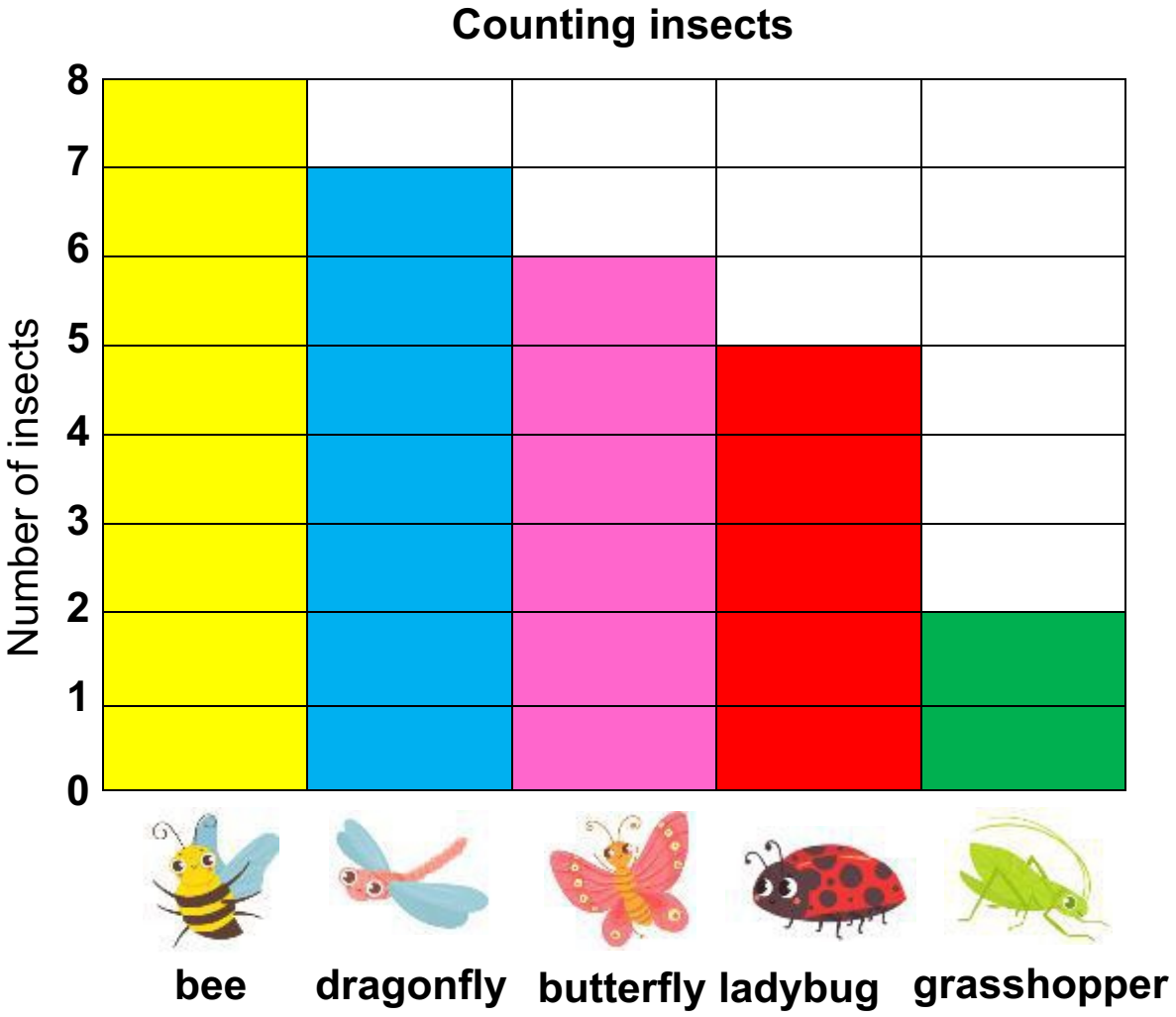

1. How many butterflies did Rose see? _____
2. How many dragonflies did Rose see? _____
3. How many ladybugs did Rose see? _____
4. Were there more ladybugs or grasshoppers?
   _____
5. Which insect did she see the most? _____

Answers

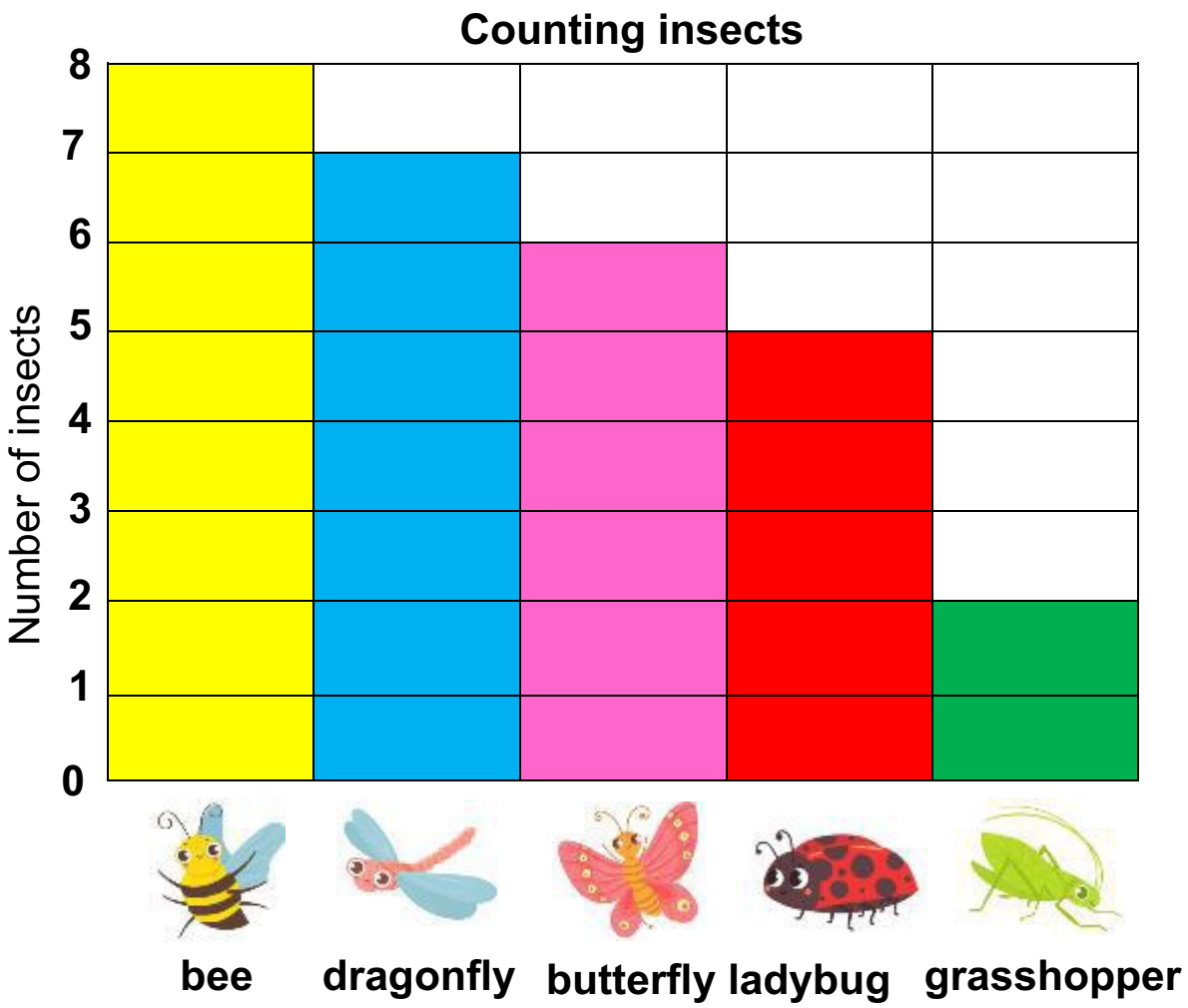

1. How many butterflies did Rose see? 6
2. How many dragonflies did Rose see? 7
3. How many ladybugs did Rose see? 5
4. Were there more ladybugs or grasshoppers? ladybugs
5. Which insect did she see the most? bees

Favorite flower bar graph

Data and Graphing Worksheet

A group of kids voted for their favorite flowers.

Create a bar graph and answer the questions.

Type of flower	Number of votes
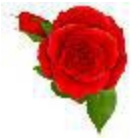 Rose	4
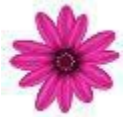 Daisy	2
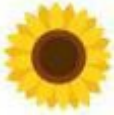 Sunflower	6

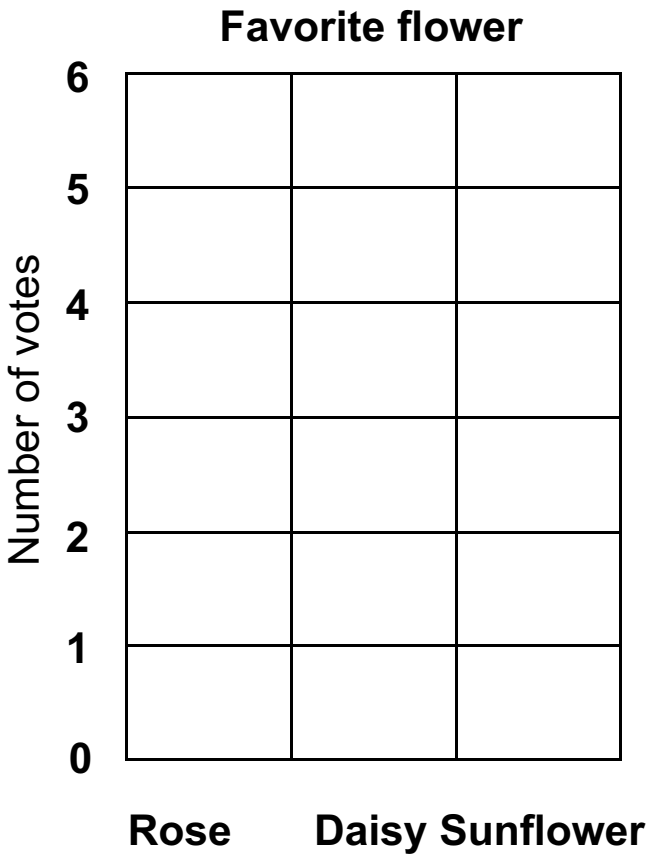

1. Which flower got the most votes? _____

2. Which flower got the fewest votes? _____

3. How many more votes did the rose have than the daisy? _____

4. How many votes were there in all? _____

Answers

Type of flower	Number of votes
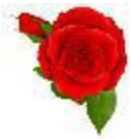 Rose	4
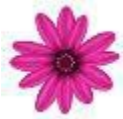 Daisy	2
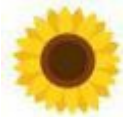 Sunflower	6

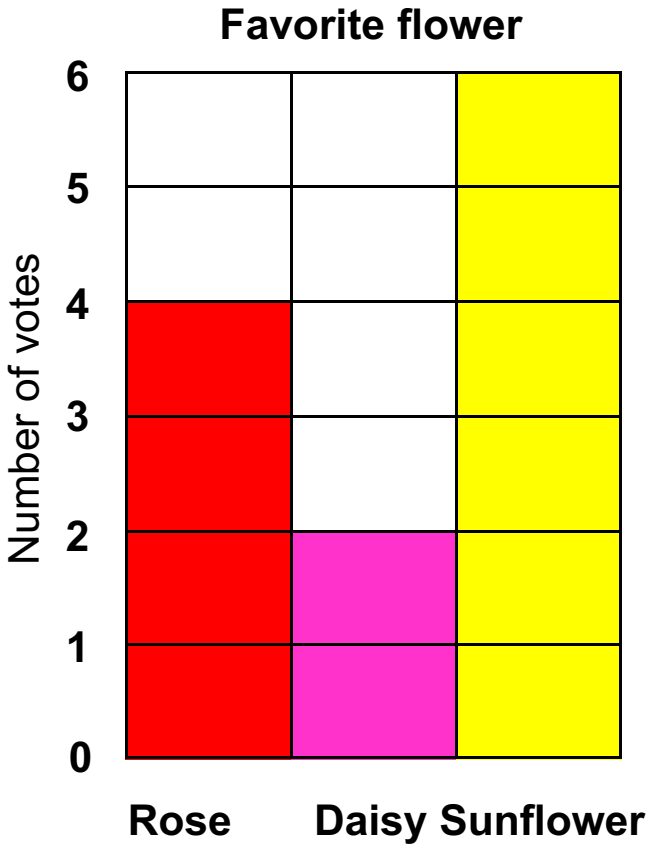

Which flower got the most votes? sunflower

Which flower got the fewest votes? daisy

How many more votes did the rose have than the daisy? 2

How many votes were there in all? 12

SARASWATI
ENGLISH HIGH SCHOOL & JR. COLLEGE

Donuts sales bar graph

Data and Graphing Worksheet

Ram recorded the number of donut boxes sold for the week.

Create a bar graph and answer the questions.

Day	Number of boxes sold
Monday	5
Tuesday	6
Wednesday	3
Thursday	2
Friday	3

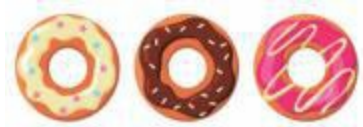

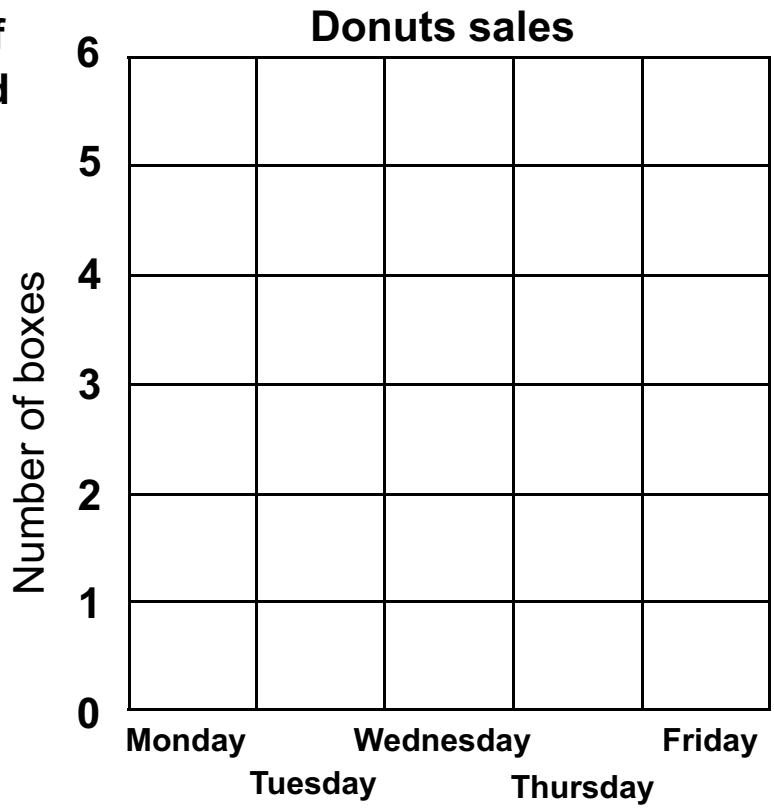

1. Which day did Ram sell the most donut boxes? _____

2. Which day did Ram sell the fewest donut boxes? _____

1. Did he sell more donut boxes on Monday or Wednesday? _____
2. Which days did Ram sell the same number of donut boxes? _____

Answers

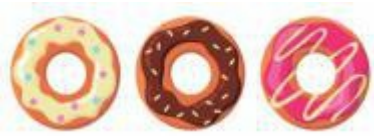

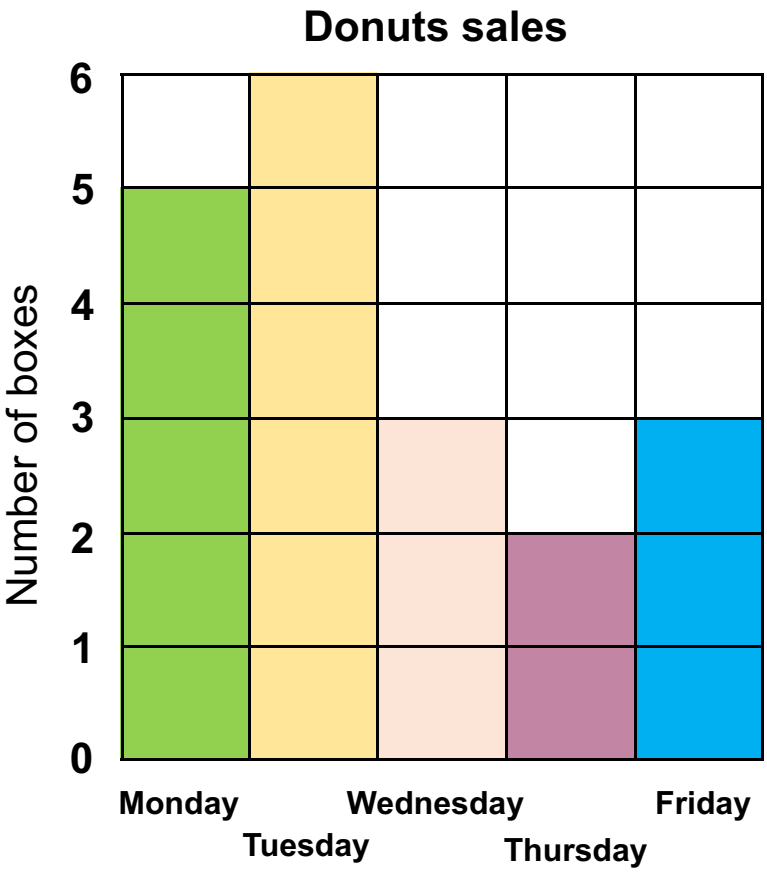

Day	Number of boxes sold
Monday	5
Tuesday	6
Wednesday	3
Thursday	2
Friday	3

Which day did Ram sell the most donut boxes? Tuesday

Which day did Ram sell the fewest boxes? Thursday

Did he sell more donut boxes on Monday or Wednesday? Monday

Which days did Ram sell the same number of donut boxes? Wednesday and Friday

Donation boxes bar graph

Data and Graphing Worksheet

Sam, Lily, Tom and Mae collected boxes for the donation drive.

Create a bar graph and answer the questions.

Name	Number of boxes
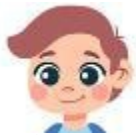 Sam	5
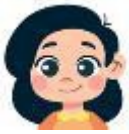 Lily	4
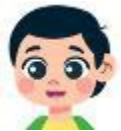 Tom	8
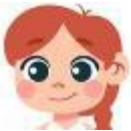 Mae	6

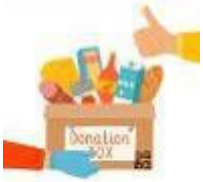

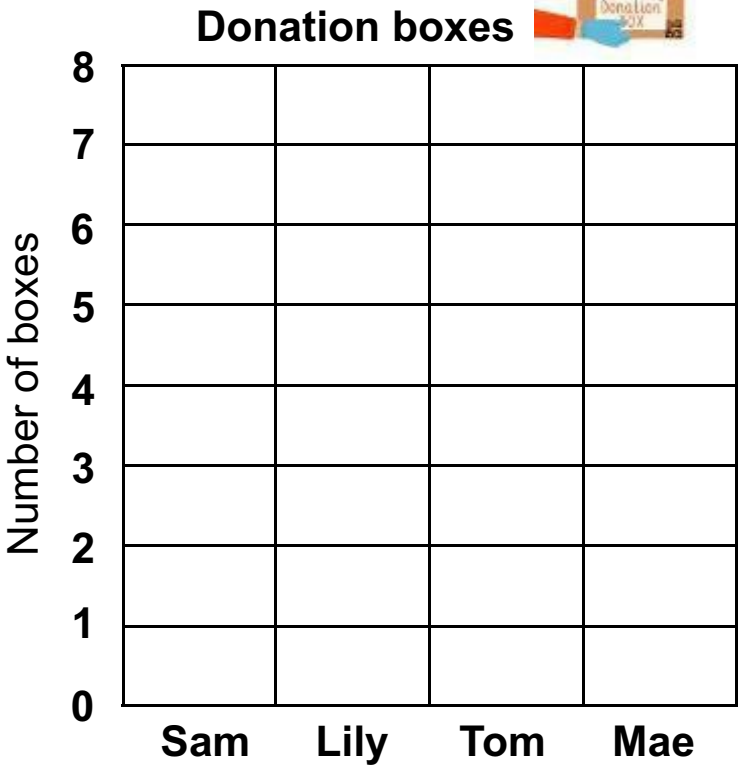

1. Who collected the fewest boxes? _____

2. Who collected the most boxes? _____

3. How many more boxes did Mae collect than Sam? _____

4. How many more boxes did Tom collect than Lily? _____

5. Who collected more boxes, Mae or Lily? _____

Answers

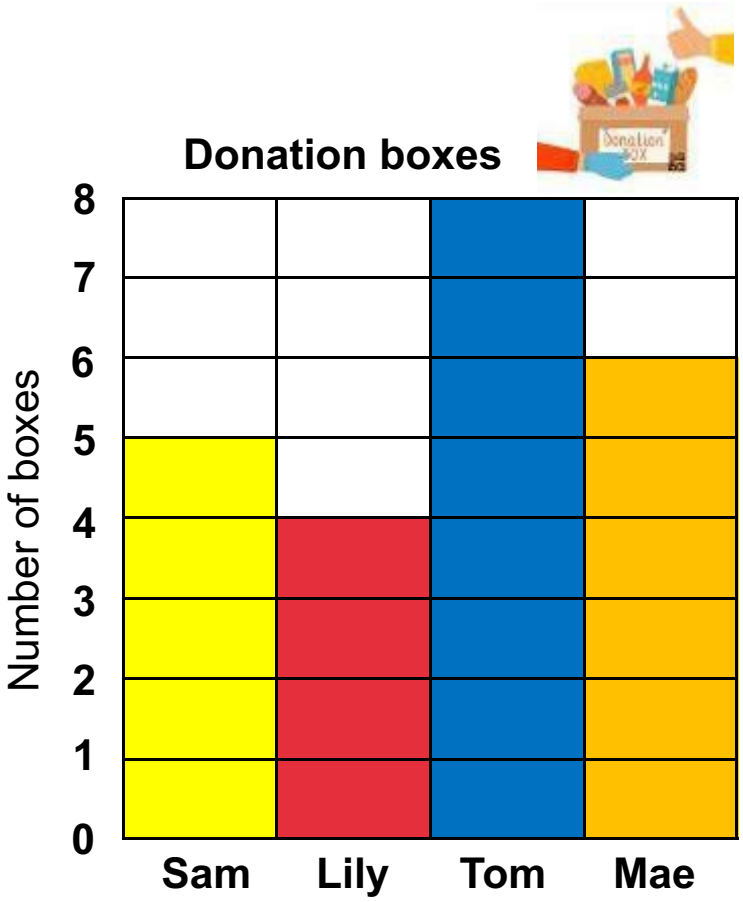

Name	Number of boxes
Sam	5
Lily	4
Tom	8
Mae	6

Who collected the fewest boxes? Lily

Who collected the most boxes? Tom

How many more boxes did Mae collect than Sam? 1

How many more boxes did Tom collect than Lily? 4

Who collected more boxes, Mae or Lily? Mae

Collecting data: favorite fruit

Data and Graphing Worksheet

Ask your classmates to vote on their favorite fruit.
Record the data you collect and make a bar graph.

Fruit	Tally marks	Total votes
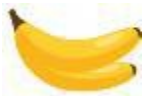 banana		
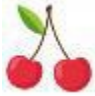 cherry		
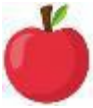 apple		
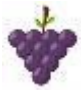 grapes		

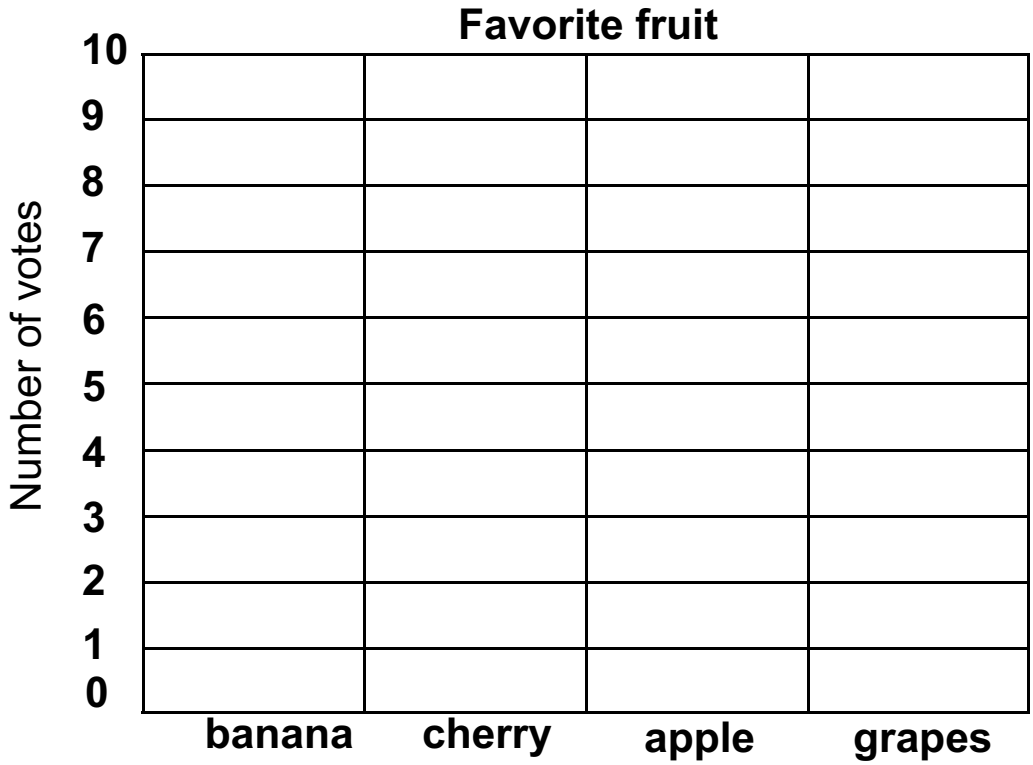

Collecting data: favorite activity

Data and Graphing Worksheet

Ask your friends which activity they like best.
Record the data you collect on make a bar graph.

Activity	Tally marks	Total votes
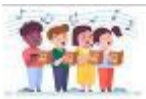 singing		
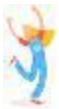 dancing		
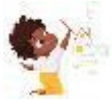 drawing		
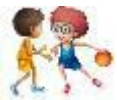 playing sports		

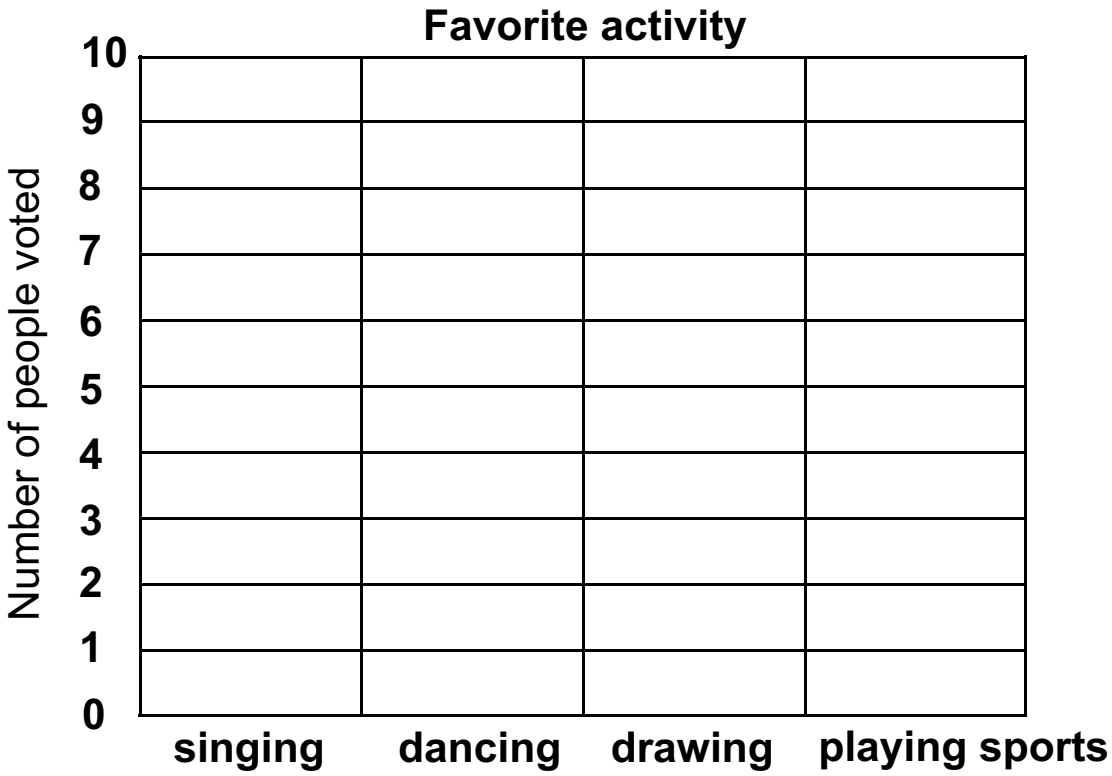

Collecting data: _____

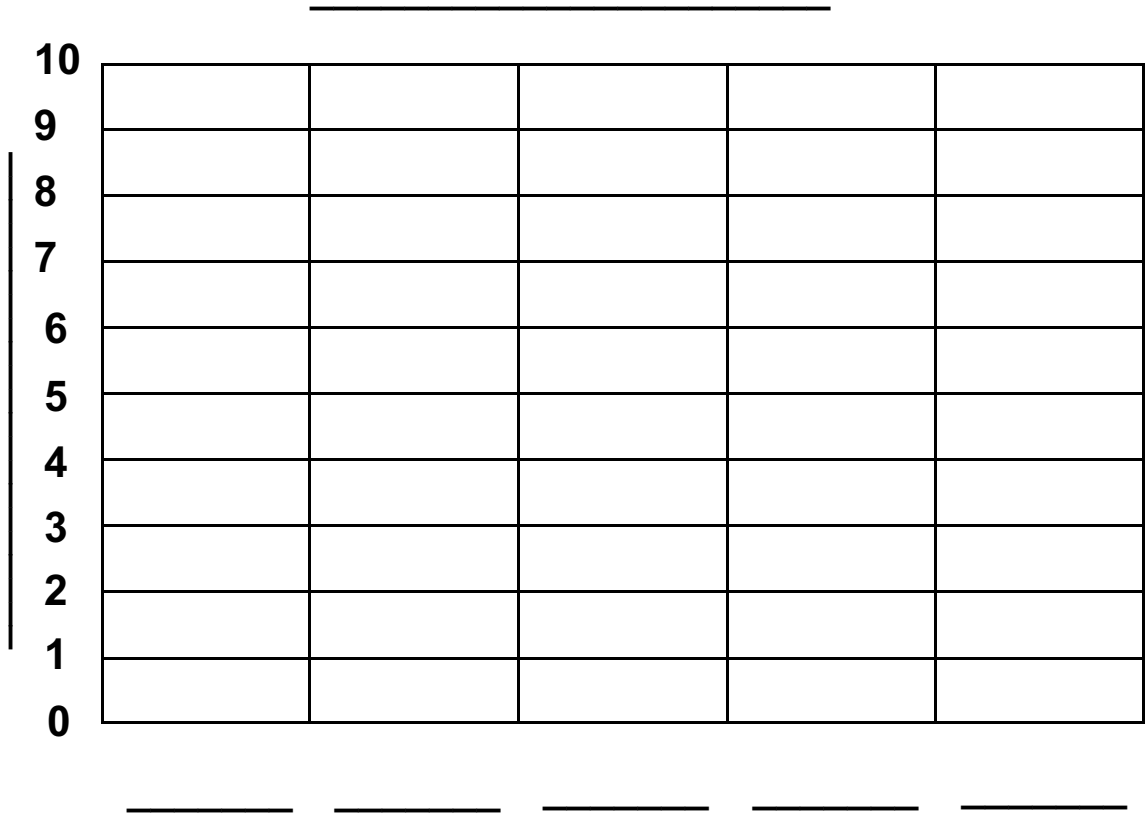

Data and Graphing Worksheet

Collect data by asking questions.

Record the data and make a bar graph.

	Tally marks	Total

Blank bar chart

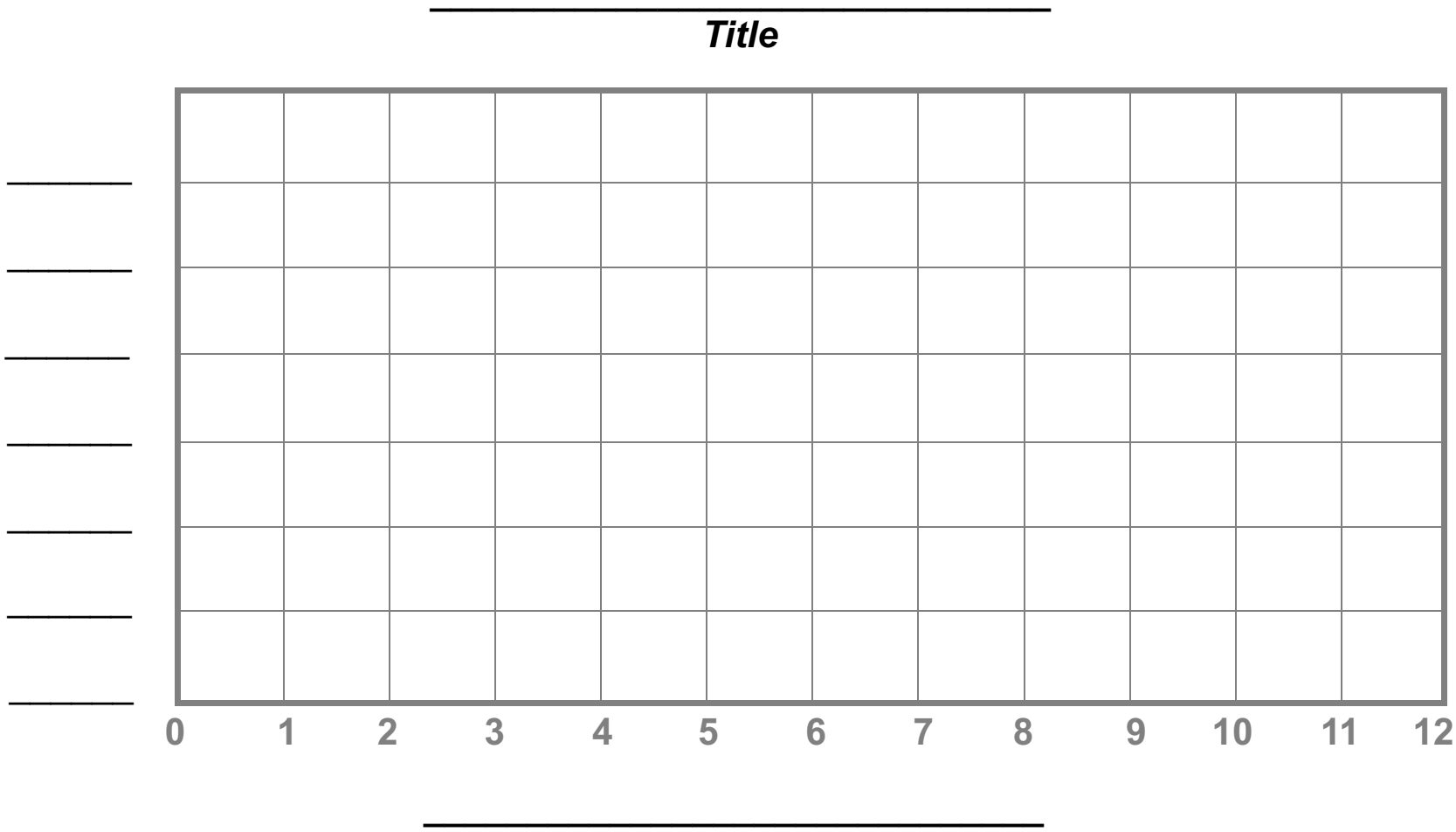

Data and Graphing Worksheet

Make a bar chart.

Blank bar chart

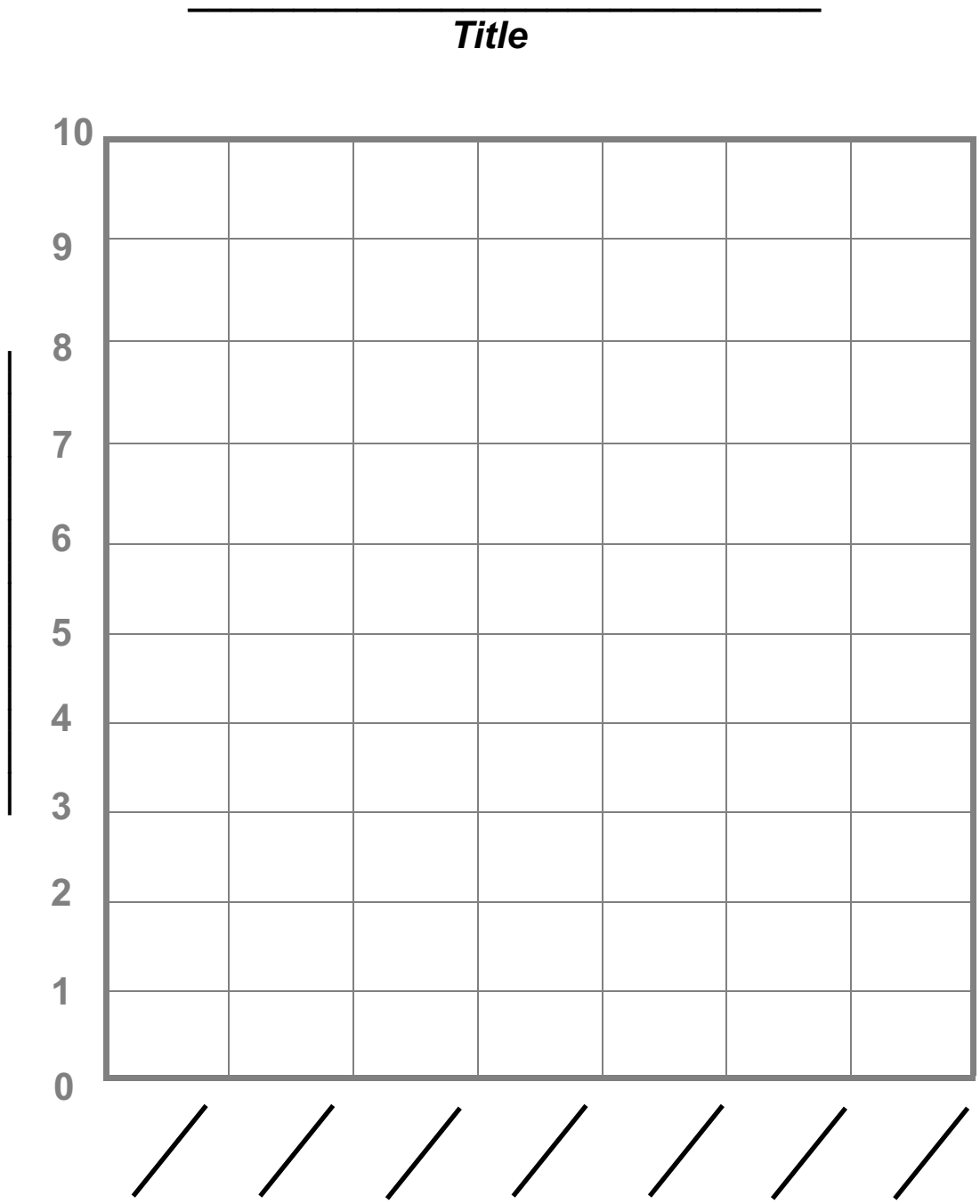

Data and Graphing Worksheet

Make a bar chart.